Prepp
Your Personal Exams Guide

SSC MTS 2023 Tier 1 Sept 4 Shift 3 Question Paper with Answers

Roll Number	
Candidate Name	
Exam Date	04/09/2023
Exam Time	4:00 PM - 6:00 PM
Subject	MTS Non Tech Havaldar CBIC and CBN Examination 2023

Section : **Numerical and Mathematical Ability**

Q.1 Simplify the given expression.

$$71 - (-3)\{-2 - (\overline{8-3})\} + 3\{5 + (-2)(-1)\}$$

Ans
✗ 1. 30
✗ 2. 119
✗ 3. 50
✓ 4. 71

Question ID : **264330157321**
Option 1 ID : **264330616650**
Option 2 ID : **264330616648**
Option 3 ID : **264330616647**
Option 4 ID : **264330616649**
Status : **Answered**
Chosen Option : **4**

Q.2 Find the mean proportional between 0.08 and 0.32.

Ans
✗ 1. 16
✗ 2. 0.016
✓ 3. 0.16
✗ 4. 1.6

Question ID : **264330153845**
Option 1 ID : **264330602844**
Option 2 ID : **264330602846**
Option 3 ID : **264330602843**
Option 4 ID : **264330602845**
Status : **Answered**
Chosen Option : **3**

Prepp
Your Personal Exams Guide

Q.3

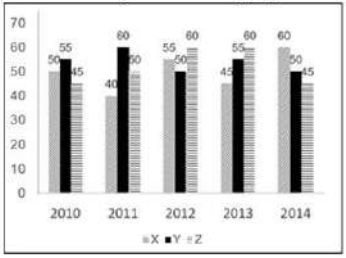

The graph shows the production of tyres (in Lakhs) by three different companies X, Y, and Z over the years.
Directions: Study the following graph carefully to answer the question given below it.

The total production of company Z in 2012 and 2013 is what percentage of the total production of company X in 2010 and 2011?

Ans
1. 126.3%
2. 133.3%
3. 75%
4. 111.1%

Question ID : **264330153890**
Option 1 ID : **264330603025**
Option 2 ID : **264330603023**
Option 3 ID : **264330603024**
Option 4 ID : **264330603026**
Status : **Answered**
Chosen Option : **2**

Q.4 What is the largest number that divides 627, 15630 and 3128 and leaves remainders of 2, 5 and 3, respectively?

Ans
1. 775
2. 650
3. 625
4. 1225

Question ID : **264330156089**
Option 1 ID : **264330611757**
Option 2 ID : **264330611758**
Option 3 ID : **264330611755**
Option 4 ID : **264330611756**
Status : **Answered**
Chosen Option : **3**

Q.5 If P can finish a job in 3 hours and Q can finish the same job in 6 hours independently, then they together will finish the job in x minutes. Find the value of x.

Ans
1. 160
2. 100
3. 150
4. 120

Question ID : **264330155972**
Option 1 ID : **264330611289**
Option 2 ID : **264330611290**
Option 3 ID : **264330611287**
Option 4 ID : **264330611288**
Status : **Answered**
Chosen Option : **4**

Prepp
Your Personal Exams Guide

Q.6 **The ratio of principal and amount is 5 : 6 for one year. Find the rate of simple interest per annum?**

Ans
✗ 1. 10%
✗ 2. 11%
✗ 3. 15%
✓ 4. 20%

Question ID : **264330158842**
Option 1 ID : **264330622727**
Option 2 ID : **264330622729**
Option 3 ID : **264330622728**
Option 4 ID : **264330622730**
Status : **Answered**
Chosen Option : **4**

Q.7 A boatman goes 6 km against the current of the stream in 2 hours and goes 1.5 km along the current in 7.5 minutes. How long will (in hours) it take to go 30 km in still water?

Ans
✗ 1. 2.5
✗ 2. 3.5
✗ 3. 3.0
✓ 4. 4.0

Question ID : **264330153776**
Option 1 ID : **264330602569**
Option 2 ID : **264330602570**
Option 3 ID : **264330602568**
Option 4 ID : **264330602567**
Status : **Answered**
Chosen Option : **4**

Q.8 The average height of 25 boys was calculated to be 150 cm. It was detected later that one value of 160 cm was wrongly copied as 135 cm for the computation of the mean. Find the correct mean height (in cm).

Ans
✗ 1. 152
✗ 2. 158
✗ 3. 154
✓ 4. 151

Question ID : **264330156097**
Option 1 ID : **264330611790**
Option 2 ID : **264330611789**
Option 3 ID : **264330611787**
Option 4 ID : **264330611788**
Status : **Answered**
Chosen Option : **4**

Prepp
Your Personal Exams Guide

Q.9 The marked price of mustard oil is 10% more than its cost price. At what percentage less than the marked price should it be sold to have no profit and no loss?

Ans

✗ 1. $9\frac{3}{11}\%$

✗ 2. $9\frac{2}{11}\%$

✓ 3. $9\frac{1}{11}\%$

✗ 4. $9\frac{4}{11}\%$

Question ID : **264330156219**
Option 1 ID : **264330612277**
Option 2 ID : **264330612276**
Option 3 ID : **264330612275**
Option 4 ID : **264330612278**
Status : **Answered**
Chosen Option : **3**

Q.10 A woman jogged every month in 2022 as per the given table. Study the table and answer the question that follows.

Month	Jan	Feb	March	April	May	June	July	Aug	Sept	Oct	Nov	Dec
Distance jogged (in km)	90	60	30	30	30	60	60	90	30	60	90	30

What is the mean distance jogged by the woman in the year 2022?

Ans

✗ 1. 52.5 km

✓ 2. 55 km

✗ 3. 50 km

✗ 4. 60 km

Question ID : **264330156290**
Option 1 ID : **264330612562**
Option 2 ID : **264330612559**
Option 3 ID : **264330612561**
Option 4 ID : **264330612560**
Status : **Answered**
Chosen Option : **2**

Q.11 The area of a trapezium is 180 cm^2 and two parallel sides are 28 cm and 12 cm. The distance between these parallel sides is:

Ans

✓ 1. 9 cm

✗ 2. 12 cm

✗ 3. 18 cm

✗ 4. 15 cm

Question ID : **264330154138**
Option 1 ID : **264330604016**
Option 2 ID : **264330604015**
Option 3 ID : **264330604017**
Option 4 ID : **264330604018**
Status : **Answered**
Chosen Option : **1**

Prepp
Your Personal Exams Guide

Q.12 Water is pouring into a cuboidal reservoir at the rate of 50 litres per minute. The volume of the reservoir is 120 m^3. How many hours will it take to fill the reservoir?

Ans
✗ 1. 35
✗ 2. 45
✓ 3. 40
✗ 4. 30

Question ID : **264330153864**
Option 1 ID : **264330602922**
Option 2 ID : **264330602919**
Option 3 ID : **264330602920**
Option 4 ID : **264330602921**
Status : **Answered**
Chosen Option : **3**

Q.13 The difference between the compound interest (Compounded annually) and simple interest for an amount of ₹85,000 in 2 years is ₹850. Find the rate of interest per annum.

Ans
✗ 1. 5%
✓ 2. 10%
✗ 3. 8%
✗ 4. 12%

Question ID : **264330156229**
Option 1 ID : **264330612315**
Option 2 ID : **264330612317**
Option 3 ID : **264330612316**
Option 4 ID : **264330612318**
Status : **Answered**
Chosen Option : **2**

Q.14 ₹3,600 is divided such that half of the first part, one-third of the second part and one-fifth of the third part are the same. The value of the third part is:

Ans
✗ 1. 1080
✗ 2. 1000
✗ 3. 2400
✓ 4. 1800

Question ID : **264330154050**
Option 1 ID : **264330603665**
Option 2 ID : **264330603666**
Option 3 ID : **264330603663**
Option 4 ID : **264330603664**
Status : **Answered**
Chosen Option : **4**

Prepp
Your Personal Exams Guide

Q.15 A store sells an item for ₹500, making a profit of 25%. Later, the store reduces the price of the item by 20% to clear out old inventory. What is the new percentage profit or loss for the store?

Ans
✗ 1. 2% profit
✗ 2. 5% profit
✗ 3. 5% loss
✓ 4. No profit, no loss

Question ID : **264330156264**
Option 1 ID : **264330612457**
Option 2 ID : **264330612455**
Option 3 ID : **264330612456**
Option 4 ID : **264330612458**
Status : **Answered**
Chosen Option : **4**

Q.16 Two trains 120 metres and 150 metres long, respectively, are running in the same direction with speeds of 70 km/h and 52 km/h, respectively. In how much time will the first train cross the second? (in seconds)

Ans
✗ 1. 52
✗ 2. 60
✗ 3. 48
✓ 4. 54

Question ID : **264330156008**
Option 1 ID : **264330611431**
Option 2 ID : **264330611434**
Option 3 ID : **264330611432**
Option 4 ID : **264330611433**
Status : **Answered**
Chosen Option : **4**

Q.17 A cyclist travels 15 km at a speed of 10 km/h and then travels another 15 km at a speed of 20 km/h. What is the average speed of the cyclist for the entire journey? (round to two places of decimals)

Ans
✗ 1. 12.32km/h
✗ 2. 13.74 km/h
✗ 3. 12.72 km/h
✓ 4. 13.33 km/h

Question ID : **264330156257**
Option 1 ID : **264330612427**
Option 2 ID : **264330612430**
Option 3 ID : **264330612428**
Option 4 ID : **264330612429**
Status : **Answered**
Chosen Option : **4**

Prepp
Your Personal Exams Guide

Q.18 Susanth purchased 3 packs of oil at the rate of ₹20 each, 4 packs of oil at ₹21 each and 3 packs of oil at the rate of ₹22 each. What is the average cost of one pack of oil?

Ans
✗ 1. ₹21.5
✗ 2. ₹20
✗ 3. ₹20.5
✓ 4. ₹21

Question ID : **264330153870**
Option 1 ID : **264330602946**
Option 2 ID : **264330602943**
Option 3 ID : **264330602944**
Option 4 ID : **264330602945**
Status : **Answered**
Chosen Option : **4**

Q.19 A man can finish a work in 12 days and a woman can finish the same in 10 days. 2 men and 3 women work on alternate days and men start the first day. The work will be finished in _____ days.

Ans
✗ 1. $\frac{22}{3}$
✗ 2. $\frac{24}{5}$
✓ 3. $\frac{22}{5}$
✗ 4. $\frac{21}{5}$

Question ID : **264330153815**
Option 1 ID : **264330602725**
Option 2 ID : **264330602723**
Option 3 ID : **264330602726**
Option 4 ID : **264330602724**
Status : **Answered**
Chosen Option : **3**

Q.20 During the first year, the population of a town increased by 10% and during the next year, the population decreased by 10%. If the total population of the town was 19,800 at the end of the second year, find the population size at the beginning of the first year.

Ans
✗ 1. 20,800
✗ 2. 21,000
✓ 3. 20,000
✗ 4. 21,800

Question ID : **264330155994**
Option 1 ID : **264330611377**
Option 2 ID : **264330611376**
Option 3 ID : **264330611378**
Option 4 ID : **264330611375**
Status : **Answered**
Chosen Option : **3**

Prepp
Your Personal Exams Guide

Q.1 In a certain code language, 'GLOAT' is coded as 'EJMYR' and 'INCUR' is coded as 'GLASP'. What is the code for 'PANDA' in the given code language?

Ans
✗ 1. MZMCZ
✗ 2. MYMCX
✗ 3. NXNBY
✓ 4. NYLBY

Question ID : **264330155816**
Option 1 ID : **264330610667**
Option 2 ID : **264330610669**
Option 3 ID : **264330610670**
Option 4 ID : **264330610668**
Status : **Answered**
Chosen Option : **4**

Q.2 Q, R, S, T, U, V, W and X are sitting around a square table facing the center of the table. Some of them are sitting at the corners while some are sitting at the exact center of the sides. X sits second to the left of W. W sits in one of the corners. V is the immediate neighbour of T and U. R sits third to the left of T. U does not sit in one of the corners. U is neither the neighbour of X nor W.Q is not the neighbour of X.

How many people sit between S and V, when counted from the left of S?

Ans
✗ 1. One
✗ 2. Three
✗ 3. Four
✓ 4. Two

Question ID : **264330155535**
Option 1 ID : **264330609546**
Option 2 ID : **264330609544**
Option 3 ID : **264330609543**
Option 4 ID : **264330609545**
Status : **Answered**
Chosen Option : **4**

Q.3 What will come in place of '?' in the following equation, if '+' and '×' are interchanged and '−' and '÷' are interchanged?

$1 \times 1 - 1 \div 1 + 1 = ?$

Ans
✗ 1. 11
✓ 2. 1
✗ 3. 10
✗ 4. 21

Question ID : **264330154656**
Option 1 ID : **264330606089**
Option 2 ID : **264330606088**
Option 3 ID : **264330606087**
Option 4 ID : **264330606090**
Status : **Answered**
Chosen Option : **2**

Prepp
Your Personal Exams Guide

Q.4 Find out the correct alternative that when filled in the blanks in the same sequence will make the series logically complete.

EFS_ JK_M OPSR _US_ YZ_B

Ans
✔ 1. HSTWS
✘ 2. HTBSW
✘ 3. JSTBW
✘ 4. JTBWS

Question ID : **264330154727**
Option 1 ID : **264330606372**
Option 2 ID : **264330606371**
Option 3 ID : **264330606373**
Option 4 ID : **264330606374**
Status : **Answered**
Chosen Option : **1**

Q.5 If 7th May 2000 is Sunday, then what will be the day of the week on 15th July 2010?

Ans
✘ 1. Sunday
✘ 2. Monday
✘ 3. Friday
✔ 4. Thursday

Question ID : **264330154331**
Option 1 ID : **264330604788**
Option 2 ID : **264330604787**
Option 3 ID : **264330604789**
Option 4 ID : **264330604790**
Status : **Answered**
Chosen Option : **4**

Q.6 Read the given statements and conclusions carefully. You have to take the given statements to be true even if they seem to be at variance from commonly known facts. You have to decide which conclusion/s logically follow/s from the given statements.

Statements: Some doughnuts are rocks. All rocks are papers. Some papers are oil.

Conclusion I: Some doughnuts are papers.

Conclusion II: Some rocks are oil.

Ans
✘ 1. Neither conclusion (I) nor (II) is follow.
✘ 2. Both conclusions (I) and (II) are follow.
✘ 3. Only conclusion (II) is follow.
✔ 4. Only conclusion (I) is follow.

Question ID : **264330155926**
Option 1 ID : **264330611109**
Option 2 ID : **264330611110**
Option 3 ID : **264330611108**
Option 4 ID : **264330611107**
Status : **Answered**
Chosen Option : **4**

Prepp
Your Personal Exams Guide

Q.7 What will come in the place of '?' in the following equation, if '+' and '–' are interchanged and '×' and '÷' are interchanged?
$147 \times 7 \div 8 + 32 - 6 = ?$

Ans
✗ 1. 132
✗ 2. 152
✗ 3. 122
✓ 4. 142

Question ID : **264330155676**
Option 1 ID : **264330610109**
Option 2 ID : **264330610107**
Option 3 ID : **264330610108**
Option 4 ID : **264330610110**
Status : **Answered**
Chosen Option : **4**

Q.8

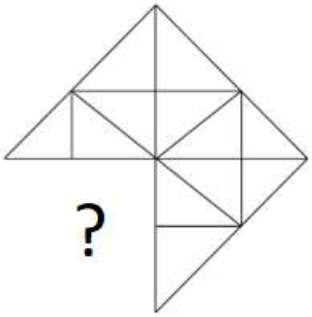

Identify the figure that completes the pattern (rotation is NOT allowed).

Ans
✓ 1. 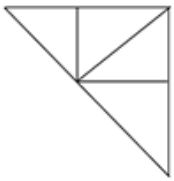
✗ 2. 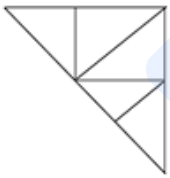
✗ 3. 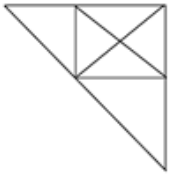
✗ 4. 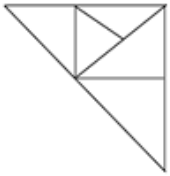

Question ID : **264330154520**
Option 1 ID : **264330605545**
Option 2 ID : **264330605543**
Option 3 ID : **264330605544**
Option 4 ID : **264330605546**
Status : **Answered**
Chosen Option : **1**

Prepp
Your Personal Exams Guide

Q.9 Select the set in which the numbers are related in the same way as are the numbers of the following sets.
(NOTE: Operations should be performed on the whole numbers, without breaking down the numbers into its constituent digits. E.g. 13 – Operations on 13 such as adding / subtracting /multiplying etc. to 13 can be performed. Breaking down 13 into 1 and 3 and then performing mathematical operations on 1 and 3 is not allowed)
(4, 55, 7)
(2, 35, 5)

Ans
✗ 1. 41, 156, 7
✗ 2. 12, 346, 9
✓ 3. 32, 175, 3
✗ 4. 19, 122, 8

Question ID : **264330151617**
Option 1 ID : **264330594098**
Option 2 ID : **264330594095**
Option 3 ID : **264330594097**
Option 4 ID : **264330594096**
Status : **Answered**
Chosen Option : **3**

Q.10 What should come in place of '?' in the given series?

10 52 262 1312 6562 ?

Ans
✗ 1. 32954
✗ 2. 31726
✓ 3. 32812
✗ 4. 31458

Question ID : **264330151472**
Option 1 ID : **264330593518**
Option 2 ID : **264330593516**
Option 3 ID : **264330593517**
Option 4 ID : **264330593515**
Status : **Answered**
Chosen Option : **3**

Q.11 What should come in place of '?' in the given series?

37 325 2917 ? 236197 2125765 19131877

Ans
✗ 1. 27894
✗ 2. 28953
✗ 3. 28741
✓ 4. 26245

Question ID : **264330151447**
Option 1 ID : **264330593416**
Option 2 ID : **264330593418**
Option 3 ID : **264330593417**
Option 4 ID : **264330593415**
Status : **Answered**
Chosen Option : **4**

Prepp
Your Personal Exams Guide

Q.12 DK 18 is related to EM 22 in a certain way. In the same way, ME 25 is related to NG 29. To which of the following is UL 14 related to following the same logic?

Ans
✗ 1. VM 19
✗ 2. WN 18
✗ 3. XO 17
✓ 4. VN 18

Question ID : **264330151667**
Option 1 ID : **264330594297**
Option 2 ID : **264330594298**
Option 3 ID : **264330594296**
Option 4 ID : **264330594295**
Status : **Answered**
Chosen Option : **4**

Q.13 In a certain code language, 'MINT' is coded as '4735' and 'TIME' is coded as '5483'. What is the code for 'E' in the given code language?

Ans
✓ 1. 8
✗ 2. 5
✗ 3. 4
✗ 4. 3

Question ID : **264330151703**
Option 1 ID : **264330594439**
Option 2 ID : **264330594440**
Option 3 ID : **264330594442**
Option 4 ID : **264330594441**
Status : **Answered**
Chosen Option : **1**

Q.14 Find out the correct alternative that when filled in the blanks in the same sequence will make the series logically complete.

A_BY CZ_Y _ZFY GZH_IZ_Y

Ans
✗ 1. HCJNR
✗ 2. ZJDBV
✗ 3. BHDKU
✓ 4. ZDEYJ

Question ID : **264330154721**
Option 1 ID : **264330606350**
Option 2 ID : **264330606347**
Option 3 ID : **264330606348**
Option 4 ID : **264330606349**
Status : **Answered**
Chosen Option : **4**

Prepp
Your Personal Exams Guide

Q.15

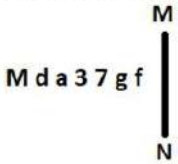

Select the correct mirror image of the given figure when the mirror is placed at MN as shown below.

Ans

✗ 1. 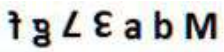

✗ 2. 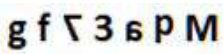

✗ 3. 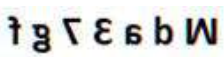

✓ 4. 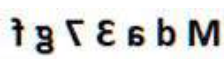

Question ID : **264330151530**
Option 1 ID : **264330593748**
Option 2 ID : **264330593750**
Option 3 ID : **264330593747**
Option 4 ID : **264330593749**
Status : **Answered**
Chosen Option : **4**

Q.16 What should come in place of '?' in the given series?

2 24 ? 948 5700 34212 205284

Ans

✓ 1. 156

✗ 2. 184

✗ 3. 119

✗ 4. 136

Question ID : **264330151482**
Option 1 ID : **264330593557**
Option 2 ID : **264330593558**
Option 3 ID : **264330593555**
Option 4 ID : **264330593556**
Status : **Answered**
Chosen Option : **1**

Prepp
Your Personal Exams Guide

Q.17

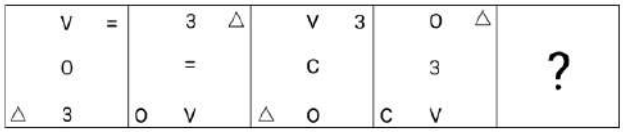

Which figure should replace the question mark (?) if the following figure series were to be continued?

Ans

✗ 1.
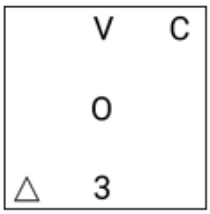

✗ 2.
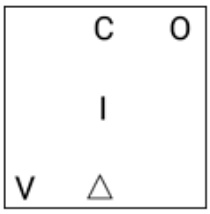

✓ 3.
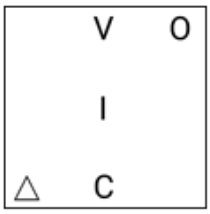

✗ 4.
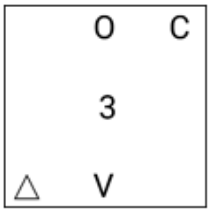

Question ID : **264330154743**
Option 1 ID : **264330606436**
Option 2 ID : **264330606435**
Option 3 ID : **264330606437**
Option 4 ID : **264330606438**
Status : **Answered**
Chosen Option : **3**

Q.18 13 is related to 174 following a certain logic. Following the same logic, 15 is related to 230. To which of the following is 17 related to, following the same logic?

Ans

✗ 1. 291

✗ 2. 292

✗ 3. 293

✓ 4. 294

Question ID : **264330151596**
Option 1 ID : **264330594011**
Option 2 ID : **264330594012**
Option 3 ID : **264330594013**
Option 4 ID : **264330594014**
Status : **Answered**
Chosen Option : **4**

Prepp
Your Personal Exams Guide

Q.19 What should come in place of ? in the given series based on the English alphabetical order?

DQK, CPJ, BOI, ANH, ?

Ans
✗ 1. XMF
✗ 2. YLF
✗ 3. YNF
✓ 4. ZMG

Question ID : **264330155768**
Option 1 ID : **264330610475**
Option 2 ID : **264330610476**
Option 3 ID : **264330610478**
Option 4 ID : **264330610477**
Status : **Answered**
Chosen Option : **4**

Q.20 Read the given statements and conclusions carefully. You have to take the given statements to be true even if they seem to be at variance from commonly known facts. You have to decide which conclusion/s logically follow/s from the given statements.

Statements: Some glass are pink. All pink are bags. Some bags are flowers.

Conclusion I: Some pink are glass.

Conclusion II: Some flowers are bags.

Ans
✗ 1. Only conclusion (II) is follow.
✗ 2. Neither conclusion (I) nor (II) is follow.
✗ 3. Only conclusion (I) is follow.
✓ 4. Both conclusions (I) and (II) are follow.

Question ID : **264330155896**
Option 1 ID : **264330610988**
Option 2 ID : **264330610989**
Option 3 ID : **264330610987**
Option 4 ID : **264330610990**
Status : **Answered**
Chosen Option : **4**

Section : **General Awareness**

Q.1 What is the most powerful weapon that enables the Parliament to ensure executive accountability?

Ans
✗ 1. Approval or refusal of laws
✓ 2. The no-confidence motion
✗ 3. Confirmation of treaties
✗ 4. Deliberation and discussion

Question ID : **264330161293**
Option 1 ID : **264330632500**
Option 2 ID : **264330632502**
Option 3 ID : **264330632501**
Option 4 ID : **264330632499**
Status : **Not Attempted and Marked For Review**
Chosen Option : **--**

Prepp
Your Personal Exams Guide

Q.2 Where is the Mahabodhi temple situated?

Ans
✗ 1. Varanasi
✓ 2. Bodh Gaya
✗ 3. Patna
✗ 4. Agra

Question ID : **264330160762**
Option 1 ID : **264330630379**
Option 2 ID : **264330630382**
Option 3 ID : **264330630381**
Option 4 ID : **264330630380**
Status : **Answered**
Chosen Option : **2**

Q.3 Which African leader wrote the autobiography ‘ Long Walk to Freedom’?

Ans
✗ 1. Robert Mugabe
✓ 2. Nelson Mandela
✗ 3. Muammar Gaddafi
✗ 4. Desmond Tutu

Question ID : **264330160959**
Option 1 ID : **264330631169**
Option 2 ID : **264330631167**
Option 3 ID : **264330631170**
Option 4 ID : **264330631168**
Status : **Answered**
Chosen Option : **2**

Q.4 In which year was the Training of Rural Youth for Self Employment (TRYSEM) scheme launched by Government of India?

Ans
✗ 1. 1991
✗ 2. 2000
✓ 3. 1979
✗ 4. 1965

Question ID : **264330161575**
Option 1 ID : **264330633628**
Option 2 ID : **264330633630**
Option 3 ID : **264330633627**
Option 4 ID : **264330633629**
Status : **Not Attempted and Marked For Review**
Chosen Option : **--**

Q.5 Under the Chief Minister Learn and Earn Scheme of Madhya Pradesh, the government will NOT provide which of the following?

Ans
✗ 1. Financial assistance
✗ 2. Training
✓ 3. Laptops
✗ 4. Employable skills

Question ID : **264330158331**
Option 1 ID : **264330620684**
Option 2 ID : **264330620686**
Option 3 ID : **264330620685**
Option 4 ID : **264330620683**
Status : **Answered**
Chosen Option : **1**

Prepp
Your Personal Exams Guide

Q.6 Noted dance historian Dr. Sunil Kothari was awarded Madhabdev Award in 2019 by the Government of Assam for popularising which dance form of the state?

Ans
✗ 1. Bihu
✗ 2. Bagurumba
✓ 3. Sattriya
✗ 4. Ojapali

Question ID : **264330155488**
Option 1 ID : **264330609355**
Option 2 ID : **264330609358**
Option 3 ID : **264330609356**
Option 4 ID : **264330609357**
Status : **Not Attempted and Marked For Review**
Chosen Option : **--**

Q.7 What is the usual term used to describe the climate of India?

Ans
✗ 1. Polar climate
✓ 2. Tropical monsoon
✗ 3. Desert climate
✗ 4. Arid climate

Question ID : **264330157825**
Option 1 ID : **264330618660**
Option 2 ID : **264330618662**
Option 3 ID : **264330618659**
Option 4 ID : **264330618661**
Status : **Answered**
Chosen Option : **2**

Q.8 **Dandari (Dancing) troupes perform _____ during the festival of Diwali for a fortnight with participation from Kolam and Raj Gond tribes.**

Ans
✗ 1. Chhau
✗ 2. Baiga Pardhoni
✓ 3. Ghusadi
✗ 4. Rout Nacha

Question ID : **264330160853**
Option 1 ID : **264330630745**
Option 2 ID : **264330630746**
Option 3 ID : **264330630744**
Option 4 ID : **264330630743**
Status : **Answered**
Chosen Option : **4**

Prepp
Your Personal Exams Guide

Q.9 How many gold medals did India win at the ISSF Junior World Cup 2023?

Ans
✗ 1. 7
✗ 2. 8
✗ 3. 5
✓ 4. 6

Question ID : **264330161130**
Option 1 ID : **264330631852**
Option 2 ID : **264330631854**
Option 3 ID : **264330631853**
Option 4 ID : **264330631851**
Status : **Not Attempted and Marked For Review**
Chosen Option : **--**

Q.10 _____ is the first Indian woman to have won a Grammy.

Ans
✓ 1. Tanvi Shah
✗ 2. Shalmali Kholgade
✗ 3. Palak Muchhal
✗ 4. Shilpa Rao

Question ID : **264330155472**
Option 1 ID : **264330609293**
Option 2 ID : **264330609291**
Option 3 ID : **264330609292**
Option 4 ID : **264330609294**
Status : **Answered**
Chosen Option : **1**

Q.11 Which Indian musician personality's native place is West Bengal?

Ans
✗ 1. Naushad
✗ 2. OP Nayyar
✗ 3. Ilayaraja
✓ 4. Bappi Lahiri

Question ID : **264330162236**
Option 1 ID : **264330636273**
Option 2 ID : **264330636274**
Option 3 ID : **264330636272**
Option 4 ID : **264330636271**
Status : **Answered**
Chosen Option : **4**

Prepp
Your Personal Exams Guide

Q.12 According to the Census of India 2011, which State/Union Territory has the lowest sex ratio?

Ans
✗ 1. Punjab
✗ 2. Lakshadweep
✓ 3. Daman and Diu
✗ 4. Haryana

Question ID : **264330160154**
Option 1 ID : **264330627955**
Option 2 ID : **264330627956**
Option 3 ID : **264330627957**
Option 4 ID : **264330627958**
Status : **Answered**
Chosen Option : **4**

Q.13 Which of the following is an autobiography of the famous cricketer Sourav Ganguly?

Ans
✗ 1. A Shot at History
✗ 2. The Dream of Revolution
✓ 3. A Century is not enough
✗ 4. Memories of My Life and Times

Question ID : **264330162283**
Option 1 ID : **264330636459**
Option 2 ID : **264330636460**
Option 3 ID : **264330636461**
Option 4 ID : **264330636462**
Status : **Answered**
Chosen Option : **3**

Q.14 Consider the following statement about the Government of India Act, 1935.

1. This act was enacted by the British Parliament.
2. This Act was divided into two separate acts for India and Burma Government.
3. This act was commenced from the 1 April 1935.

Select the correct statement(s) using the code given below.

Ans
✓ 1. Both 1 and 2
✗ 2. 1, 2 and 3
✗ 3. Both 2 and 3
✗ 4. Both 1 and 3

Question ID : **264330160879**
Option 1 ID : **264330630847**
Option 2 ID : **264330630850**
Option 3 ID : **264330630849**
Option 4 ID : **264330630848**
Status : **Not Attempted and Marked For Review**
Chosen Option : **--**

Prepp
Your Personal Exams Guide

Q.15 Who among the following established a unit of horsepower that is equal to one horse doing 33,000 foot - pounds of work in one minute?

Ans
✗ 1. James Black
✗ 2. James Croll
✓ 3. James Watt
✗ 4. James Dwight Dana

Question ID : **264330161401**
Option 1 ID : **264330632932**
Option 2 ID : **264330632933**
Option 3 ID : **264330632931**
Option 4 ID : **264330632934**
Status : **Answered**
Chosen Option : **3**

Q.16 In which year was the 42nd Constitutional Amendment Act passed?

Ans
✗ 1. 1978
✓ 2. 1976
✗ 3. 1998
✗ 4. 1986

Question ID : **264330159898**
Option 1 ID : **264330626940**
Option 2 ID : **264330626939**
Option 3 ID : **264330626942**
Option 4 ID : **264330626941**
Status : **Answered**
Chosen Option : **2**

Q.17 Who among the following leaders led the Revolt of 1857 in Bihar?

Ans
✗ 1. Rajendra Prasad
✗ 2. Devi Singh
✗ 3. Rajkumar Shukla
✓ 4. Kunwar Singh

Question ID : **264330162325**
Option 1 ID : **264330636629**
Option 2 ID : **264330636627**
Option 3 ID : **264330636630**
Option 4 ID : **264330636628**
Status : **Answered**
Chosen Option : **4**

Q.18 Shri Jagannathji Mela is held at _____.

Ans
✗ 1. Cuttack
✗ 2. Sambalpur
✗ 3. Jaipur
✓ 4. Alwar

Question ID : **264330159087**
Option 1 ID : **264330623708**
Option 2 ID : **264330623710**
Option 3 ID : **264330623709**
Option 4 ID : **264330623707**
Status : **Answered**
Chosen Option : **1**

Prepp
Your Personal Exams Guide

Q.19 **_____ literally means 'dance of the enchantress'. It is one of the most striking in the Indian classical dance repertoire.**

Ans
- ✗ 1. Kuchipudi
- ✓ 2. Mohiniyattam
- ✗ 3. Kathakali
- ✗ 4. Bharatanatyam

Question ID : **264330160789**
Option 1 ID : **264330630490**
Option 2 ID : **264330630488**
Option 3 ID : **264330630487**
Option 4 ID : **264330630489**
Status : **Answered**
Chosen Option : **3**

Q.20 **The important milestones of the SHG Bank linkage movement was spearheaded by _____ with support from RBI.**

Ans
- ✗ 1. SEBI
- ✗ 2. Indian Bank
- ✓ 3. NABARD
- ✗ 4. Cooperative Bank

Question ID : **264330161454**
Option 1 ID : **264330633144**
Option 2 ID : **264330633143**
Option 3 ID : **264330633145**
Option 4 ID : **264330633146**
Status : **Not Attempted and Marked For Review**
Chosen Option : **--**

Q.21 **Narendra Modi Cricket Stadium is one of the premier stadiums in India located at _____.**

Ans
- ✓ 1. Ahmedabad
- ✗ 2. New Delhi
- ✗ 3. Baroda
- ✗ 4. Surat

Question ID : **264330158241**
Option 1 ID : **264330620323**
Option 2 ID : **264330620324**
Option 3 ID : **264330620325**
Option 4 ID : **264330620326**
Status : **Answered**
Chosen Option : **1**

Prepp
Your Personal Exams Guide

Q.22 The pre-monsoon showers are known as _____ in Kerala and Karnataka.

Ans
✗ 1. tea showers
✗ 2. grapes showers
✗ 3. banana showers
✓ 4. mango showers

Question ID : **264330161515**
Option 1 ID : **264330633387**
Option 2 ID : **264330633390**
Option 3 ID : **264330633389**
Option 4 ID : **264330633388**
Status : **Not Attempted and Marked For Review**
Chosen Option : **--**

Q.23 Insufficient levels of parathyroid hormone and low amount of calcium in the blood causes which of the following conditions?

Ans
✗ 1. Malaria
✗ 2. Anaemia
✗ 3. Diabetes
✓ 4. Hypocalcemia

Question ID : **264330156612**
Option 1 ID : **264330613838**
Option 2 ID : **264330613836**
Option 3 ID : **264330613837**
Option 4 ID : **264330613835**
Status : **Not Attempted and Marked For Review**
Chosen Option : **--**

Q.24 Team Rest of India won Irani Cup in 2023. Irani Cup was hosted in which state?

Ans
✓ 1. Madhya Pradesh
✗ 2. West Bengal
✗ 3. Bihar
✗ 4. Uttar Pradesh

Question ID : **264330158353**
Option 1 ID : **264330620772**
Option 2 ID : **264330620774**
Option 3 ID : **264330620771**
Option 4 ID : **264330620773**
Status : **Answered**
Chosen Option : **1**

Prepp
Your Personal Exams Guide

Q.25 What is a dimension related to the sustainability of microfinance institutions in India?

Ans
✔ 1. Dependency on donor funding
✘ 2. Limited social impact
✘ 3. High-profit margins
✘ 4. Excessive interest rates

Question ID : **264330157294**
Option 1 ID : **264330616540**
Option 2 ID : **264330616542**
Option 3 ID : **264330616539**
Option 4 ID : **264330616541**
Status : **Answered**
Chosen Option : **1**

Section : **English Language and Comprehension**

Q.1 The sentence given below contains some spelling errors. Select the option that has the correct spellings.
Memberrs of the asocciation have succesfully climbed several paeks of the Himalayan range.

Ans
✘ 1. Members of the associattion have succesfully climbed several paeks of the Himalayan range.
✘ 2. Meembers of the associatiion have successfuly climbed several peaks of the Himalayan range.
✘ 3. Members of the associasion have succesfully climbed several paiks of the Himalayan range.
✔ 4. Members of the association have successfully climbed several peaks of the Himalayan range.

Question ID : **264330153541**
Option 1 ID : **264330601667**
Option 2 ID : **264330601669**
Option 3 ID : **264330601670**
Option 4 ID : **264330601668**
Status : **Answered**
Chosen Option : **4**

Q.2 Choose the sentence that contains an error.

Ans
✘ 1. The Mona Lisa is a famous painting by Leonardo da Vinci.
✘ 2. She is the only person who can speak five languages fluently.
✔ 3. He is a doctor who specialises in the treating rare diseases.
✘ 4. I saw the movie that won the Academy Award for Best Picture.

Question ID : **264330155180**
Option 1 ID : **264330608179**
Option 2 ID : **264330608181**
Option 3 ID : **264330608182**
Option 4 ID : **264330608180**
Status : **Answered**
Chosen Option : **3**

Prepp
Your Personal Exams Guide

Q.3 **The following sentence has been split into four segments. Identify the segment that contains a spelling error.**
The conferrence / attempts to / trace the processes and / consequences of climate change.

Ans
✗ 1. consequences of climate change
✓ 2. The conferrence
✗ 3. attempts to
✗ 4. trace the processes and

Question ID : **264330155314**
Option 1 ID : **264330608698**
Option 2 ID : **264330608695**
Option 3 ID : **264330608696**
Option 4 ID : **264330608697**
Status : **Answered**
Chosen Option : **2**

Q.4 **Select the word segment which substitutes the bracketed word correctly and completes the sentence meaningfully.**
Mathematics (are not) easy to learn.

Ans
✗ 1. were not
✗ 2. was not
✗ 3. has not
✓ 4. is not

Question ID : **264330152567**
Option 1 ID : **264330597873**
Option 2 ID : **264330597872**
Option 3 ID : **264330597874**
Option 4 ID : **264330597871**
Status : **Answered**
Chosen Option : **4**

Q.5 **Select the option that can be used as a one-word substitute for the given group of words.**

The action of formally accusing a public official of a serious offence

Ans
✓ 1. Impeachment
✗ 2. Condemnation
✗ 3. Summon
✗ 4. Allegation

Question ID : **264330151870**
Option 1 ID : **264330595099**
Option 2 ID : **264330595101**
Option 3 ID : **264330595100**
Option 4 ID : **264330595102**
Status : **Answered**
Chosen Option : **1**

Prepp
Your Personal Exams Guide

Q.6 **Select the option that can be used as a one-word substitute for the given group of words.**
A number which is used to divide another number

Ans
✗ 1. Divisible
✗ 2. Quotient
✗ 3. Remainder
✓ 4. Divisor

Question ID : **264330153456**
Option 1 ID : **264330601341**
Option 2 ID : **264330601340**
Option 3 ID : **264330601342**
Option 4 ID : **264330601339**
Status : **Answered**
Chosen Option : **4**

Q.7 **Select the most appropriate meaning of the given idiom.**

To cut someone some slack

Ans
✗ 1. Avoid talking about problems till the very end
✗ 2. To get the conversation going
✗ 3. To criticise someone very strictly
✓ 4. To not manage someone very strictly or critically

Question ID : **264330153009**
Option 1 ID : **264330599608**
Option 2 ID : **264330599609**
Option 3 ID : **264330599607**
Option 4 ID : **264330599610**
Status : **Answered**
Chosen Option : **3**

Q.8 **Select the most appropriate idiom to fill in the blank.**
Our trainer asked for _____ on her for the next informative session.

Ans
✗ 1. chasing rainbows
✗ 2. being around the bend
✓ 3. all eyes and ears
✗ 4. going bananas

Question ID : **264330153561**
Option 1 ID : **264330601745**
Option 2 ID : **264330601744**
Option 3 ID : **264330601743**
Option 4 ID : **264330601746**
Status : **Answered**
Chosen Option : **3**

Prepp
Your Personal Exams Guide

Q.9 **Select the INCORRECTLY spelt word in the given sentence.**
Children below the age of 14 were not allowed to partisipate in the cooking competition.

Ans
✗ 1. Competition
✓ 2. Partisipate
✗ 3. Children
✗ 4. Allowed

Question ID : **264330153301**
Option 1 ID : **264330600762**
Option 2 ID : **264330600761**
Option 3 ID : **264330600759**
Option 4 ID : **264330600760**
Status : **Answered**
Chosen Option : **2**

Q.10 **The following sentence has been split into four segments. Identify the segment that contains a grammatical error.**
After I complete my training program / I will have been joining a team of astronauts / and preparing to / embark on a mission to Mars.

Ans
✓ 1. I will have been joining a team of astronauts
✗ 2. embark on a mission to Mars
✗ 3. and preparing to
✗ 4. After I complete my training program

Question ID : **264330144176**
Option 1 ID : **264330564968**
Option 2 ID : **264330564970**
Option 3 ID : **264330564969**
Option 4 ID : **264330564967**
Status : **Answered**
Chosen Option : **3**

Q.11 **The given sentence contains an error. Select the option that correctly rectifies the error.**
Earlier, he was feeling better, but things took a turn for the bad.

Ans
✓ 1. Earlier, he was feeling better, but things took a turn for the worst.
✗ 2. Earlier, he was feeling good, but things took a turn for the bad.
✗ 3. Earlier, he was feeling well, but things took a turn for the ill.
✗ 4. Earlier, he was feeling better, but things took a turn for the ill.

Question ID : **264330152609**
Option 1 ID : **264330598040**
Option 2 ID : **264330598041**
Option 3 ID : **264330598039**
Option 4 ID : **264330598042**
Status : **Answered**
Chosen Option : **1**

Prepp
Your Personal Exams Guide

Q.12 Select the most appropriate meaning of the given idiom.

Blessing in disguise

Ans
1. Something that seems good but is harmful for you
2. Something that seems bad but provides some benefit
3. Something that cannot be hidden from anyone
4. Something that remains hidden from everyone

Question ID : **264330153010**
Option 1 ID : **264330599611**
Option 2 ID : **264330599612**
Option 3 ID : **264330599613**
Option 4 ID : **264330599614**
Status : **Answered**
Chosen Option : **2**

Q.13 Select the most appropriate ANTONYM of the given word.
Break

Ans
1. Divide
2. Mend
3. Split
4. Breach

Question ID : **264330153556**
Option 1 ID : **264330601725**
Option 2 ID : **264330601724**
Option 3 ID : **264330601726**
Option 4 ID : **264330601723**
Status : **Answered**
Chosen Option : **2**

Q.14 Select the option that can be used as a one-word substitute for the given group of words.
A place of burial

Ans
1. Building
2. Laboratory
3. Cemetery
4. Observatory

Question ID : **264330153360**
Option 1 ID : **264330600994**
Option 2 ID : **264330600992**
Option 3 ID : **264330600991**
Option 4 ID : **264330600993**
Status : **Answered**
Chosen Option : **3**

Prepp
Your Personal Exams Guide

Q.15 Select the most appropriate ANTONYM of the given word.
Forthcoming

Ans
✗ 1. Large
✗ 2. Extensive
✗ 3. Adventurous
✓ 4. Past

Question ID : **264330151912**
Option 1 ID : **264330595265**
Option 2 ID : **264330595264**
Option 3 ID : **264330595266**
Option 4 ID : **264330595263**
Status : **Answered**
Chosen Option : **4**

Q.16 Parts of the following sentence have been given as options. Select the option that contains an error.

I will celebrating New Year at my old residence as usual.

Ans
✗ 1. I
✓ 2. will celebrating
✗ 3. New Year
✗ 4. at my old residence as usual.

Question ID : **264330155229**
Option 1 ID : **264330608371**
Option 2 ID : **264330608372**
Option 3 ID : **264330608373**
Option 4 ID : **264330608374**
Status : **Answered**
Chosen Option : **2**

Q.17 The following sentence has been divided into parts. One of them may contain an error. Select the part that contains the error from the given options. If you don't find any error, mark 'No error' as your answer.
Why don't / you throw this / paper on the dust bin?

Ans
✓ 1. paper on the dust bin
✗ 2. No error
✗ 3. you throw this
✗ 4. Why don't

Question ID : **264330150527**
Option 1 ID : **264330589753**
Option 2 ID : **264330589754**
Option 3 ID : **264330589752**
Option 4 ID : **264330589751**
Status : **Answered**
Chosen Option : **1**

Prepp
Your Personal Exams Guide

Q.18 Select the most appropriate meaning of the given idiom.
Beat around the bush

Ans
- ✗ 1. To be persistent in pursuing a goal
- ✗ 2. To be impatient and short-tempered
- ✗ 3. To be direct and formal
- ✓ 4. To avoid addressing a topic correctly

Question ID : **264330143943**
Option 1 ID : **264330564037**
Option 2 ID : **264330564038**
Option 3 ID : **264330564035**
Option 4 ID : **264330564036**
Status : **Answered**
Chosen Option : **4**

Q.19 Select the most appropriate option to fill in the blank.
Her stories paid _____ to her mother, whom she regarded as the goddess of bravery.

Ans
- ✗ 1. frustration
- ✗ 2. sainthood
- ✗ 3. absoluteness
- ✓ 4. homage

Question ID : **264330153552**
Option 1 ID : **264330601707**
Option 2 ID : **264330601710**
Option 3 ID : **264330601708**
Option 4 ID : **264330601709**
Status : **Answered**
Chosen Option : **4**

Q.20 Select the most appropriate synonym of the given word.
Amicable

Ans
- ✓ 1. Friendly
- ✗ 2. Proud
- ✗ 3. Generous
- ✗ 4. Harsh

Question ID : **264330152749**
Option 1 ID : **264330598596**
Option 2 ID : **264330598597**
Option 3 ID : **264330598598**
Option 4 ID : **264330598595**
Status : **Answered**
Chosen Option : **1**

Prepp
Your Personal Exams Guide

Comprehension:

In the following passage, some words have been deleted. Read the passage carefully and select the most appropriate option to fill in each blank.
Once, there was a boy who became bored when he watched over the village sheep (1)_____ on the hillside. To entertain himself, he sang out, “Wolf! Wolf! The wolf is chasing the sheep!” When the villagers heard the cry, they came (2)_____ the hill to drive the wolf away. But, when they arrived, they saw no wolf. The boy was amused when seeing their angry faces. “Don’t scream wolf, boy,” warned the villagers, “when there is no wolf!” They angrily went back down the hill. Later, the shepherd boy cried out once again, “Wolf! Wolf! The wolf is chasing the sheep!” When the villagers came, they saw there was no wolf, they said strictly, “Save your (3)_____ cry for when there is really a wolf! Don’t cry ‘wolf’ when there is no wolf!” Later, the boy saw a real wolf sneaking around his flock. Alarmed, he jumped on his feet and cried out as loud as he could, “Wolf! Wolf!” But the villagers thought he was (4)_____ them again, and so they didn’t come to help. At sunset, the villagers went looking for the boy who hadn’t returned with their sheep. When they went up the hill, they found him (5)_____ as all the sheep were dead.

SubQuestion No : 21

Q.21 Select the most appropriate option to fill in blank number 1.

Ans
✗ 1. laughing
✗ 2. receiving
✗ 3. assisting
✓ 4. grazing

Question ID : **264330153531**
Option 1 ID : **264330601627**
Option 2 ID : **264330601630**
Option 3 ID : **264330601628**
Option 4 ID : **264330601629**
Status : **Answered**
Chosen Option : **4**

Comprehension:

In the following passage, some words have been deleted. Read the passage carefully and select the most appropriate option to fill in each blank.
Once, there was a boy who became bored when he watched over the village sheep (1)_____ on the hillside. To entertain himself, he sang out, “Wolf! Wolf! The wolf is chasing the sheep!” When the villagers heard the cry, they came (2)_____ the hill to drive the wolf away. But, when they arrived, they saw no wolf. The boy was amused when seeing their angry faces. “Don’t scream wolf, boy,” warned the villagers, “when there is no wolf!” They angrily went back down the hill. Later, the shepherd boy cried out once again, “Wolf! Wolf! The wolf is chasing the sheep!” When the villagers came, they saw there was no wolf, they said strictly, “Save your (3)_____ cry for when there is really a wolf! Don’t cry ‘wolf’ when there is no wolf!” Later, the boy saw a real wolf sneaking around his flock. Alarmed, he jumped on his feet and cried out as loud as he could, “Wolf! Wolf!” But the villagers thought he was (4)_____ them again, and so they didn’t come to help. At sunset, the villagers went looking for the boy who hadn’t returned with their sheep. When they went up the hill, they found him (5)_____ as all the sheep were dead.

SubQuestion No : 22

Q.22 Select the most appropriate option to fill in blank number 2.

Ans
✗ 1. driving
✗ 2. walking down
✗ 3. running down
✓ 4. running up

Question ID : **264330153532**
Option 1 ID : **264330601632**
Option 2 ID : **264330601633**
Option 3 ID : **264330601634**
Option 4 ID : **264330601631**
Status : **Answered**
Chosen Option : **4**

Prepp
Your Personal Exams Guide

Comprehension:

In the following passage, some words have been deleted. Read the passage carefully and select the most appropriate option to fill in each blank.
Once, there was a boy who became bored when he watched over the village sheep (1)_____ on the hillside. To entertain himself, he sang out, “Wolf! Wolf! The wolf is chasing the sheep!” When the villagers heard the cry, they came (2)_____ the hill to drive the wolf away. But, when they arrived, they saw no wolf. The boy was amused when seeing their angry faces. “Don’t scream wolf, boy,” warned the villagers, “when there is no wolf!” They angrily went back down the hill. Later, the shepherd boy cried out once again, “Wolf! Wolf! The wolf is chasing the sheep!” When the villagers came, they saw there was no wolf, they said strictly, “Save your (3)_____ cry for when there is really a wolf! Don’t cry ‘wolf’ when there is no wolf!” Later, the boy saw a real wolf sneaking around his flock. Alarmed, he jumped on his feet and cried out as loud as he could, “Wolf! Wolf!” But the villagers thought he was (4)_____ them again, and so they didn’t come to help. At sunset, the villagers went looking for the boy who hadn’t returned with their sheep. When they went up the hill, they found him (5)_____ as all the sheep were dead.

SubQuestion No : 23

Q.23 Select the most appropriate option to fill in blank number 3.

Ans
✔ 1. frightened
✘ 2. laughable
✘ 3. funny
✘ 4. muffled

Question ID : **264330153533**
Option 1 ID : **264330601636**
Option 2 ID : **264330601637**
Option 3 ID : **264330601635**
Option 4 ID : **264330601638**
Status : **Answered**
Chosen Option : **1**

Comprehension:

In the following passage, some words have been deleted. Read the passage carefully and select the most appropriate option to fill in each blank.
Once, there was a boy who became bored when he watched over the village sheep (1)_____ on the hillside. To entertain himself, he sang out, “Wolf! Wolf! The wolf is chasing the sheep!” When the villagers heard the cry, they came (2)_____ the hill to drive the wolf away. But, when they arrived, they saw no wolf. The boy was amused when seeing their angry faces. “Don’t scream wolf, boy,” warned the villagers, “when there is no wolf!” They angrily went back down the hill. Later, the shepherd boy cried out once again, “Wolf! Wolf! The wolf is chasing the sheep!” When the villagers came, they saw there was no wolf, they said strictly, “Save your (3)_____ cry for when there is really a wolf! Don’t cry ‘wolf’ when there is no wolf!” Later, the boy saw a real wolf sneaking around his flock. Alarmed, he jumped on his feet and cried out as loud as he could, “Wolf! Wolf!” But the villagers thought he was (4)_____ them again, and so they didn’t come to help. At sunset, the villagers went looking for the boy who hadn’t returned with their sheep. When they went up the hill, they found him (5)_____ as all the sheep were dead.

SubQuestion No : 24

Q.24 Select the most appropriate option to fill in blank number 4.

Ans
✔ 1. fooling
✘ 2. questioning
✘ 3. fighting
✘ 4. seeing

Question ID : **264330153534**
Option 1 ID : **264330601642**
Option 2 ID : **264330601640**
Option 3 ID : **264330601639**
Option 4 ID : **264330601641**
Status : **Answered**
Chosen Option : **1**

Prepp
Your Personal Exams Guide

Comprehension:

In the following passage, some words have been deleted. Read the passage carefully and select the most appropriate option to fill in each blank.
Once, there was a boy who became bored when he watched over the village sheep (1)_____ on the hillside. To entertain himself, he sang out, “Wolf! Wolf! The wolf is chasing the sheep!” When the villagers heard the cry, they came (2)_____ the hill to drive the wolf away. But, when they arrived, they saw no wolf. The boy was amused when seeing their angry faces. “Don’t scream wolf, boy,” warned the villagers, “when there is no wolf!” They angrily went back down the hill. Later, the shepherd boy cried out once again, “Wolf! Wolf! The wolf is chasing the sheep!” When the villagers came, they saw there was no wolf, they said strictly, “Save your (3)_____ cry for when there is really a wolf! Don’t cry ‘wolf’ when there is no wolf!” Later, the boy saw a real wolf sneaking around his flock. Alarmed, he jumped on his feet and cried out as loud as he could, “Wolf! Wolf!” But the villagers thought he was (4)_____ them again, and so they didn’t come to help. At sunset, the villagers went looking for the boy who hadn’t returned with their sheep. When they went up the hill, they found him (5)_____ as all the sheep were dead.

SubQuestion No : 25

Q.25 Select the most appropriate option to fill in blank number 5.

Ans

✗ 1. singing

✗ 2. happy

✗ 3. dancing

✓ 4. weeping

Question ID : **264330153535**
Option 1 ID : **264330601644**
Option 2 ID : **264330601646**
Option 3 ID : **264330601645**
Option 4 ID : **264330601643**
Status : **Answered**
Chosen Option : **4**

Prepp
Your Personal Exam Guide