Prepp.in

Prepp

Your Personal Exams Guide

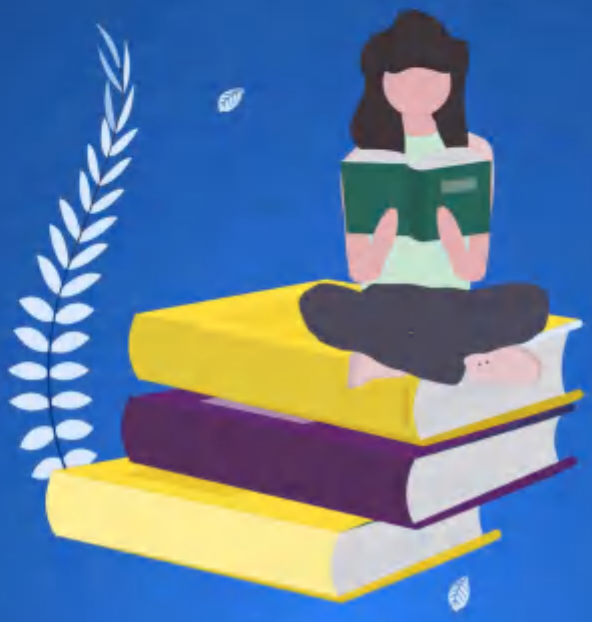

- NDA
- CDS
- SSC CGL
- CBSE UGC NET
- IAS
- SSC CHSL
- CTET
- MPSC
- AFCAT
- CSIR UDC NET
- IBPS PO
- UP POLICE
- SSC MTS
- SBI PO
- BPSC
- UPTET
- IBPS RRB
- IBPS CLERK
- IES
- UPSC CAPF
- SSC Stenogr..
- RRB NTPC
- SSC GD
- RBI GRADE B
- RBI Assistant
- DSSSB

SSC MTS Previous Year Paper (Held on: 14 July 2022 Shift 3)

Total Time: 1 Hour : 30 Minute **Total Marks:** 100

Instructions

Sl No.	Section Name	No. of Question	Maximum Marks	Negative Marks	Positive Marks
1	General Intelligence & Reasoning	25	25	0.25	1
2	Numerical Aptitude	25	25	0.25	1
3	General English	25	25	0.25	1
4	General Awareness	25	25	0.25	1

1.) A total of 90 minutes is allotted for the examination.

2.) The server will set your clock for you. In the top right corner of your screen, a countdown timer will display the remaining time for you to complete the exam. Once the timer reaches zero, the examination will end automatically. The paper need not be submitted when your timer reaches zero.

3.) There will, however, be sectional timing for this exam. You will have to complete each section within the specified time limit. Before moving on to the next section, you must complete the current one within the time limits.

Prepp Download Prepp APP GET IT ON Google Play

General Intelligence & Reasoning

1. Select the option that is related to the third letter-cluster in the same way as the second letter-cluster is related to the first letter-cluster. **(+1, -0.25)**

   GRV : IUE :: XCB : ?

   a. ZFY

   b. YFX

   c. ZEY

   d. YEX

---

2. Select the option that is related to the fifth number in the same way as the second number is related to the first number and the fourth number is related to the third number. **(+1, -0.25)**

   339 : 1022 :: 58 : 179 :: 25 : ?

   a. 80

   b. 70

   c. 75

   d. 125

---

3. Select the option figure in which the given figure is embedded (rotation is not allowed). **(+1, -0.25)**

Prepp Your Personal Exams Guide

Prepp Download Prepp APP GET IT ON Google Play

a. 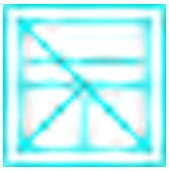

b. 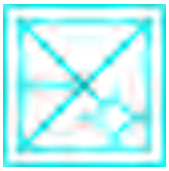

c. 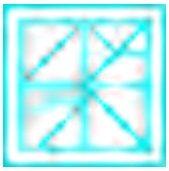

d. 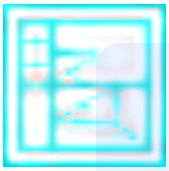

---

4. Select the option in which the two numbers are related in the same way as are the numbers in the given number pairs. **(+1, -0.25)**

23 : 529

26 : 676

a. 24 : 576

b. 16 : 196

c. 18 : 400

d. 22 : 444

---

5. Select the option that is related to the third letter-cluster in the same way as the second letter-cluster is related to the first letter-cluster. **(+1, -0.25)**

Prepp Your Personal Exams Guide

Prepp Download Prepp APP GET IT ON Google Play

GRM : MGR :: PAR : ?

a. RPA

b. PRA

c. ARP

d. RAP

6.

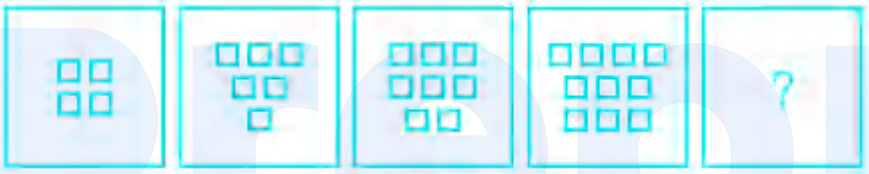

Select the figure among from the given options that can replace the question mark (?) in the following series. **(+1, -0.25)**

a. 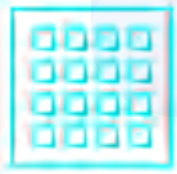

b. 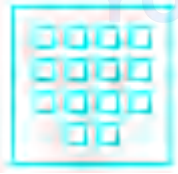

c. 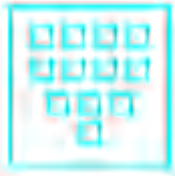

d. 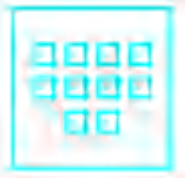

Prepp Your Personal Exams Guide

Prepp Download Prepp APP GET IT ON Google Play

7. In a certain code language, 'HOPE' is written as 'KRSH', and 'RAGF' is written as 'UDJI'. How will 'MNCK' be written in that language? **(+1, -0.25)**

a. PQEM

b. PQFN

c. PQEN

d. PQFM

8. Which two numbers (NOT digits) and two signs need to be interchanged to make the given equation correct? **(+1, -0.25)**

35 ÷ 4 × 48 + 70 – 10 = 40

a. 35 and 48, – and ÷

b. 70 and 10, + and –

c. 4 and 48, × and +

d. 70 and 48, ÷ and ×

Prepp Your Personal Exams Guide

9. Which two numbers should be interchanged to make the given equation correct? **(+1, -0.25)**

9 + 6 ÷ 4 - 5 + 3 = 10

a. 6 and 10

b. 10 and 5

c. 9 and 3

Prepp Download Prepp APP GET IT ON Google Play

d. 4 and 3

---

10. Select the option that is related to the fifth number in the same way as the second number is related to the first number and the fourth number is related to the third number. **(+1, -0.25)**

29 : 31 :: 19 : 23 :: 31 : ?

a. 37

b. 43

c. 47

d. 41

11.

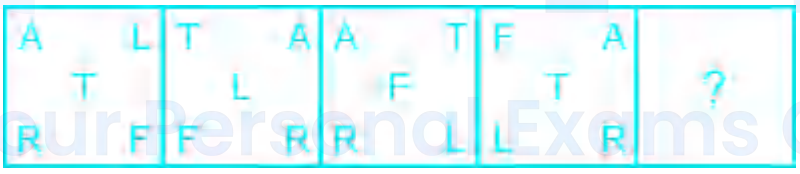

Select the figure from among the given options that can replace the question mark (?) in the following series. **(+1, -0.25)**

a. 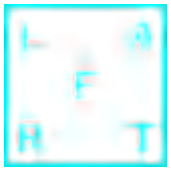

b. 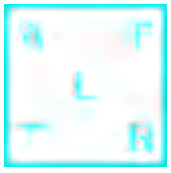

Prepp Download Prepp APP GET IT ON Google Play

c. 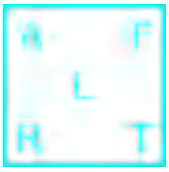

d. 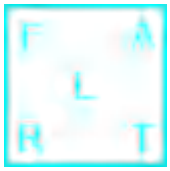

---

12. In a certain code language, 'PAINTS' is written as 'HGMRZK' and 'ROCKY' is written as 'BPXLI'. How will 'HUNTER' be written in that language? **(+1, -0.25)**

a. IUGMSF

b. IVGMFS

c. IVGMES

d. IUGMFS

---

13. Seven students Pawan, Aman, Raman, Sanam, Tanmay, Umang and Vikram took a series of tests. No two students got similar marks. Vikram scored just more than Pawan and Pawan scored just more than Aman. Raman and Tanmay scored the highest and the least marks but not necessarily in the same order. Umang's score was less than only Raman's score. Sanam's score was higher than only one person. Whose score was in between the scores of Pawan and Sanam? **(+1, -0.25)**

a. Vikram

b. Umang

c. Raman

d. Aman

Prepp Download Prepp APP GET IT ON Google Play

14. Six boys G1, G2, G3, G4, G5 and G6 are sitting in a row facing towards the north (not necessarily in the same order). G4 is second to the right of G5. G2 is second to the left of G5. G3 is to the immediate left of G2. G6 is second to the right of G3. How many boys are sitting to the left of G6? **(+1, -0.25)**

a. 2

b. 3

c. 0

d. 1

---

15. Select the option that is related to the fifth alphanumeric-cluster in the same way as the second alphanumeric-cluster is related to the first alphanumeric-cluster and the fourth alphanumeric-cluster is related to the third alphanumeric-cluster. **(+1, -0.25)**

STV20 : WXZ24 :: ABD2 : EFH6 :: IJL10 : ?

a. MNP14

b. MNO14

c. NOP15

d. NOQ15

---

16. Read the given statements and conclusions carefully. Assuming that the information given in the statements is true, even if it appears to be at variance with commonly known facts, decide which of the given conclusions logically follow(s) from the statements. **(+1, -0.25)**

Statements:

Prepp Your Personal Exams Guide

Prepp Download Prepp APP GET IT ON Google Play

I. Some red are mouse.

II. No grey is mouse.

Conclusions:

I. All red are grey.

II. No mouse is grey.

a. Only conclusion I follows

b. None of the conclusions follow

c. Both conclusions I and II follow

d. Only conclusion II follows

---

17. Select the number from among the given options that can replace the question mark (?) in the following series. **(+1, -0.25)**

48, 54, 45, 51, 42, 48, ?

a. 37

b. 33

c. 39

d. 35

---

18. Read the given statements and conclusions carefully. Assuming that the information given in the statements is true, even if it appears to be at variance with commonly known facts, decide which of the given conclusions logically follow(s) from the statements. **(+1, -0.25)**

Prepp Your Personal Exams Guide

Prepp Download Prepp APP GET IT ON Google Play

Statements:

I. Some cars are white.

II. Some locks are white.

Conclusions:

I. All white are locks.

II. No car is a lock.

III. All locks are cars.

a. All the conclusions follow

b. Only conclusion III follows

c. Only conclusion II follows

d. None of the conclusions follow

---

19. Select the letter-cluster from among the given options that can replace the question mark (?) in the following series. **(+1, -0.25)**

TRO, RQM, PPK, NOI, ?

a. LNH

b. LMG

c. LMH

d. LNG

20.

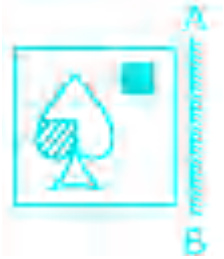

Select the correct mirror image of the given figure when the mirror is placed at line AB as shown. **(+1, -0.25)**

Prepp Download Prepp APP GET IT ON Google Play

a. 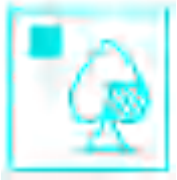

b. 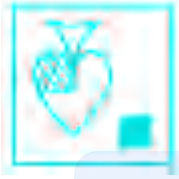

c. 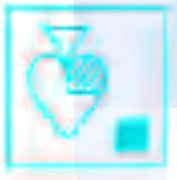

d. 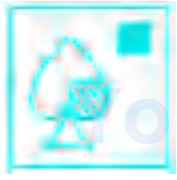

Prepp
Your Personal Exams Guide

21.

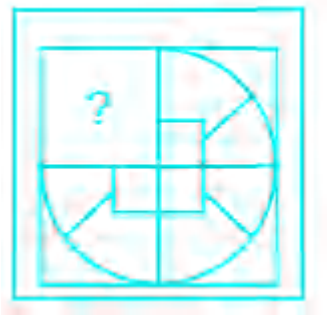

Select the figure from the options that can replace the question mark (?) and complete the pattern. (rotation is not allowed) **(+1, -0.25)**

Prepp Download Prepp APP GET IT ON Google Play

a. 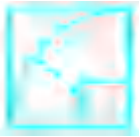

b. 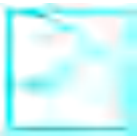

c. 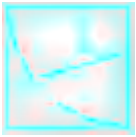

d. 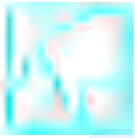

---

22. Six people Akshay, Anurag, Amit, Anubhav, Aryan and Ashish are sitting in a straight row facing North. Neither Akshay nor Amit are sitting at the corners. Amit and Anubhav are immediate neighbour of each other. Aryan is sitting second from the right corner. Only Akshay is sitting in between Anubhav and Ashish. Amit is sitting second to the left of Anurag. **(+1, -0.25)**

Who is sitting in between Anurag and Amit?

a. Ashish

b. Anubhav

c. Akshay

d. Aryan

---

23. In a certain code language, ' **BAG** ' is coded as '71', and ' **VICE** ' is coded as '69'. How will ' **LIKE** ' be coded in that code language? **(+1, -0.25)**

Prepp Download Prepp APP GET IT ON Google Play

a. 71

b. 76

c. 68

d. 65

---

24. In a certain code language, if 'owl' is known as 'peacock', 'peacock' is known as 'cuckoo', 'cuckoo' is known as 'pigeon', and 'pigeon' is known as 'sparrow', then what would be the name of the bird that sings well? **(+1, -0.25)**

a. Pigeon

b. peacock

c. sparrow

d. Cuckoo

25.

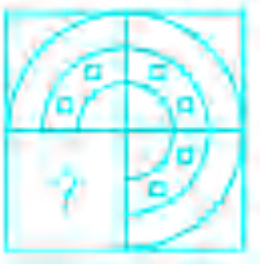

Select the option that can replace the question mark (?) in the given figure and complete the pattern (rotation is not allowed). **(+1, -0.25)**

Your Personal Exams Guide

a. 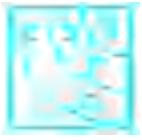

Prepp Download Prepp APP GET IT ON Google Play

b. 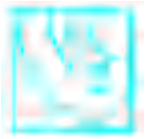

c. 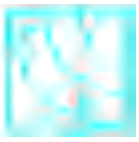

d. 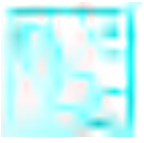

Prepp
Your Personal Exams Guide

Prepp Download Prepp APP GET IT ON Google Play

Numerical Aptitude

26. Ram invested 45% of his salary in a scheme for 3 years which offers 10% per annum compound interest, compounded annually. If he receives Rs. 5,958 as total interest, then find Ram's salary? **(+1, -0.25)**

a. Rs. 45,000

b. Rs. 50,000

c. Rs. 36,000

d. Rs. 40,000

---

27. The length of the longest diagonal that can be placed in a closed cube is $50\sqrt{3}$ cm. What is the total surface area of this cube? **(+1, -0.25)**

a. 15000 cm ^{2}

b. 10000 cm 2

c. 12000 cm 2

d. 6000 cm 2

---

28. Kanti and Jiya together can finish a work in 3 days. If Jiya alone can finish the work in 6 days, then in how many days can Kanti alone finish the work? **(+1, -0.25)**

a. 4 days

b. 6 days

c. 10 days

Prepp Your Personal Exams Guide

Prepp Download Prepp APP GET IT ON Google Play

d. 8 days

---

29. A train P travelling at a speed of 15 m/s is able to cross a platform of 200 meter length completely in 30 seconds. Approximately how long will it take train P to cross a man who is coming towards the train on his bike at a speed of 27 km/h? [Note: Ignore the length of the bike.] **(+1, -0.25)**

a. 15 sec

b. 11.1 sec

c. 16.7 sec

d. 18.3 sec

---

30. Arpit completes a journey in 10 hours. He covers half of the distance at 30 km/h, and the remaining half of the distance at 70 km/h. What is the length of the journey? **(+1, -0.25)**

a. 500 km

b. 320 km

c. 420 km

d. 210 km

---

31. A man divides a certain sum among his wife, his son and his daughter. His wife gets 45% of the sum, his son gets 30% of the sum, and his daughter gets the remaining Rs. 6,25,000. What amount did the wife get? **(+1, -0.25)**

a. Rs. 6,25,000

b. Rs. 7,50,000

Prepp Your Personal Exams Guide

Prepp Download Prepp APP GET IT ON Google Play

c. Rs. 5,00,000

d. Rs. 11,25,000

---

32. What should come in place of the question mark (?) in the following equation? **(+1, -0.25)**

$(?)^2 + ? + 12^3 = 13^2 + 22^2 + 2715$

a. 38

b. 40

c. 34

d. 50

---

33. The average weight of nine persons is 25 kg. If a new person joins this group, then the average weight becomes 26 kg. What is the weight of the new person? **(+1, -0.25)**

a. 35 kg

b. 28 kg

c. 34 kg

d. 30 kg

---

34. Venus marked an article at 60% above its cost price. She sold it at a profit of 20%. Find the discount percentage offered on the article. **(+1, -0.25)**

a. 40%

Prepp Your Personal Exams Guide

Prepp Download Prepp APP GET IT ON Google Play

b. 15%

c. 25%

d. 75%

---

35. The number of adults who come only to walk in a park every day is 140. 18% of the adults come only to accompany their children in the park. 54% of the adults come only to run in the park. What is the total number of adults who come to the park every day (if the adults come for no other activity other than for the given reasons)? **(+1, -0.25)**

a. 400

b. 700

c. 500

d. 560

---

36. Ramesh incurred a loss of 10% after selling a phone. If he had sold the phone for Rs. 1,260 more, then he would have made a profit of 5%. What is the cost price of the phone? **(+1, -0.25)**

a. Rs. 8,600

b. Rs. 8,000

c. Rs. 9,000

d. Rs. 8,400

---

37. The sum of the lengths of the radius and the diameter of a circle is 84 cm. What is the difference between the lengths of the circumference and the **(+1, -0.25)**

Prepp Download Prepp APP GET IT ON Google Play

radius of this circle? [Use $\pi = \frac{22}{7}$]

a. 156 cm

b. 172 cm

c. 148 cm

d. 128 cm

---

38. 1The following table shows a survey conducted in the schools of a city. This survey shows the type of activities teenagers (age 13 to 19 years) are involved in during their leisure time. **(+1, -0.25)**

Activities	Distribution of leisure time
Cell phone	25%
Friends	30%
Net surfing	20%
Watching TV	20%
Playing sports	5%

If a teenager has 6 hours of leisure time in a day, then how much time does he/she spend daily on net surfing?

a. 2 hours 30 minutes

b. 2 hours 12 minutes

c. 1 hour 15 minutes

d. 1 hour 12 minutes

Prepp Download Prepp APP GET IT ON Google Play

39. 470 liters of a mixture of milk and water contains 5% of water. A mischievous boy added some water in the mixture and now there is 6% water in the new mixture. Find the quantity of water added by the boy in the mixture. **(+1, -0.25)**

a. 8 litres

b. 5 litres

c. 10 litres

d. 6 litres

---

40. The value of 30% of 680 + $2\frac{3}{11}$ of 1331 is: **(+1, -0.25)**

a. 3230

b. 3229

c. 3231

d. 3225

Prepp
Your Personal Exams Guide

---

41. Three numbers, a, b and c are said to be in continued proportion if a : b :: b : c. What number must be added to each of the numbers 1, 7 and 25 so that the resulting sums, in that order, may be in continued proportion? **(+1, -0.25)**

a. 2

b. 4

c. 6

d. 5

Prepp Download Prepp APP GET IT ON Google Play

42.

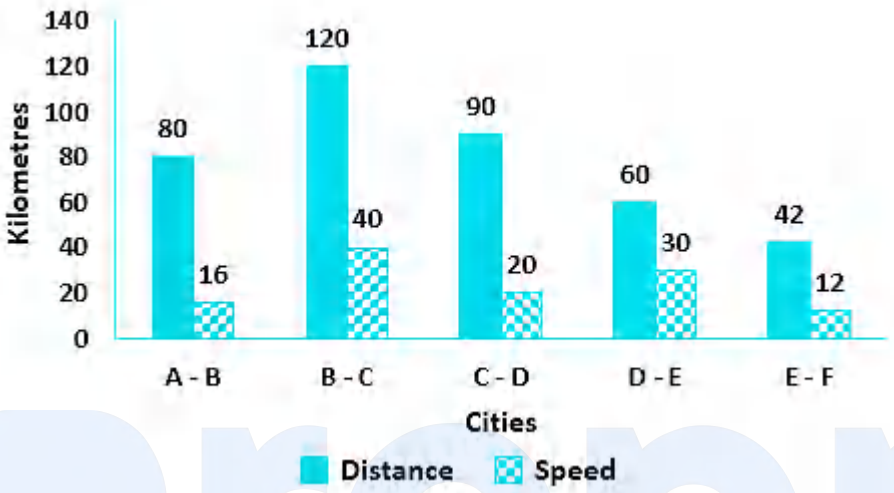

Study the given bar-graph and answer the question the follows. **(+1, -0.25)**

The bar-graph shows the distance (in km) between two cities and speeds (in km/h) of a person to cover the respective distances.

What is the approximate average speed of the person while travelling from city A to city F?

a. 28.55 km/h

b. 19.47 km/h

c. 21.78 km/h

d. 23.91 km/h

43. Anusha purchased a television and a camera for Rs. 12,000 and Rs. 8,000, respectively. She sold the television at a loss of 10 per cent, and the camera at a profit of 12 per cent. What was her overall loss/profit? **(+1, -0.25)**

a. Rs. 240 profit

b. Rs. 450 loss

Prepp Download Prepp APP GET IT ON Google Play

c. Rs. 240 loss

d. Rs. 450 profit

---

44. The larger diagonal of a rhombus is 150% of its smaller diagonal, and its area is 432 cm ^{2}. Find the length (in cm) of the side of the rhombus? **(+1, -0.25)**

a. $2\sqrt{13}$

b. $8\sqrt{13}$

c. $6\sqrt{13}$

d. $4\sqrt{13}$

---

45. There are two numbers such that the first number is 5 times of the second number. If the difference between the first and the second numbers is 120, then what is the average of these two numbers? **(+1, -0.25)**

a. 90

b. 80

c. 95

d. 85

---

46. A alone can do a piece of work in 10 days. B alone can do the same work in 12 days. They work on alternate days starting with A. In how many days will days will they complete $\frac{3}{4}$ of the total work? **(+1, -0.25)**

a. $\frac{47}{3}$ days

b. $\frac{50}{3}$ days

Prepp Your Personal Exams Guide

Prepp Download Prepp APP GET IT ON Google Play

c. $\frac{53}{6}$ days

d. $\frac{49}{6}$ days

---

47. Raja borrowed Rs. 15,000 on simple interest at the rate of 13% per annum and lent it on compound interest at the rate of 15% per annum, compounded annually. What is Raja's gain in two years? **(+1, -0.25)**

a. Rs. 937.50

b. Rs. 1,125.00

c. Rs. 1,080.00

d. Rs. 865.50

48.

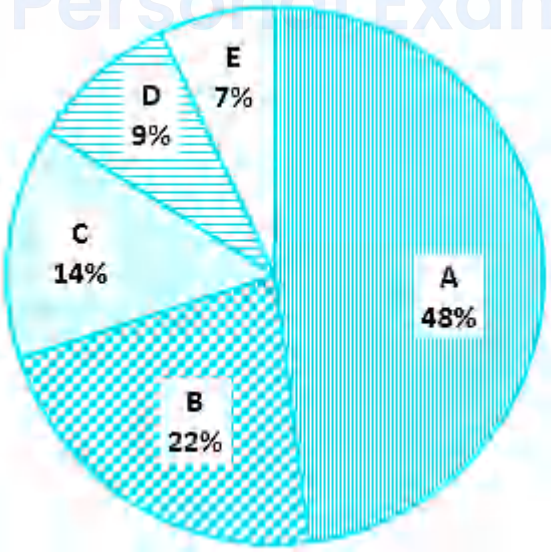

The given pie chart represents the distribution of the percentage of sales of a particular brand of bike from five showrooms, A, B, C, D and E, during 2021. The total number of bikes sold during that year from the five showrooms is 6000. **(+1, -0.25)**

Your Personal Exams Guide

What is the total number of bikes sold from showrooms C and D?

Prepp Download Prepp APP GET IT ON Google Play

a. 1640

b. 1280

c. 1550

d. 1380

---

49. A household of three humans has cats an dogs in the ratio 1 : 2. If the total number of legs in the household is 42, what is the total number of cats in the household? **(+1, -0.25)**

a. 12

b. 6

c. 9

d. 3

---

50. What is the least number which, when divided by 60, 84, and 96, leaves remainders of 28, 52, and 64, respectively? **(+1, -0.25)**

a. 3318

b. 3360

c. 3392

d. 3328

Prepp Download Prepp APP GET IT ON Google Play

General English

51. Select the option that can be used as a one-word substitute for the given group of words. **(+1, -0.25)**

An imaginary name assumed by an author

a. Nomenclature

b. Almanac

c. Pseudonym

d. Platonic

---

52. Select the most appropriate ANTONYM of the given word. **(+1, -0.25)**

Hideous

a. Disgusting

b. Shocking

c. Attractive

d. Ghastly

---

53. The following sentence has been divided into parts. One of them may contain an error. Select the part that contains the error from the given options. If you don't find any error, mark 'No error' as your answer. **(+1, -0.25)**

If he had not dropped out, / he will most certainly have completed / his education by 2023.

a. his education by 2023

Prepp Your Personal Exams Guide

Prepp Download Prepp APP GET IT ON Google Play

b. No error

c. If he had not dropped out

d. he will most certainly have completed

---

54. Select the most appropriate meaning of the given idiom. **(+1, -0.25)**

In the heat of the moment

a. Saying or doing something without thinking due to anger

b. Keep something away from everyone

c. To share information that was previously concealed

d. In a confused or befuddled state of mind

---

55. Select the sentence in which all words are correctly spelt. **(+1, -0.25)**

a. With him he had one of his cheif councellors.

b. Work is due to comence in the coming year.

c. Melt the white and dark chocolate in separate bowls.

d. We did it becuase we felt it our duty to encorage him.

---

56. Select the most appropriate option to fill in the blank. **(+1, -0.25)**

We _____ learn to meet adversity gracefully.

a. have

b. ought

Prepp Download Prepp APP GET IT ON Google Play

c. had

d. must

---

57. **Select the most appropriate meaning of the underlined idiom in the given sentence.** (+1, -0.25)

I accidentally let the cat out of the bag about your promotion.

a. To state the wrong facts

b. To reveal a secret

c. To say something unrealistic

d. To discourage someone

---

58. **Select the option that will improve the underlined part of the given sentence. In case no improvement is needed, select 'No improvement required'.** (+1, -0.25)

He went to bed early to get up on time to attend his morning lecture.

a. get up over time

b. No improvement required

c. get up for time

d. get up at time

---

59. **Select the option that will improve the underlined part of the sentence. In case no improvement is needed, select 'No improvement required'.** (+1, -0.25)

Prepp Download Prepp APP GET IT ON Google Play

He sounded like he were to going cry.

a. No improvement required

b. were going to

c. going to

d. was going to

---

60. **Parts of the following sentence have been given as options. One of them may contain an error. Select the part that contains the error from the given options. If you don't find any error, mark 'No error' as your answer.** **(+1, -0.25)**

Educators must roll up their sleeves and do a more best job of teaching critical thinking.

a. Educators must roll up their sleeves

b. No error

c. and do a more best job

d. of teaching critical thinking

Prepp
Your Personal Exams Guide

---

61. **Select the correctly spelt word.** **(+1, -0.25)**

a. Rudimentry

b. Concious

c. Coalece

d. Reliant

Prepp Download Prepp APP GET IT ON Google Play

62. **Select the option that will improve the underlined part of the given sentence. In case no improvement is needed, select 'No improvement required'.** **(+1, -0.25)**

Grammar is just a natural function of children's brains, <u>and they apply it to</u> whatever they find.

a. No improvement required

b. they applied them to

c. they apply them for

d. they apply that in

---

63. **Select the most appropriate option to fill in the blank.** **(+1, -0.25)**

Can you please _____ this sauce over the pasta?

a. pore

b. power

c. pour

d. purr

---

64. **Select the most appropriate option to fill in the blank.** **(+1, -0.25)**

We deplore the use of _____ against innocent people.

a. reduction

b. violence

Prepp Your Personal Exams Guide

Prepp Download Prepp APP GET IT ON Google Play

c. gentleness

d. humour

---

65. Select the most appropriate synonym of the given word. **(+1, -0.25)**

August

a. Imminent

b. Eminent

c. Permanent

d. Illicit

---

66. The following sentence has been divided into parts. One of them may contain an error. Select the part that contains the error from the given options. If you don't find any error, mark 'No error' as your answer. **(+1, -0.25)**

The panel will / investigate the allegations / owing to the concerned officials.

a. investigate the allegations

b. owing to the concerned officials

c. The panel will

d. No error

---

67. Select the most appropriate option to fill in the blank. **(+1, -0.25)**

A _____ body will fight off the illness naturally without any medicine.

Prepp Your Personal Exams Guide

Prepp Download Prepp APP GET IT ON Google Play

a. happy

b. healthy

c. flabby

d. fresh

---

68. **Select the most appropriate synonym of the given word.** **(+1, -0.25)**

Mandate

a. Question

b. Request

c. Enquire

d. Command

---

69. **Select the most appropriate ANTONYM of the underlined word in the given sentence.** **(+1, -0.25)**

I do not feel it is a laudable plan.

a. noticeable

b. precious

c. commendable

d. disrespected

---

70. **Select the most appropriate option to fill in the blank.** **(+1, -0.25)**

Prepp Your Personal Exams Guide

Prepp Download Prepp APP GET IT ON Google Play

India continues to _____ the highest amount of e-waste, more than China, the US, Japan and Germany.

a. generate

b. remake

c. stake

d. select

---

71. **Direction: In the following passage, some words have been deleted. Read the passage carefully and select the most appropriate option to fill in each blank.** **(+1, -0.25)**

Words convey meaning because they are used in human activities in different forms. Different words may (1) _____ the same thing in different languages and this is what is referred to as 'family resemblance.' In other words, languages help us (2) _____ reality and then communicate it to others. There are tens and thousands of languages in the world and all of them help us (3) _____ express ourselves, which in turn, gives meaning to our life. One's mother tongue is (4) _____ for one's literary growth, but if you want to communicate to a wider audience, then you will (5) _____ to reach out to the target audience in a language they understand.

Select the most appropriate option to fill in blank number 1.

a. meaningful

b. meaning

c. mean

d. meant

Prepp Download Prepp APP GET IT ON Google Play

72. **Direction: In the following passage, some words have been deleted. Read the passage carefully and select the most appropriate option to fill in each blank.** **(+1, -0.25)**

Words convey meaning because they are used in human activities in different forms. Different words may (1) _____ the same thing in different languages and this is what is referred to as 'family resemblance.' In other words, languages help us (2) _____ reality and then communicate it to others. There are tens and thousands of languages in the world and all of them help us (3) _____ express ourselves, which in turn, gives meaning to our life. One's mother tongue is (4) _____ for one's literary growth, but if you want to communicate to a wider audience, then you will (5) _____ to reach out to the target audience in a language they understand.

Select the most appropriate option to fill in blank number 2.

a. commend

b. depend

c. comprehend

d. amend

Prepp
Your Personal Exams Guide

---

73. **Direction: In the following passage, some words have been deleted. Read the passage carefully and select the most appropriate option to fill in each blank.** **(+1, -0.25)**

Words convey meaning because they are used in human activities in different forms. Different words may (1) _____ the same thing in different languages and this is what is referred to as 'family resemblance.' In other words, languages help us (2) _____ reality and then communicate it to others. There are tens and thousands of languages in the world and all of them help us (3) _____ express ourselves, which in

Prepp Download Prepp APP GET IT ON Google Play

turn, gives meaning to our life. One's mother tongue is (4) _____ for one's literary growth, but if you want to communicate to a wider audience, then you will (5) _____ to reach out to the target audience in a language they understand.

Select the most appropriate option to fill in blank number 3.

a. retrospectively

b. secretly

c. effectively

d. lately

---

74. Direction: In the following passage, some words have been deleted. Read the passage carefully and select the most appropriate option to fill in each blank. **(+1, -0.25)**

Words convey meaning because they are used in human activities in different forms. Different words may (1) _____ the same thing in different languages and this is what is referred to as 'family resemblance.' In other words, languages help us (2) _____ reality and then communicate it to others. There are tens and thousands of languages in the world and all of them help us (3) _____ express ourselves, which in turn, gives meaning to our life. One's mother tongue is (4) _____ for one's literary growth, but if you want to communicate to a wider audience, then you will (5) _____ to reach out to the target audience in a language they understand.

Select the most appropriate option to fill in blank number 4.

a. essential

b. unimportant

c. auspicious

Prepp Download Prepp APP GET IT ON Google Play

d. silent

---

75. Direction: In the following passage, some words have been deleted. Read the passage carefully and select the most appropriate option to fill in each blank. **(+1, -0.25)**

Words convey meaning because they are used in human activities in different forms. Different words may (1) _____ the same thing in different languages and this is what is referred to as 'family resemblance.' In other words, languages help us (2) _____ reality and then communicate it to others. There are tens and thousands of languages in the world and all of them help us (3) _____ express ourselves, which in turn, gives meaning to our life. One's mother tongue is (4) _____ for one's literary growth, but if you want to communicate to a wider audience, then you will (5) _____ to reach out to the target audience in a language they understand.

Select the most appropriate option to fill in blank number 5.

a. have

b. should

c. has

d. had

Prepp Your Personal Exams Guide

Prepp Download Prepp APP GET IT ON Google Play

General Awareness

76. Sangrai is a folk dance of which state of India? **(+1, -0.25)**

a. Tripura

b. Goa

c. Bihar

d. Karnataka

---

77. India's southern neighbours across the sea consist of _____ island countries. **(+1, -0.25)**

a. three

b. two

c. four

d. five

Prepp
Your Personal Exams Guide

---

78. Tipu Sultan became the ruler of Mysore in _____. **(+1, -0.25)**

a. 1765

b. 1782

c. 1775

d. 1762

Prepp Download Prepp APP GET IT ON Google Play

79. 'Courage and Conviction : An Autobiography' is the autobiography of which of the following persons? (+1, -0.25)

a. Yogesh Kumar Joshi

b. Dalbir Singh Suhag

c. Manoj Mukund Naravane

d. VK Singh

---

80. Which of the following festivals is associated with the Kamakhya temple of Guwahati? (+1, -0.25)

a. Ambubachi Festival

b. Mando Festival

c. Majuli Festival

d. Sunburn festival

Prepp
Your Personal Exams Guide

---

81. Which of the following states has bi-cameral Legislature as of March 2022? (+1, -0.25)

a. Odisha

b. Gujarat

c. Karnataka

d. Kerala

Prepp Download Prepp APP GET IT ON Google Play

82. Which of the following states launched the 'Mukhyamantri Ration Aapke Dwar Yojana' in October 2021? (+1, -0.25)

a. Punjab

b. Uttarakhand

c. Jharkhand

d. Madhya Pradesh

---

83. What is a measure of the moisture present in air called? (+1, -0.25)

a. Opacity

b. Abrasion

c. Precipitation

d. Humidity

---

84. Which Article of the Constitution of India under the Directive Principles of State Policy talks about organisation of village panchayats? (+1, -0.25)

a. Article 40

b. Article 48

c. Article 43

d. Article 39A

---

85. The first census of Independent India was conducted in _____. (+1, -0.25)

Prepp Download Prepp APP GET IT ON Google Play

a. 1956

b. 1953

c. 1951

d. 1948

---

86. Articles _____ in Part VI of the Constitution deal with the components of state legislature. (+1, -0.25)

a. 168 to 212

b. 198 to 220

c. 112 to 175

d. 134 to 198

---

87. In which language did Banabhatta compose Harshacharita? (+1, -0.25)

a. Prakrit

b. Sanskrit

c. Pali

d. Tamil

---

88. Which of the following statements is correct? (+1, -0.25)

I. Converting plant and animal waste including that from kitchen into manure is called composting.

Prepp Your Personal Exams Guide

Prepp Download Prepp APP GET IT ON Google Play

II. The method of making compost from kitchen garbage using redworms is called vermicomposting.

a. Only I is correct.

b. Neither I nor II is correct.

c. Both I and II are correct.

d. Only II is correct.

---

89. TH Vinayakram is associated with which musical instrument? **(+1, -0.25)**

a. Dholak

b. Sarod

c. Tabla

d. Ghatam

---

90. Which of the following is NOT a tributary of the Indus river? **(+1, -0.25)**

a. Son

b. Kabul

c. Gilgit

d. Shyok

---

91. _____ won the ICC Women's Cricket World Cup 2022. **(+1, -0.25)**

a. Australia

b. England

Prepp Your Personal Exams Guide

Prepp Download Prepp APP GET IT ON Google Play

c. New Zealand

d. India

---

92. Who said, 'One caste, one religion, one God for humankind'? (+1, -0.25)

a. Jyotirao Phule

b. Mahatma Gandhi

c. Shree Narayana Guru

d. Dr. Rajendra Prasad

---

93. The North-South corridor of the Golden Quadrilateral Super Highways links Srinagar and _____. (+1, -0.25)

a. Kannur

b. Kanyakumari

c. Kanchipuram

d. Kozhikode

---

94. Which of the following is the correct chronological order of early Turkish rulers who ruled over Delhi from the year 1206 to 1290? (+1, -0.25)

a. Shamsuddin Illutmish, Raziyya, Qutubuddin Aybak

b. Qutubuddin Aybak, Raziyya, Shamsuddin Illtutmish

c. Qutubuddin Aybak, Shamsuddin Illtutmish, Raziyaa

Prepp Your Personal Exams Guide

Prepp Download Prepp APP GET IT ON Google Play

d. Raziyya, Shamsuddin Illtutmish, Qutubuddin Aybak

---

95. Which cell organelle performs the principal function of packaging materials? (+1, -0.25)

a. Vacuoles

b. Endoplasmic reticulum

c. Lysosome

d. Golgi apparatus

---

96. Pushkar lake is situated in which district of Rajasthan? (+1, -0.25)

a. Jaipur

b. Ajmer

c. Bikaner

d. Alwar

Prepp Your Personal Exams Guide

---

97. Who among the following won the first ever individual Olympic medal for India? (+1, -0.25)

a. Rajyavardhan Rathore

b. PT Usha

c. Khashaba Jadhav

d. Abhinav Bindra

Prepp Download Prepp APP GET IT ON Google Play

98. In February 2022, beverage maker Coca-Cola signed _____ as the brand ambassador for Thums Up. (+1, -0.25)

a. Mahendra Singh Dhoni

b. Ranveer Singh

c. Akshay Kumar

d. Shah Rukh Khan

---

99. 'Padma Vibhushan' winner Pandit Birju Maharaj was a famous _____ dancer. (+1, -0.25)

a. Odissi

b. Kathak

c. Bharatanatyam

d. Manipuri

Prepp
Your Personal Exams Guide

100. What chemical element does 'H' stand for in the science periodic table? (+1, -0.25)

a. Helium

b. Hydrogen

c. Holmium

d. Mercury

Prepp Download Prepp APP GET IT ON Google Play

Answers

1. **Answer: a**

Explanation:

The logic followed here is:

1st alphabet + 2.

2nd alphabet + 3.

3rd alphabet getting reversed.

Given code:- GRV : IUE :: XCB : ?

Alphabetic	A	B	C	D	E	F	G	H	I	J	K	L	M
Positional value	1	2	3	4	5	6	7	8	9	10	11	12	13
Positional value	26	25	24	23	22	21	20	19	18	17	16	15	14
Alphabetic	Z	Y	X	W	V	U	T	S	R	Q	P	O	N

First pair:

GRV : IUE

G(7 + 2) = I(9)

R(18 + 3) = U(21)

V(22) = E(5), Opposite letter

Similarly,

Second pair

XCB : ?

X(24 + 2)= Z(26)

C(3 + 3) = F(6)

Prepp Your Personal Exams Guide

Prepp Download Prepp APP GET IT ON Google Play

B(2) = Y(25), Opposite letter

Therefore, **'?'** will be replaced by **'ZFY'**

Hence, the correct answer is **"Option (1)".**

---

2. **Answer: a**

Explanation:

The logic followed here is:

(First number × 3) + 5 = Second number

Given: 339 : 1022 :: 58 : 179 :: 25 : ?

First pair:

(339 × 3) + 5 = 1017 + 5 = 1022

Second pair:

(58 × 3) + 5 = 174 + 5 = 179

Third pair

(25 × 3) + 5 = 75 + 5 = 80

Therefore, **'?'** will be replaced by **'80'**

Hence, the correct answer is **"Option (1)".**

---

3. **Answer: c**

Explanation:

The image embedded in the given figure is as shown below:

Prepp Your Personal Exams Guide

Prepp Download Prepp APP GET IT ON Google Play

No.	Option	Question	Answer
1.	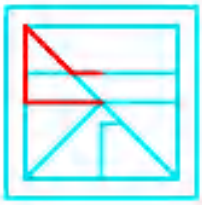	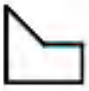	Not Embedded
2.	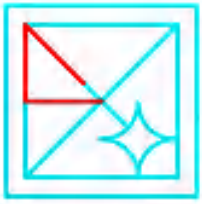	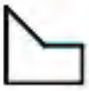	Not Embedded
3.	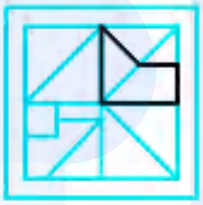	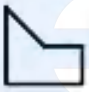	Embedded
4.	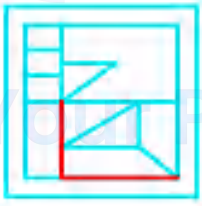	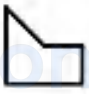	Not Embedded

Hence, "O ption 3" is the correct answer.

---

4. **Answer: a**

Explanation:

The logic followed here is:

Square of the first number : Next number

Prepp Download Prepp APP GET IT ON Google Play

23 : 529

$(23)^2 = 529$

for,

26 : 676

$(26)^2 = 676$

Option(1)

$\Rightarrow (24)^2 = 576$

$\Rightarrow 576 = 576$

$\Rightarrow$ LHS = RHS

Option(2)

$\Rightarrow (16)^2 = 196$

$\Rightarrow 256 = 196$

$\Rightarrow$ LHS $\neq$ RHS

Option(3)

$\Rightarrow (18)^2 = 324$

$\Rightarrow 324 = 400$

$\Rightarrow$ LHS $\neq$ RHS

Option(4)

$\Rightarrow (22)^2 = 444$

$\Rightarrow 484 = 444$

$\Rightarrow$ LHS $\neq$ RHS

Prepp Your Personal Exams Guide

Prepp Download Prepp APP GET IT ON Google Play

Therefore, only 24 : 576 is showing the same pattern as given in the question.

Hence, the correct answer is **"Option (1)".**

---

5. **Answer: a**

Explanation:

The logic followed here is:

Alphabetic	A	B	C	D	E	F	G	H	I	J	K	L	M
Positional value	1	2	3	4	5	6	7	8	9	10	11	12	13
Positional value	26	25	24	23	22	21	20	19	18	17	16	15	14
Alphabetic	Z	Y	X	W	V	U	T	S	R	Q	P	O	N

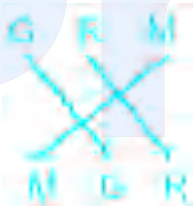

for, GRM : MGR

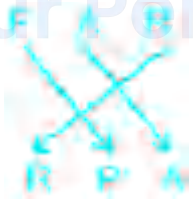

Similarly, for PAR:

Therefore, 'PAR' is related to **'RPA'**

Hence, the correct answer is **"Option (1)".**

---

6. **Answer: c**

Explanation:

Prepp Download Prepp APP GET IT ON Google Play

The logic followed here is:

For every **next box** , there is an **addition of two more squares** .

First box = 4 squares,

Second box = 6 squares,

Third box = 8 squares,

Fourth box = 10 squares,

So, the fifth box will have 12 squares.

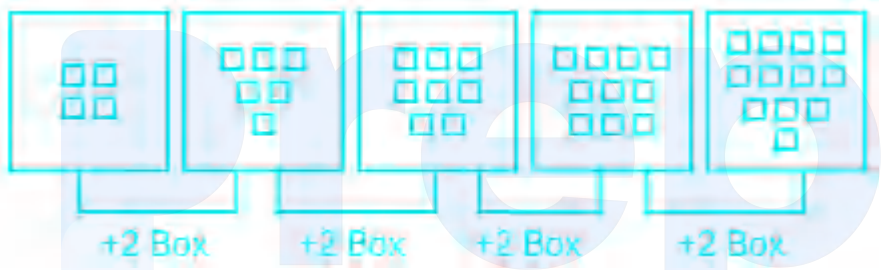

Only option (3) has a box having 12 squares.

Therefore, '?' will be replaced by the image of option (3).

Hence, the correct answer is **"Option(3)".**

Your Personal Exams Guide

---

7. **Answer: b**

Explanation:

The logic followed here is: Alphabets + 3.

Alphabetic	A	B	C	D	E	F	G	H	I	J	K	L	M
Positional value	1	2	3	4	5	6	7	8	9	10	11	12	13
Positional value	26	25	24	23	22	21	20	19	18	17	16	15	14
Alphabetic	Z	Y	X	W	V	U	T	S	R	Q	P	O	N

'HOPE' is written as 'KRSH'

Prepp Download Prepp APP GET IT ON Google Play

H(8 + 3) = K(11)

O(15 + 3) = R(18)

P(16 +3) = S(19)

E(5 + 3) = H(8)

for,

'RAGF' = 'UDJI'

R(18 + 3) = U(21)

A(1 + 3) = D(4)

G(7+ 3) = J(10)

F(6 + 3) = I(9)

Similarly, for MNCK

'MNCK' = '?'

M(13 + 3) = P(16)

N(14 + 3) = Q(17)

C(3 + 3) = F(6)

K(11 + 3) = N(14)

Therefore, **'?'** will be replaced by **'PQFN'**

Hence, the correct answer is **"Option (2)".**

---

8. **Answer: d**

Explanation:

Prepp Your Personal Exams Guide

Prepp Download Prepp APP GET IT ON Google Play

Bodmas Table:

B	Brackets in order (), {}, []	ब्रैकेट (), {}, [] क्रम में
O	of	का
D	Division (÷)	विभाजन (÷)
M	Multiplication (×)	गुणा (×)
A	Addition (+)	जोड़ (+)
S	Subtraction (−)	घटाव (−)

Given Equation :- 35 ÷ 4 × 48 + 70 – 10 = 40

Option(1) 35 and 48, – and ÷

After Interchange:

⇒ 48 - 4 × 35 +**70 ÷ 10**= 40

⇒ 48 -**4 × 35**+ 7 = 40

⇒**48**- 140**+ 7**= 40

⇒**55 - 140**= 40

⇒ - 95 ≠ 40

⇒ LHS ≠ RHS

Option(2) 70 and 10, + and –

After Interchange:

⇒ **35 ÷ 4**× 48 - 10 + 70 = 40

⇒**8.75 × 48**- 10 + 70 = 40

⇒**420**- 10**+ 70**= 40

⇒**490 - 10**= 40

⇒ 480 ≠ 40

Prepp Download Prepp APP GET IT ON Google Play

⇒ LHS ≠ RHS

Option(3) 4 and 48, × and +

After Interchange:

⇒ 35 ÷ 48 + 4 × 70 - 10 = 40

⇒ 0.791 + 4 × 70 - 10 = 40

⇒ 0.791 + 280 - 10 = 40

⇒ 280.791 - 10 = 40

⇒ 270.791 ≠ 40

⇒ LHS ≠ RHS

Option(4) 70 and 48, ÷ and ×

After Interchange:

⇒ 35 × 4 ÷ 70 + 48 – 10 = 40

⇒ 35 × 0.0571 + 48 - 10 = 40

⇒ 2 + 48 - 10 = 40

⇒ 50 - 10 = 40

⇒ 40 = 40

⇒ LHS = RHS

Therefore, interchanging 70 and 48, ÷ and × satisfies the given equation.

Hence, the correct answer is **"Option (4)".**

---

9. **Answer: d**

Prepp Your Personal Exams Guide

Prepp Download Prepp APP GET IT ON Google Play

Explanation:

BODMAS Table:

B	Brackets in order (), {}, []	ब्रैकेट (), {}, [] क्रम में
O	of	का
D	Division (÷)	विभाजन (÷)
M	Multiplication (×)	गुणा (×)
A	Addition (+)	जोड़ (+)
S	Subtraction (−)	घटाव (−)

Given Equation:- 9 + 6 ÷ 4 − 5 + 3 = 10

Option(1) 6 and 10

After replacing the numbers:

⇒ 9 +**10 ÷ 4**− 5 + 3 = 6

⇒ **9 + 2.5**− 5**+ 3**= 6

⇒**14.5 − 5**= 6

⇒ 9.5 ≠ 6

⇒ LHS ≠ RHS

option(2) 10 and 5

After replacing the numbers:

⇒ 9 +**6 ÷ 4**− 10 + 3 = 5

⇒**4 + 1.5**− 10**+ 3**= 5

⇒**8.5 − 10**= 5

⇒ −2.5 ≠ 5

⇒ LHS ≠ RHS

Prepp Download Prepp APP GET IT ON Google Play

Option(3) 9 and 3

After replacing the numbers:

⇒ 3 +6 ÷ 4- 5 + 9 = 10

⇒3 + 1.5- 5+ 9= 10

⇒13.5 - 5= 10

⇒ 7.5 ≠ 10

⇒ LHS ≠ RHS

Option(4) 4 and 3

After replacing the numbers:

⇒ 9 +6 ÷ 3 - 5 + 4 = 10

⇒9 + 2- 5+ 4= 10

⇒15 - 5= 10

⇒10 = 10

⇒ LHS = RHS

Prepp Your Personal Exams Guide

Therefore, the interchanging 4 and 3 will satisfies the equation.

Hence, the correct answer is **"Option (4)".**

---

10. **Answer: a**

Explanation:

The logic followed here is: **Prime number : Next Prime number**

Here,

Prepp Download Prepp APP GET IT ON Google Play

29 : 31

29 and 31 are the consecutive Prime numbers.

for, 19 : 23

19 and 23 are the consecutive Prime numbers.

Similarly, for 31 : 37

31 and next prime number 37 are the consecutive Prime numbers.

Hence, the correct answer is **"37"** .

⭐ **Alternate Method**

Here,

29 : 31

⇒ 29 **+ 2** = 31

for, 19 : 23

⇒ 19 **+ 2 + 2** = 23

Similarly,

31 : ?

31 **+ 2 + 2 + 2** = 37

Therefore, '?' will be replaced by '37'

Hence, the correct answer is **"Option (1)".**

---

11. **Answer: c**

Explanation:

Prepp Download Prepp APP GET IT ON Google Play

The logic followed here is:

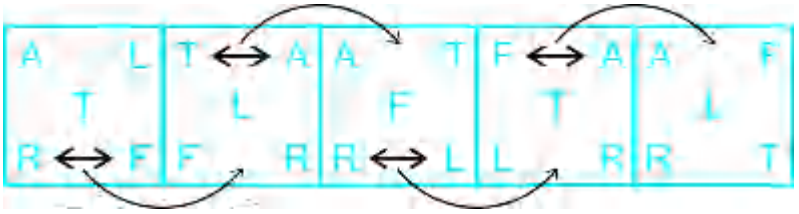

Step I: The letters on the Top and Bottom are shifted to their places in the next box.

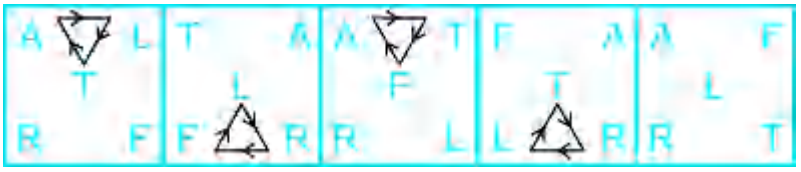

Step II: The letters in the top/bottom along with the middle are shifted to their positions in triangle form in alternate boxes .

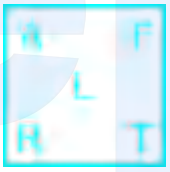

Thus, the next image will be:

Hence, the correct answer is '**option 3**'.

Prepp Your Personal Exams Guide

12. Answer: b

Explanation:

Alphabets and their positional values:

Alphabets	A	B	C	D	E	F	G	H	I	J	K	L	M
Positional value	1	2	3	4	5	6	7	8	9	10	11	12	13
Positional value	26	25	24	23	22	21	20	19	18	17	16	15	14
Alphabets	Z	Y	X	W	V	U	T	S	R	Q	P	O	N

The pattern followed in the given codes is:

Prepp Download Prepp APP GET IT ON Google Play

- **All the alphabets are coded as opposite alphabets.**
- **The code is written in reversed direction.**

Here, 'PAINTS' is written as 'HGMRZK':

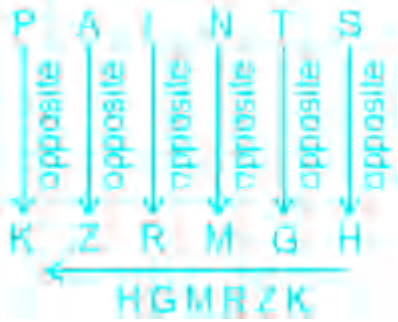

'ROCKY' is written as 'BPXLI'

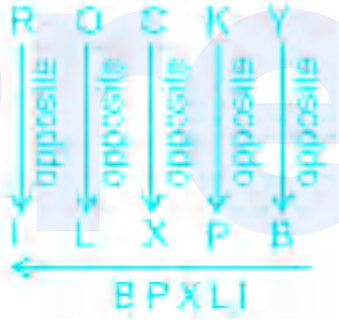

Similarly, for 'HUNTER'

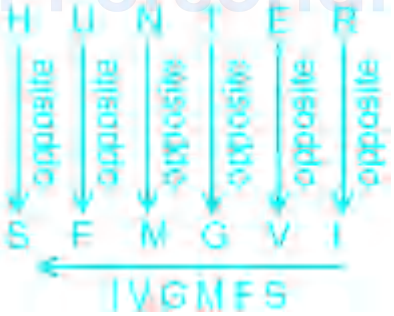

So, 'HUNTER' is written as 'IVGMFS':

Hence the correct answer is **"Option 2".**

---

13. Answer: d

Prepp Download Prepp APP GET IT ON Google Play

Explanation:

According to the question,

1. Highest marks is scored by Raman and least marks scored by Tanmay.

Raman > _____ > _____ > _____ > _____ > _____ > Tanmay

2. Umang's score was less than only Raman's score.

Raman > Umang > _____ > _____ > _____ > _____ > Tanmay

3. Sanam scored was higher than only one person.

Raman > Umang > _____ > _____ > _____ > Sanam > Tanmay

4. Pawan scored just more than Aman.

5. Vikram scored just more than Pawan.

Vikram > Pawan > Aman.

So, the order from highest marks to lowest will be:

Raman > Umang > Vikram > Pawan > Aman > Sanam > Tanmay

Therefore, ' **Aman** ' has scored between Pawan and Sanam.

Hence, the correct answer is **"Option (4)".**

---

14. Answer: a

Explanation:

Given: Six boys G1, G2, G3, G4, G5 and G6.

1) G4 is second to the right of G5.

2) G2 is second to the left of G5.

Prepp Download Prepp APP GET IT ON Google Play

3)

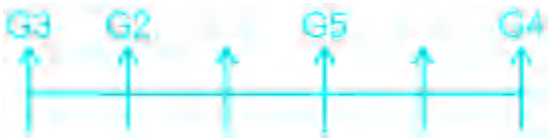

G3 is to the immediate left of G2.

4) G6 is second to the right of G3.

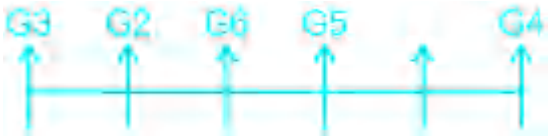

And, G1 will sit on the remaining place.

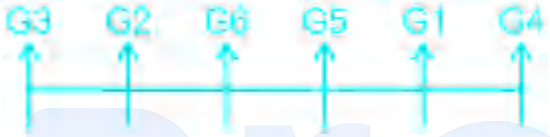

Here, there are **2**boys sitting to the left of G6

Hence, the correct answer is '**option 1**'.

---

15. Answer: a

Explanation:

The logic followed here is: **Letter/Number + 4**

STV20 : WXZ24 :: ABD2 : EFH6 :: IJL10 : ?

First pair

STV20 : WXZ24

S(19 + 4) = W(23)

T(20 + 4) = X(24)

V(22 + 4) = Z(26)

Prepp Download Prepp APP GET IT ON Google Play

20 + 4 = 24

Second pair

ABD2 : EFH6

A(1 + 4) = E(5)

B(2 + 4) = F(6)

D(4 + 4) = H(8)

2 + 4 = 6

Similarly,

Third pair

IJL10 : ?

I(9 + 4) = M(13)

J(10 + 4) = N(14)

L(12 + 4) = P(16)

10 + 4 = 14

Prepp Your Personal Exams Guide

Therefore, **'?'** will be replaced by **'MNP14'**

Hence, the correct answer is **"Option (1)".**

---

16. **Answer: d**

Explanation:

Statements:

I. Some red are mouse.

Prepp Download Prepp APP GET IT ON Google Play

II. No grey is mouse.

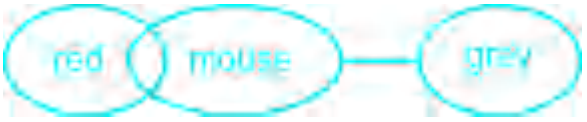

According to the given statements, the least possible Venn diagram is:

Now, checking the conclusions:

I. All red are grey → False (Because some red are mouse and no grey is mouse. So those red that is mouse will also not grey).

II. No mouse is grey → **True** (Because no grey is mouse so no mouse is grey is true).

Thus, Only conclusion II follows

Hence, the correct answer is '**option 4**'.

---

17. **Answer: c**

Explanation:

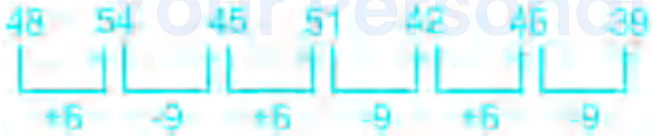

The logic followed here is:

Therefore, '?' will be replaced by '39'

Hence, the correct answer is **"Option (3)".**

---

18. **Answer: d**

Explanation:

Prepp Download Prepp APP GET IT ON Google Play

Statements:

I. Some cars are white.

II. Some locks are white.

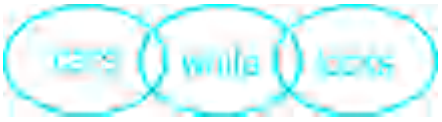

According to the given statements the least possible Venn diagram s

Now, Let's check all the conclusions:

I. All white are locks - False (Because Some locks are white, so All white are locks can be possible, not definite).

II. No car is a lock - False (Because no definite relation given between them, so it can be possible only).

III. All locks are cars - False (Because no definite relation given between them, so it can be possible only).

So, None of the conclusions follow.

Hence, the correct answer is '**option 4**'.

Your Personal Exams Guide

---

19. **Answer: d**

Explanation:

The alphabets and their positions are:

Alphabets	A	B	C	D	E	F	G	H	I	J	K	L	M
Positional value	1	2	3	4	5	6	7	8	9	10	11	12	13
Positional value	26	25	24	23	22	21	20	19	18	17	16	15	14
Alphabets	Z	Y	X	W	V	U	T	S	R	Q	P	O	N

Prepp Download Prepp APP GET IT ON Google Play

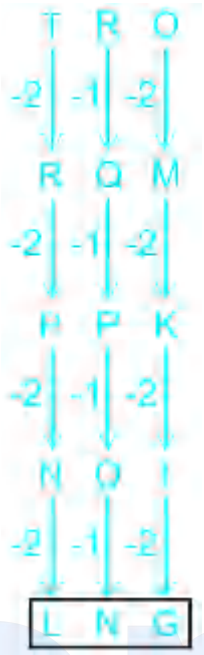

The logic here is:

Thus, the next letter cluster will be ' **LNG** '.

Hence, the correct answer is ' **option 4** '.

---

20. **Answer: a**

Explanation:

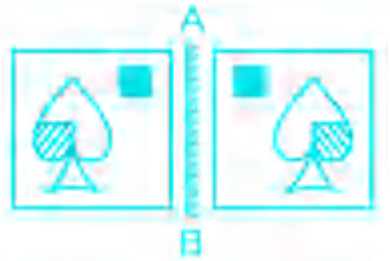

The correct mirror image of the given figure when the mirror is held at the right side is:

Hence, the correct answer is **"Option (1),**

⭐ Additional Information

Prepp Download Prepp APP GET IT ON Google Play

In Mirror image left side and right side changed vice-versa where top and bottom remain same.

Reflection of an object into the water is its water image. It appears by inverting an object vertically i.e. upside down.

The water image of the figure looks like the mirror image of the figure in case the mirror is horizontally at the bottom of the figure.

Water image is just a reflection where top and bottom part of the images changed where left and right side of the image remain same.

---

21. Answer: a

Explanation:

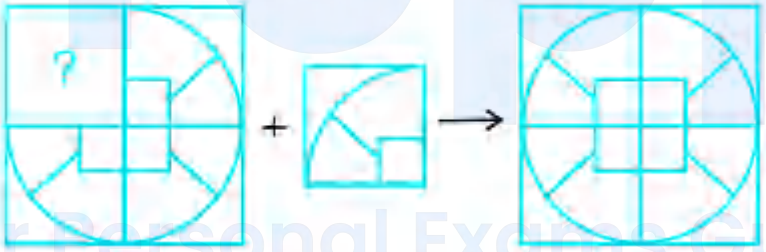

The logic followed here is:

From the above, figure, it is clear that only option (1) completes the given figure.

Hence, the correct answer is **"Option (1)".**

22.

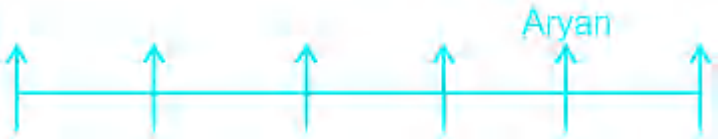

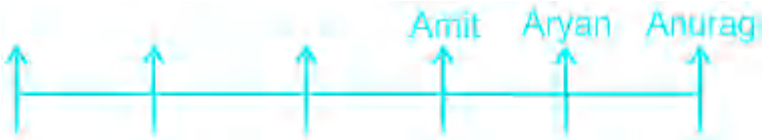

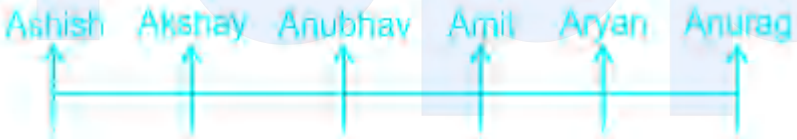

Answer: d

Explanation:

According to the givens statements we have:

Prepp Download Prepp APP GET IT ON Google Play

Six people Akshay, Anurag, Amit, Anubhav, Aryan, and Ashish are sitting in a straight row facing North.

1) Aryan is sitting second from the right corner.

2) Neither Akshay nor Amit are sitting at the corners.

3) Amit is sitting second to the left of Anurag.

4) Amit and Anubhav are immediate neighbour of each other.

5) Only Akshay is sitting in between Anubhav and Ashish.

Thus, **Aryan** is sitting between Anurag and Amit.

Your Personal Exams Guide

Hence, the correct answer is '**option 4**'.

---

23. Answer: a

Explanation:

The logic followed here is:

Alphabetic	A	B	C	D	E	F	G	H	I	J	K	L	M
Positional value	1	2	3	4	5	6	7	8	9	10	11	12	13
Positional value	26	25	24	23	22	21	20	19	18	17	16	15	14
Alphabetic	Z	Y	X	W	V	U	T	S	R	Q	P	O	N

Prepp Download Prepp APP GET IT ON Google Play

Sum of the reverse positional value.

Now,

BAG → YZT(reversed)

Y(25) + Z(26) + T(20) = 71.

for, VICE:

VICE → ERXV(reversed)

E(5) + R(18) + X(24) + V(22) = 69.

Similarly, for LIKE:

LIKE → ORPV (reversed)

O(15) + R(18) + P(16) + V(22) = 71

So, LIKE will be coded as 71.

hence, the correct answer is **"Option (1)".**

---

24. Answer: a

Prepp Your Personal Exams Guide

Explanation:

The logic followed here is:

Bird	Called
Owl	Peacock
Peacock	Cuckoo
Cuckoo	**Pigeon**
Pigeon	Sparrow

Prepp Download Prepp APP GET IT ON Google Play

The bird that sings well is 'cuckoo',

and in the given code language the 'cuckoo' is known as **'pigeon'**

Hence, the correct answer is **"Option (1)".**

---

25. **Answer: b**

Explanation:

The correct pattern is:

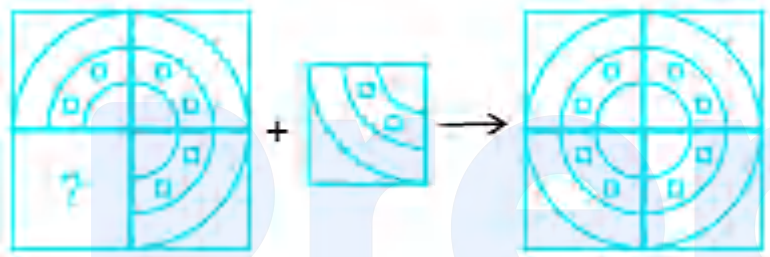

Hence, the correct answer is **"Option (2)".**

---

26. **Answer: d**

Your Personal Exams Guide

Explanation:

Given:

Principal = P

Rate = 10%

Amount = Rs. 5,958

Time = 3 years

Formula used:

Prepp Download Prepp APP GET IT ON Google Play

$A = P(1 + r/100)^t$

where, A = Amount, P = Principal, r = Rate of interest , t = time

Calculation:

$A = P(1 + r/100)^t$

$\Rightarrow P + 5958 = P(1 + \frac{10}{100})3$

$\Rightarrow P + 5958 = P(\frac{11}{10})3$

$\Rightarrow P + 5958 = P(\frac{1331}{1000})$

$\Rightarrow 5958 = \frac{331}{1000} P$

$\Rightarrow P = 5958 \times \frac{1000}{331}$

$\Rightarrow P = 18000$

Now, according to question,

45% of Salary = 18000

⇒ Salary = 18000/0.45 = 40,000

∴ The required value of Salary is Rs. 40,000.

Prepp Your Personal Exams Guide

---

27. Answer: a

Explanation:

Given:

The longest diagonal is 50√3 cm.

Concept used:

Diagonal = a√3

Prepp Download Prepp APP GET IT ON Google Play

The total surface area of cube = $6a^2$

Calculations:

According to the question,

$a\sqrt{3} = 50\sqrt{3}$

$\Rightarrow a = 50$

Hence, the Side of the cube = 50 cm

Now, Total surface area of cube = $6a^2 = 6 \times (50)^2 = 15000 cm^2$

Hence, The Required value of the total surface area is 15,000 cm^2.

---

28. Answer: b

Explanation:

Given:

Kanti and Jiya complete a work in = 3 days

Jiya complete the work in = 6 days

Calculation:

One day's work of (Kanti + Jiya) = 1/3

One day's work of Jiya = 1/6

According to the question:

Kanti's one day's work = 1/3 – 1/6 = (2-1)/6 = 1/6

∴ Kanti can complete the work in 6 days.

Prepp Your Personal Exams Guide

Prepp Download Prepp APP GET IT ON Google Play

29. **Answer: b**

Explanation:

Given:

Train P travelling at a speed of 15m/s covers 200m in 30 seconds.

Speed of a man on a bike = 27 km/h.

Calculations:

Let the length of the train = x.

Now, According to the question:

Distance = Speed × Time

(200 + x) = 15 × 30

⇒200 + x = 450

⇒x = 250 m

Hence, the length of the train is 250 m.

Prepp Your Personal Exams Guide

Now, the speed of a man on the bike is given 27 km/h

= 27 × $\frac{5}{18}$ m/s

= 7.5 m/s

So, Time taken by train to pass the man is

= Distance/ Speed (Here distance is the length of the train and speed = relative speed)

= $\frac{250}{15+7.5}$

= $\frac{250}{22.5}$

Prepp Download Prepp APP GET IT ON Google Play

= 11.1 seconds

Hence, The time taken by the train to pass the man is 11.1 seconds.

---

30. **Answer: c**

Explanation:

Given:

Total time taken = 10 hours

The car travels half of the distance with a speed of 30 km/hr and other half at a speed of 70 km/hr

Formula used:

Time = Distance/Speed

Calculation:

Let the total distance of the journey be 2x km

Time taken to travel first half of the journey = x/30 hours

Time taken to complete other half = x/70 hours

Total time = x/30 + x/70 hours

⇒ 10 = (7x + 3x)/210

⇒ 10x = 2100

⇒ x = 210

Total distance = 2x = 2 × 210 km = 420 km

∴ Total distance of the journey is 420 km.

Prepp Your Personal Exams Guide

Prepp Download Prepp APP GET IT ON Google Play

31. **Answer: d**

Explanation:

Given:

Wife got 45% of total amount,

Son got 30% of total amount

And daughter got the remaining Rs.6,25,000

Calculations:

Let total amount be x.

According to the question,

Daughter got {100 -(45 + 30)}% of total amount, but she got Rs.6,25,000

So, {100 -(45 + 30)}% of x= 6,25,000

⇒ (100 - 75)% of (x) = 6,25,000

⇒ 25% of x = 6,25,000

⇒ 0.25x = 6,25,000

⇒x = Rs. 25,00,000

Hence, total amount is Rs.25,00,000

So, wife got

= 45% of 25,00,000

= 0.45 × 25,00,000

= Rs.11,25,000

Hence, Wife got Rs.11,25,000.

Prepp Your Personal Exams Guide

Prepp Download Prepp APP GET IT ON Google Play

32. **Answer: b**

Explanation:

Given:

$(?)^2 + ? + 123 = 132 + 222 + 2715$

Calculations:

Let the ? be x.

Now, according to question,

$(x)^2 + x + 123 = 132 + 222 + 2715$

$\Rightarrow x^2 + x + 1728 = 169 + 484 + 2715$

$\Rightarrow x^2 + x + 1728 - (169 + 484 + 2715) = 0$

$\Rightarrow x^2 + x - 1640 = 0$

$\Rightarrow x^2 + 41x - 40x - 1640 = 0$

$\Rightarrow x(x + 41) - 40(x + 41) = 0$

$\Rightarrow (x + 41)(x - 40) = 0$

Hence, The value of x is 40 and - 41, but only option available is 40.

Hence, The required value is 40.

33. **Answer: a**

Explanation:

Given :

Prepp Download Prepp APP GET IT ON Google Play

The average weight of 9 persons is 25 kg.

The average weight becomes 26 kg when a new member joins.

Formula used :

Average = Sum of all observation values/Number of observations

Calculations :

According to the question

Total weight of the 9 people = 25 × 9 = 225 kg

Weight of the 10 people including new person = 26 × 10 = 260 kg

Weight of the New person = 260 - 225

⇒ 35 kg

∴ The weight of the new person is 35 Kg.

---

34. Answer: c

Explanation:

Prepp Your Personal Exams Guide

Given:

Marked price (MP) = 160% of Cost price (C.P.)

Profit = 20%

Formula used:

Cost price × (100 + Profit percentage)/100 = Selling price

Marked Price × (100 - Discount percentage)/100 = Selling price

Calculation:

Prepp Download Prepp APP GET IT ON Google Play

Let the cost price be 100 and the discount percentage be D

So, Marked price = 160 and Selling price = 120

According to the Question,

$160 \times (100 - D)/100 = 120$

$\Rightarrow (100 - D) = 3 \times 100/4$

$\Rightarrow 100 - D = 75$

$\Rightarrow D = 25$

∴ Discount percentage = 25%

---

35. Answer: c

Explanation:

Given:

The number of adults who comes to walk in park is 140.

18% of adults come to accompany their children.

54% of adults who comes only to run in the park.

Calculations:

According to the question,

$\{100 - (18 + 54)\}\%$ of Total adults = 140

$\Rightarrow (100 - 72)\%$ of Total adults = 140

$\Rightarrow 28\%$ of Total adults = 140

$\Rightarrow 0.28 \times$ Total adults = 140

Prepp Download Prepp APP GET IT ON Google Play

⇒ Total adults = 140/0.28 = 500

∴ **The total number of adults is 500.**

---

36. **Answer: d**

Explanation:

Given:

Ramesh lost 10% in selling a phone.

If he had sold the phone for Rs. 1260 more then the he would have made a profit of 5%.

Calculations:

Let the cost price (C.P.) of the phone be Rs. x.

Selling price (S.P.) of the phone = x – (10% of x) = x – 0.1x = 0.9x (∵ S.P. = C.P. – Loss)

If S.P. is Rs. 1260 more: -

Gain% = 5%

⇒ Gain = 5% of x = 0.05x

S.P. of the phone = 0.9x + 1260

⇒ x + 0.05x = 0.9x + 1260 (∵ S.P. = C.P. + Gain)

⇒ 0.15x = 1260

⇒ x = Rs. 8400

Hence, x = Rs.8,400

∴ **The Cost price of phone is Rs.8,400.**

Prepp Download Prepp APP GET IT ON Google Play

37. **Answer: c**

Explanation:

Given:

Radius + Diameter = 84 cm

Formula used:

Diameter = 2 x Radius

Circumference = 2πr

Calculations:

Let the radius be R then, Diameter be 2R.

Now, according to question,

R + 2R = 84

⇒ 3R = 84

⇒ R = 28

So, The circumference = 2πr = 2 × $\frac{22}{7}$ × 28 = 176 cm

Now, difference between Circumference and radius is

= 176 - 28

= 148 cm

Hence, the required difference is 148 cm.

---

38. **Answer: d**

Prepp Your Personal Exams Guide

Prepp Download Prepp APP GET IT ON Google Play

Explanation:

Given:

The table showing a survey showing the type of activities teenagers(age 13 to 19 years) are involved in during leisure time.

Activities	Distribution of leisure time
Cell phone	25%
Friends	30%
Net surfing	20%
Watching TV	20%
Playing sports	5%

Teenagers have 6 hours leisure time a day.

Calculations:

Time spent on Net surfing

= 20% of 6 hours

= 0.20 × 6

= 1.2 hours

= 1 hour + 0.2 × 60 minutes

= 1 hour + 12 minutes

Hence, Leisure Time spent on Net surfing is 1 hour and 12 minutes.

---

39. **Answer: b**

Prepp Your Personal Exams Guide

Prepp Download Prepp APP GET IT ON Google Play

Explanation:

Given:

A mixture of 470 liters of milk and water contains 5% water.

Calculation:

Let x liter water be added

5% of 470 liter = 23.5 liter water

Now, according to question,

$\frac{23.5+x}{470+x}$ × 100 = 6 (∵ x liter water will also be added in mixture)

⇒ 2350 + 100x = 2820 + 6x

⇒ 94x = 470

⇒ x = 5 liter

∴ 5 liter water must be added to make water 6% in the new mixture.

Prepp Your Personal Exams Guide

40. Answer: b

Explanation:

Calculations:

30% of 680 + $2\frac{3}{11}$ of 1331

= 30% × 680 + $2\frac{3}{11}$ × 1331

= 0.30 × 680 + $\frac{25}{11}$ of 1331

= 204 + 3025

= 3229

Prepp Download Prepp APP GET IT ON Google Play

Hence, The Required simplified value is 3229.

---

41. **Answer: a**

Explanation:

Given:

1,7 and 25 should be in a continued proportion

Concept:

Continued proportion means the ratio between the first and the second is equal to the ratio between the second and the third.

Calculation:

let x is added to each number

(1 + x)/(7 + x) = (7 + x)/(25 + x)

⇒ (1 + x) (25 + x) = (7 + x) (7 + x)

⇒ 25 + 25x + x + x 2 = 49 + 14x + x 2

⇒ 12x = 24

⇒ x = 2

∴ 2 must be added to each of the numbers 1, 7 and 25 so that the resulting numbers may be in a continued proportion.

---

42. **Answer: c**

Explanation:

Given:

Prepp Your Personal Exams Guide

Prepp Download Prepp APP GET IT ON Google Play

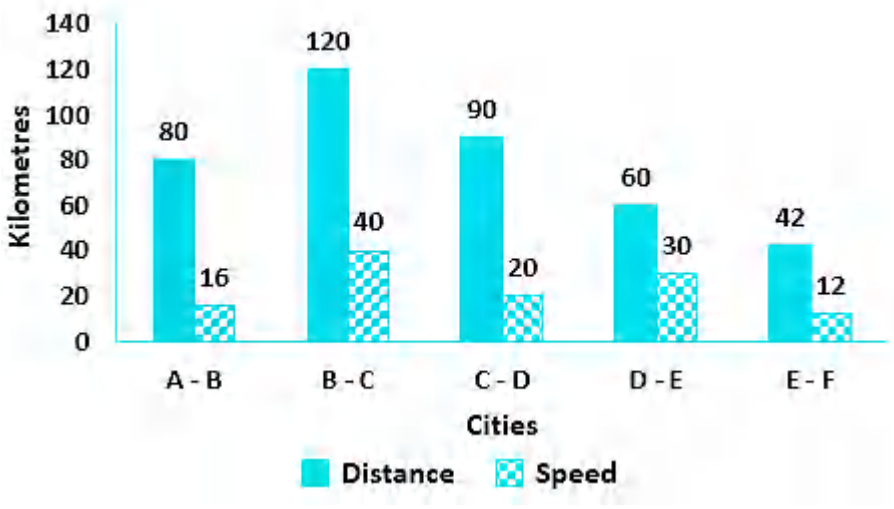

The bar graph representing the distance between two cities and the speed of person to cover the distance.

Formula used:

Timd = Distance/speed

Calculations:

Time taken in covering the distance A-B is

= 80/16 = 5 h

Time taken in covering the distance B-C is

= 120/40 = 3 h

Time taken in covering the distance C-D is

= 90/20 = 4.5 h

Time taken in covering the distance D-E is

= 60/30 = 2 h

Time taken in covering the distance E-F is

= 42/12 = 3.5 h

Prepp Download Prepp APP GET IT ON Google Play

Now, Total distance from A to F = 80 + 120 + 90 + 60 + 42 = 392 Km

Total time taken to cover A-F = 5 + 3 + 4.5 + 2 + 3.5 = 18 h

So, Average Speed

= Total distance/ Total time taken

= 392/18

= 21.77..... ~ 21.78 Km/h

Hence, The average speed is 21.78 Km/h.

---

43. **Answer: c**

Explanation:

Given:

CP of Television = Rs.12,000

Loss in Tv = 10 %

CP of Camera = Rs.8,000

Profit in Camera = 12 %

Formula used:

SP = $\frac{100-loss\%}{100}$ × CP = $\frac{100+profit\%}{100}$ × CP

Calculations:

According to question,

SP(television) = $\frac{100-10}{100}$ × 12,000 = 0.9 × 12000 = Rs.10,800

SP(Camera) = $\frac{100+12}{100}$ × 8,000 = 1.12 × 8000 = Rs.8,960

Prepp Download Prepp APP GET IT ON Google Play

Total CP = 12,000 + 8,000 = Rs.20,000

Total SP = 10,800 + 8,960 = Rs.19,760

So, Total Loss is

= Total SP - Total CP

= 20,000 - 19,760

= Rs.240

∴ **Total loss is Rs.240.**

---

44. Answer: c

Explanation:

Given:

Larger diagonal of a rhombus is 150% of its smaller diagonal

Area = 432 cm 2

Formula used:

Area of rhombus = (1/2) × first diagonal × second diagonal

Side 2 = Half of first diagonal 2 + Half of second diagonal 2

Calculations:

Let the length of smaller diagonal of rhombus = 'l' cm

So, the length of larger diagonal of rhombus = 150% of l = (3l/2) cm

From the question:

(1/2) × l × (3l/2) = 432

Prepp Download Prepp APP GET IT ON Google Play

⇒ 3l 2 = 1728

⇒ l = 24

The length of smaller diagonal = 24 cm

The length of larger diagonal = 24 × (3/2) = 36 cm

So,

Side of rhombus = √[(36/2) 2 + (24/2) 2]

= √[324 + 144]

= 6√13 cm

∴ The side of the rhombus is 6√13 cm.

---

45. Answer: a

Explanation:

Given:

First number is 5 times the second number,

Difference between first and second number is 120.

Calculations:

Let, '5X' be the Second number and 'X' be the First number.

Now, it is given that the difference between them is 120.

⇒ X - Y = 120

⇒ 5X - X = 120

⇒ X = 30

Prepp Your Personal Exams Guide

Prepp Download Prepp APP GET IT ON Google Play

Hence, Numbers are 150 and 30.

Now, Average = (150 + 30)/2 = 180/2 = 90

Hence, the required value is 90 .

---

46. **Answer: d**

Explanation:

Given:

Time taken by A to do a work = 10 days

Time taken by B to do the same work = 12 days

Calculations:

Total work

= LCM(10, 12)

= 60

Efficiency of A = 60/10 = 6

Efficiency of B

= 60/12 = 5

So, work done in 2 alternate days = 6 + 5 = 11

Now, 3/4 of total work= 60 × 3/4

= 45

Now, Time taken to complete 44 work = 44/11 = 4 pair = 4 × 2 = 8 days

And the next day A wil work again to complete the remaining 1unit work = 1/6

Prepp Your Personal Exams Guide

Prepp Download Prepp APP GET IT ON Google Play

Hence Total time= 8 + 1/6

Hence, The time taken by A and B working alternatively to complete the work is $\frac{49}{6}$ days.

---

47. Answer: a

Explanation:

Given:

Principal = Rs. 15,000

Rate of simple interest = 13%

Time = 2 years

Rate for Compound interest = 15%

Formula Used:

Amount = Principal × (1 + Rate/100) Time

Calculation:

Simple interest = PRT/100 = (15000 × 13 × 2) / 100 = 3,900

Amount to be returned = Rs. 15000(1 + 15/100) 2 = 15000 × $\frac{529}{400}$

⇒ Rs.19,837.50

Interest = Amount - Principal = 19,837.50 - 15,000 = 4,837.50

Gain = CI - SI = 4,837.50 - 3,900 = Rs.937.50

∴ The gain is Rs. 937.50.

---

48. Answer: d

Prepp Download Prepp APP GET IT ON Google Play

Explanation:

Given:

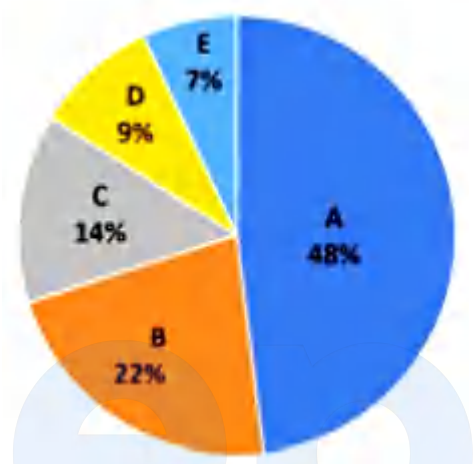

The pie chart represents the distribution of the percentage of sales of a particular brand of bike from five showrooms, A, B, C, D and E, during 2021. The total number of bikes sold during that year from the five showrooms is 6000.

Calculations:

Number of bikes sold in showroom C

= 14% of 6000

= 0.14 × 6000

= 840

Number of bikes sold in showroom D

= 9% of 6000

= 0.09 × 6000

= 540

Total Number of bikes sold in showroom C and D is = 840 + 540 = 1380

Hence, the required value is 1380.

Prepp Your Personal Exams Guide

Prepp Download Prepp APP GET IT ON Google Play

49. **Answer: d**

Explanation:

Given:

A household has 3 humans and the cat and the dogs are in ratio 1 : 2,

The total number of legs is 42.

Calculations:

Let the number of cats be x and dogs be 2x.

Then, According to question,

Humans(2) + Cats(4) + Dogs(4) = 42

⇒ 3(2) + x(4) + 2x(4) = 42

⇒ 6 + 4x + 8x = 42

⇒ 12x = 36

⇒ x = 3

Hence, The total number of cats is x = 3.

Prepp Your Personal Exams Guide

50. **Answer: d**

Explanation:

Given:

The least number which, when divided by 60, 84, and 96, leaves remainders of 28, 52, and 64, respectively.

Prepp Download Prepp APP GET IT ON Google Play

Calculations:

Here, (60 - 28) = 32,

(84 - 52) = 32 and

(96 - 64) = 32

The required number = (LCM of 60, 84, 96) - 32 = 3360 - 32 = 3328

∴ The least number, which when divided by 60, 84 and 96 leaves 28, 52 and 64 as remainders respectively is 3328 .

---

51. Answer: c

Explanation:

The correct answer is: **Pseudonym**

⭐ Key Points

- **Pseudonym**: A fictitious name, especially one used by an author. (एक काल्पनिक नाम, विशेष रूप से एक लेखक द्वारा प्रयोग किया जाता है)
- So, it is clear that '**Pseudonym**' can be used as a one-word substitute for '**An imaginary name assumed by an author**'

Therefore, the correct answer is option 3 .

⭐ Additional Information

- **Nomenclature**: The devising or choosing of names for things, especially in a science or other discipline. (विशेष रूप से विज्ञान या अन्य अनुशासन में चीजों के लिए नामों का चयन या चयन)
- **Almanac**: An annual calendar containing important dates and statistical information such as astronomical data and tide tables. (एक वार्षिक कैलेंडर जिसमें महत्वपूर्ण तिथियां और सांख्यिकीय जानकारी जैसे खगोलीय डेटा और ज्वार तालिकाएं होती हैं)
- **Platonic**: A relationship that is purely spiritual and not physical. (एक रिश्ता जो विशुद्ध रूप से आध्यात्मिक है और शारीरिक नहीं)

Prepp Download Prepp APP GET IT ON Google Play

52. **Answer: c**

Explanation:

The correct answer is: **Attractive**

⭐ Key Points

- **Hideous**: Offensive, extremely ugly, or shocking. (आपत्तिजनक, अत्यंत बदसूरत या चौंकाने वाला)
- Let us look at the meaning of the given options.
  - **Disgusting**: Extremely unpleasant or unacceptable. (अत्यंत अप्रिय या अस्वीकार्य)
  - **Shocking**: Causing indignation or disgust; offensive. (आक्रोश या घृणा पैदा करना; अप्रिय)
  - **Attractive**: Arousing interest or pleasure: charming. (रुचि या आनंद जगाना: आकर्षक)
  - **Ghastly**: Horrifying and repellent in appearance or aspect. (दिखने या पहलू में भयावह और विकर्षक)
- From the meaning of the given words, it is clear that the most appropriate antonym of the word '**Hideous**' is '**Attractive**'.

Therefore, the correct answer is option 3 .

Prepp Your Personal Exams Guide

53. **Answer: d**

Explanation:

The erroneous part of the sentence is: **he will most certainly have completed**

⭐ Key Points

- Replace the modal verb " **will** " with " **would** " to correct the sentence.
- The sentence is written in the past perfect tense.
- We can use the **past perfect** to show the order of two past events.

Prepp Download Prepp APP GET IT ON Google Play

- The **past perfect shows the earlier action** and the **past simple shows the later action** .
- In this sentence, the first action is If he had not dropped out and the second action is then he would have completed his education.
- So " **would** " should be used here.
- Therefore, the correct answer is **option 4** , which contains the error in it.

Corrected sentence: If he had not dropped out, he will most certainly have completed his education by 2023.

---

54. Answer: a

Explanation:

The correct answer is: **Saying or doing something without thinking due to anger**

⭐ Key Points

- The idiom "**In the heat of the moment**" means to say or do something without thinking because of anger or excitement. (क्रोध या उत्तेजना के कारण बिना सोचे-समझे कुछ कहना या करना)
  - Example - *The argument got pretty nasty, and, in the heat of the moment, we both said some things we really regret.*
- So, it is clear that the most appropriate meaning of the given idiom "**In the heat of the moment**" is "**Saying or doing something without thinking due to anger**"
- Hence, the correct answer is option 1.

---

55. Answer: c

Explanation:

The correct answer is: **Melt the white and dark chocolate in separate bowls.**

Prepp Download Prepp APP GET IT ON Google Play

⭐ Key Points

- **Option 1** : The erroneous spelling is "**cheif councellors** " and the correct spelling should be " **chief counsellors** ".
- **Option 2** : The erroneous spelling is " **comence** " and the correct spelling should be " **commence** ".
- **Option 4** : The erroneous spellings are " **becuase** " and " **encourage** ." The correct spelling should be " **because** " and " **encourage** ."
- So, the only sentence in which all words are correctly spelt is written in option 3.

Thus, **option 3** is the correct answer.

---

56. Answer: d

Explanation:

The correct answer is: **must**

⭐ Key Points

- Let us look at the correct usage of the given verbs.
  - **Have** : Used with the pronouns I, you, we, and they for the present tense.
  - **Ought** : Indicates correctness or duty, often when criticizing the actions of another.
  - **Had** : The past tense and past participle of 'have' and used in the past tense.
  - **Must** : Used to express obligation, give orders and give advice
- The implied meaning of the sentence is: Adversity should teach us how to handle it graciously.
- So, as per the use of the verbs, the best fit for this sentence is " **must** ." as the sentence is talking about a general need.

Thus, **option 4** is the correct answer.

Complete sentence: *We **must** learn to meet adversity gracefully.*

Prepp Download Prepp APP GET IT ON Google Play

57. **Answer: b**

Explanation:

The correct answer is: **To reveal a secret**

⭐ Key Points

- The idiom "**let the cat out of the bag**" means to allow a secret to be known, usually without intending to. (एक रहस्य को जानने की अनुमति देने के लिए, आमतौर पर बिना इरादे के)
  - Example - *I was trying to keep the party a secret, but Rahul went and let the cat out of the bag.*
- So, it is clear that the most appropriate meaning of the given idiom "**let the cat out of the bag**" is "**To reveal a secret**"
- Hence, the correct answer is option 2.

---

58. **Answer: b**

Explanation:

Prepp Your Personal Exams Guide

The correct answer is: **No improvement required**

⭐ Key Points

- **Get up** : To rise from bed after sleeping.
- ' **On time** ' means at the arranged or correct time.
- The preposition " **on** " is always used for a general time.
- So, the sentence is both grammatically and conceptually correct.

Therefore, the correct answer is **option 2** .

---

59. **Answer: d**

Prepp Download Prepp APP GET IT ON Google Play

Explanation:

The correct answer is: **was going to**

⭐ Key Points

- Replace " **were to going** " with " **was going to** " in order to correct the sentence.
- The singular verb " **was** " is used with the third-person singular pronoun **he** and **she** .
- If we use the preposition " **to** " before the verb, the have to use " **to+infinitive** " which is the " **to+ base form of the verb** ."
- But if we use "was to go cry" the sentence becomes meaningless.
- So, " **was going to cry** " should be used here to give the sentence a proper meaning.

Therefore, the correct answer is **option 4.**

Corrected sentence:*He sounded like he was going to cry.*

---

60. **Answer: c**

Explanation:

Prepp Your Personal Exams Guide

The erroneous part of the sentence is: **and do a more best job**

⭐ Key Points

- Replace " **more best** " with " **better** " to correct the sentence.
- **More** means a greater or additional amount or degree of something. It is a comparative degree which is used to compare two or more things.
- **Best** is the superlative adjective of " **good** ."
- So, we cannot use a comparative and a superlative simultaneously in a single sentence.
- The sentence is talking about how educators can do more in their respective sectors in comparison to their present form.
- So, the best word choice should be " **better** ."

Prepp Download Prepp APP GET IT ON Google Play

- **Better** is the comparative degree of "good" which means more desirable, satisfactory, or effective.

Therefore, the correct answer is **option 3** , which contains an error in it.

Corrected sentence:*Educators must roll up their sleeves and do a**better**job of teaching critical thinking.*

---

61. Answer: d

Explanation:

The correctly spelt word is: **Reliant**

⭐ Key Points

- **Reliant** : D ependent on someone or something. (भरोसा करने वाला)

Thus, the correct answer is **option 4** which is correctly spelt.

⭐ Additional Information

- **Rudimentry** : The correct spelling should be '**Rudimentary**' which means only basic, and not deep or detailed. (बुनियादी)
- **Concious** : The correct spelling should be '**Conscious** ' which means aware of and responding to one's surroundings. (जागरूक)
- **Coalece** : The correct spelling should be ' **Coalesce** ' which means come together to form one mass or whole. (संगठित होना)

---

62. Answer: a

Explanation:

The correct answer is: **No improvement is required**

⭐ Key Points

Prepp Download Prepp APP GET IT ON Google Play

- In this sentence " **children's** " is a plural noun and for a plural noun the plural pronoun " **they** " is used.
- **Grammar** is a non-living thing so the pronoun " **it** " is used.
- The verb " **apply** " always takes the preposition " **to** " after it.
- **Apply to** means to be applicable or relevant.
- Therefore, the sentence is both grammatically and conceptually correct.

Thus, the correct answer is **option 1. (No improvement required)**

---

63. **Answer: c**

Explanation:

The correct answer is: **pour**

⭐ Key Points

- Let us look at the meaning of the given words.
  - **Pore** : A very small hole in the skin of people or other animals, or a similar hole on the surface of plants or rocks.
  - **Power** : The ability or capacity to do something or act in a particular way.
  - **Pour** : To make a liquid or other substance flow from a container in a continuous stream.
  - **Purr** : To make a soft, low, continuous sound.
- So, as per the meaning of the given words " **pour** " is the most appropriate option.

Therefore, the correct answer is **option 3** .

Complete sentence:*Can you please pour this sauce over the pasta?*

---

64. **Answer: b**

Explanation:

Prepp Your Personal Exams Guide

Prepp Download Prepp APP GET IT ON Google Play

The correct answer is: **violence**

⭐ Key Points

- Let us look at the meaning of the given words.
  - **Reduction**: The action or fact of making something smaller or less in amount, degree, or size. (कमी)
  - **Violence**: Behaviour involving physical force intended to hurt, damage, or kill someone or something. (हिंसा)
  - **Gentleness**: The quality of being kind, tender, or mild-mannered. (सज्जनता)
  - **Humour**: The quality of being amusing or comic, especially as expressed in literature or speech. (हास्य)
- So, as per the meaning of the given words "**violence**" is the most appropriate option.

Therefore, the correct answer is option 2 .

Complete sentence: *We deplore the use of violence against innocent people.*

---

65. **Answer: b**

Explanation:

Prepp Your Personal Exams Guide

The correct answer is: **Eminent**

⭐ Key Points

- **August** means having great importance and respect in society. (समाज में बहुत महत्व और सम्मान है)
- Marked option **Eminent** means famous and respected within a particular sphere. (प्रख्यात)
- It is clear that '**August**' and '**Eminent**' are similar in meaning.
- Therefore the correct answer is option 2.

⭐ Additional Information

- **Imminent**: Likely to happen very soon. (आसन्न)

Prepp Download Prepp APP GET IT ON Google Play

- **Permanent**: Lasting or intended to last or remain unchanged indefinitely. (स्थायी)
- **Illicit**: Forbidden by law, rules, or custom. (अवैध)

---

66. **Answer: b**

Explanation:

The erroneous part of the sentence is: **owing to the concerned officials**

⭐ Key Points

- The error lies in the choice of verb and preposition.
- Replace " **owing to** " with " **made by** " to correct the sentence.
- **Owing to** means because of something.
- So, using "owing to" is making the sentence meaningless and complicated.
- The correct verb and preposition " **made by** " should be used here to make the sentence a meaningful one.
- **Made by** means produced in the stated way or place.
- The implied meaning of the sentence is: The panel will look into the arguments presented by the authorities in question.

Therefore, the correct answer is **option 2** which contains the error in it.

Corrected sentence: *The panel will investigate the allegations made by the concerned officials.*

---

67. **Answer: b**

Explanation:

The correct answer is: **healthy**

⭐ Key Points

- Let us look at the meaning of the given words.

Prepp Download Prepp APP GET IT ON Google Play

- **Happy** : Feeling or showing pleasure or contentment. (प्रसन्न)
- **Healthy** : In a good physical or mental condition; in good health. (सेहतमंद)
- **Flabby** : Lacking strength, vitality, or effectiveness. (कोमल)
- **Fresh** : Something as new or recently made, as being not spoiled or not preserved. (ताज़ा)

- As we know health is related to the body, therefore as per the meaning of the given words " **healthy** " is the most appropriate option.
- Thus, the correct answer is **option 2** .

Complete sentence:*A healthy body will fight off the illness naturally without any medicine.*

---

68. Answer: d

Explanation:

The correct answer is: **Mandate**

⭐ Key Points

- **Mandate** means an official order or commission to do something. (शासनादेश)
- Marked option **Command** means to give an authoritative or peremptory order. (आदेश)
- It is clear that '**Mandate**' and '**Command**' are similar in meaning.
- Therefore the correct answer is option 4.

⭐ Additional Information

- **Question**: A matter requiring resolution or discussion. (सवाल)
- **Request**: An act of asking politely or formally for something. (अनुरोध)
- **Enquire**: Ask for information from someone. (पूछताछ)

---

69. Answer: d

Prepp Download Prepp APP GET IT ON Google Play

Explanation:

The correct answer is: **Disrespected**

⭐ Key Points

- **Laudable** : An action, idea, or aim deserving of praise and commendation. (प्रशंसनीय)
- Let us look at the meaning of the given options.
  - **Noticeable** : Easily seen or noticed; clear or apparent. (ध्यान देने योग्य)
  - **Precious** : Something of great value; not to be wasted or treated carelessly. (कीमती)
  - **Commendable** : Worthy of high praise. (सराहनीय)
  - **Disrespected** : Show a lack of respect for; insult. (अपमान)
- From the meaning of the given words, it is clear that the most appropriate antonym of the word ' **Laudable** ' is ' **Disrespected**'.

Therefore, the correct answer is option 4 .

---

70. Answer: a

Explanation:

Your Personal Exams Guide

The correct answer is: **generate**

⭐ Key Points

- Let us look at the meaning of the given words.
  - **Generate** : T o cause something to exist. (बनाना)
  - **Remake** : To m ake something again or differently. (पुनर्निर्माण)
  - **Stake** : A share or a financial involvement in something such as a business. (शेयर)
  - **Select** : C arefully choose as being the best or most suitable. (चुनना)
- The implied meaning of the sentence is: India continues to produce more electronic garbage than China, the US, Japan, and Germany combined.

Prepp Download Prepp APP GET IT ON Google Play

- So, as per the meaning of the given words " **generate** " should be used here.
- Therefore, the correct answer is **option 1** .

Complete sentence:*India continues to generate the highest amount of e-waste, more than China, the US, Japan and Germany.*

---

71. Answer: c

Explanation:

The correct answer is: **mean**

⭐ Key Points

- Let's look at the meaning of the given words.
  - **Meaningful (adjective**): Having a meaning or purpose.
  - **Meaning (noun)**: Represents something's intent or purpose.
  - **Mean (verb)**: Intend to convey or refer to a particular thing; signify.
  - **Meant**: The past tense and past participle of the 'mean.'
- **Verbs** are the action words in a sentence that describe what the subject is doing. Here, " **Different words** " are performing the action that is giving the meaning of different languages.
- So, as per the meaning of the given words "**mean**" is the most appropriate option.
- The implied meaning of the sentence is: Various terms in different languages may indicate the same thing, which is referred to as 'family resemblance.'
- Therefore, the correct answer is option 3 .

Complete passage: *Words convey meaning because they are used in human activities in different forms. Different words may **(1) mean** the same thing in different languages and this is what is referred to as 'family resemblance.' In other words, languages help us (2) _____ reality and then communicate it to others. There are tens and thousands of languages in the world and all of them help us (3) _____ express ourselves, which in turn, gives meaning to our life. One's mother tongue is (4) _____ for one's literary growth, but if you want to communicate to a wider*

Prepp Download Prepp APP GET IT ON Google Play

audience, then you will (5) _____ to reach out to the target audience in a language they understand.

---

72. **Answer: c**

Explanation:

The correct answer is: comprehend

⭐ Key Points

- Let's look at the meaning of the given words.
  - **Commend** : Praise formally or officially. (सराहना करना)
  - Depend : Be controlled or determined by. (निर्भर करना)
  - Comprehend : Grasp mentally; understand. (समझना)
  - Amend : To change the words of something written. (सुधार करना)
- So, as per the meaning of the given words " comprehend " is the most appropriate option.
- The implied meaning of the sentence is: Languages assist us in understanding reality and communicating it to others.
- Therefore, the correct answer is option 3 .

Complete passage: *Words convey meaning because they are used in human activities in different forms. Different words may (1) mean the same thing in different languages and this is what is referred to as 'family resemblance.' In other words, languages help us**(2)comprehend**reality and then communicate it to others. There are tens and thousands of languages in the world and all of them help us (3) _____ express ourselves, which in turn, gives meaning to our life. One's mother tongue is (4) _____ for one's literary growth, but if you want to communicate to a wider audience, then you will (5) _____ to reach out to the target audience in a language they understand.*

---

73. **Answer: c**

Prepp Download Prepp APP GET IT ON Google Play

Explanation:

The correct answer is: **Effectively**

⭐ Key Points

- Let's look at the meaning of the given words.
  - **Retrospectively**: With consideration of past events or situations. (पूर्वव्यापी)
  - **Secretly**: In a secret way; without others knowing. (गुप्त रूप से)
  - **Effectively**: In such a manner as to achieve a desired result. (प्रभावी रूप से)
  - **Lately**: Recently; not long ago. (हाल ही में)
- So, as per the meaning of the given words "**effectively**" is the most appropriate option.
- The implied meaning of the sentence is: There are tens of thousands of languages around the globe, and they all allow us to communicate properly, which brings significance to our lives.
- Therefore, the correct answer is option 3 .

Complete passage: *Words convey meaning because they are used in human activities in different forms. Different words may (1) mean the same thing in different languages and this is what is referred to as 'family resemblance.' In other words, languages help us (2) comprehend reality and then communicate it to others. There are tens and thousands of languages in the world and all of them help us **(3)effectively** express ourselves, which in turn, gives meaning to our life. One's mother tongue is (4) _____ for one's literary growth, but if you want to communicate to a wider audience, then you will (5) _____ to reach out to the target audience in a language they understand.*

---

74. Answer: a

Explanation:

The correct answer is: **Essential**

⭐ Key Points

Prepp Download Prepp APP GET IT ON Google Play

- Let's look at the meaning of the given words.
  - **Essential**: Absolutely necessary; extremely important. (आवश्यक)
  - **Unimportant**: Lacking in importance or significance. (महत्वहीन)
  - **Auspicious**: Conducive to success; favourable. (अनुकूल)
  - **Silent**: Not making or accompanied by any sound. (चुपचाप)
- So, as per the meaning of the given words " **Essential**" is the most appropriate option.
- The implied meaning of the sentence is: One's mother tongue is vital for literary development.
- Therefore, the correct answer is option 1 .

Complete passage: *Words convey meaning because they are used in human activities in different forms. Different words may (1) mean the same thing in different languages and this is what is referred to as 'family resemblance.' In other words, languages help us (2) comprehend reality and then communicate it to others. There are tens and thousands of languages in the world and all of them help us (3) effectivelyexpress ourselves, which in turn, gives meaning to our life. One's mother tongue is**(4) essential**for one's literary growth, but if you want to communicate to a wider audience, then you will (5) _____ to reach out to the target audience in a language they understand.*

Prepp Your Personal Exams Guide

75. **Answer: a**

Explanation:

The correct answer is: Have

⭐ Key Points

- Let's look at the use of the given verbs.
  - Have : Used with the pronouns I, you, we, and they.
  - Should : Used to say that something is the proper or best thing to do, or to say that someone ought to do something or must do something.
  - Has : Used with he, she, and it.
  - Had : The past tense and past participle of have.

Prepp Download Prepp APP GET IT ON Google Play

- In this sentence of the passage the 2nd person pronoun " **you** " is mentioned already.
- So, as per the use of the given words " Have " is the most appropriate option.
- Therefore, the correct answer is option 1 .

Complete passage: *Words convey meaning because they are used in human activities in different forms. Different words may (1) mean the same thing in different languages and this is what is referred to as 'family resemblance.' In other words, languages help us (2) comprehend reality and then communicate it to others. There are tens and thousands of languages in the world and all of them help us (3) effectivelyexpress ourselves, which in turn, gives meaning to our life. One's mother tongue is (4) essential for one's literary growth, but if you want to communicate to a wider audience, then you will**(5) have**to reach out to the target audience in a language they understand.*

---

76. **Answer: a**

Explanation:

The correct answer is **Tripura**.

⭐ **Key Points**

- **The Sangria dance** is a **traditional Indian dance** performed by the **Mog tribal community** on the **occasion of the Sangria festival** during the **month of Chaitra** of the **Bengali calendar year** .
- It **originated in Tripura** ,**India** .**Mogs** are **Buddhist** and have a **close affinity** with **Burmese Buddhism** .
- On **26 January 2018** , on **India's Republic day** ,**Rajpath witnessed** for the first time a **traditional dance** of the **Mog tribe of Tripura** , the land of **plentiful myths and legends** .
- For the **first time** ,**150 tribal** students selected from **25 schools in three districts of Tripura** will perform the traditional **'Sangria dance'** in the ceremonious **Republic Day parade** .

⭐ **Additional Information**

Prepp Download Prepp APP GET IT ON Google Play

- **Jat-Jatin** is the most popular **folk dance of North Bihar** , especially in the **Mithila** and **Koshi regions** . It is performed by **a man** and **a woman** ; the man is going far away to work. The **dance reflects poverty and sorrow** .
- **Dollu Kunitha** is a **traditional dance** form in **Karnataka** .**Dollu Kunithâ** is **high on energy** and is **performed all over the state during major festivals** and **celebrations** .
- **Dhalo is** a popular **ritual folk dance from Goa** , India. The dance is **performed by women** and **serves as a prayer** of **protection** for their **households** . The songs to which the dance is performed are usually **sung in the Konkani language or Marathi** .

---

77. Answer: b

Explanation:

The correct answer is two.

⭐ Key Points

- There are **seven countries** that **share their borders** with **our country** .
- In the **northwest of India** ,**Afghanistan and Pakistan** lie **. China, Nepal** , and **Bhutan** lie in the **north of our country** .
- **Myanmar** and **Bangladesh** surround **India in the east** .
- **Maldives** lies in the **southwest of India** and **Sri Lanka lies** in the **southeast of India** .
- **The two island** countries are the **southern neighbors of India** .
  - **Sri Lanka**
  - **Maldives**
- Sri Lanka **shares a sea border** with **India** and the area of this small country is **about 65610 sq km** .
- The area of **Maldives is about 298 sq km** . This is **a very small country.**
- Both **Sri Lanka** and the **Maldives** are **tropical countries** .

⭐ Additional Information

Prepp Download Prepp APP GET IT ON Google Play

- **The official language of Sri Lanka** is **Sinhala** , and **Tamil** and **this country comprises** a**total number of nine states** .
- **Maldives comprises only one state** and is **located to the southwest of our country** . The **official language** of **Maldives is Dhivehi** . This country is **very famous for its coral islands** . This country is **a famous tourist destination** . The **landscapes** found in **the Maldives are composed of lagoons** along with **attractive beaches** .
- **Sri Lanka** is more **diverse Than Maldives** in terms **of landscapes, nature, architecture, flora, and fauna** .

---

78. Answer: b

Explanation:

The correct answer is 1782.

⭐ Key Points

- **Tipu Sultan** , also known as **the Tiger of Mysore** , was the **ruler of the Kingdom of Mysore** based in **South India** .
- He was a **pioneer of rocket artillery** .
- He was born on **1 December 1751** in **Devanahalli** and **died on 4 May 1799** in **Srirangapatna** .
- Remembered as the **first freedom fighter from India** , Tipu Sultan is known for his **bravery and skills** .
- He had **strongly resisted** the **conquest of the British East India Company** in **southern India** and **he was reluctant** to **welcome them** on his **soil** .**Tipu ruled the kingdom of Mysore** , which he inherited from **his father Haidar Al** .
- He become **ruler of Mysore in 1782** .

⭐ Additional Information

- **On the 4th of May 1799** , the **legendary Indian ruler Tipu Sultan** was **killed** ,**fighting the East India Company** Army.
- His **personal possessions** and **rich library were looted** .

Prepp Download Prepp APP GET IT ON Google Play

- His **four swords are on permanent display** in **two renowned Museums** in **London** .

---

79. **Answer: d**

Explanation:

The correct answer is **VK Singh.**

⭐ **Key Points**

- **General Vijay Kumar Singh** ,**PVSM, AVSM, YSM, ADC** is an **Indian politician** and a **former four-star General** in the **Indian Army** .
- He is the current Minister of State in the **Ministry of Road Transport and Highways** and the **Ministry of Civil Aviation** in the **Second Modi ministry.**
- He was **born on 10 May 1951 in Pune** .
- **Courage and Conviction: An Autobiography** is an **autobiographical book** by **Indian General Vijay Kumar Singh** written with **Shiv Kunal Verma** .
- He is a **member of the Lok Sabha** since **2014** from the **Bhartiya Janta Party** .

⭐ **Additional Information**

- **Lieutenant General Yogesh Kumar Joshi** ,**PVSM, UYSM, AVSM, VrC, SM, ADC** is a **retired General Officer** of the **Indian Army** . He was the **General Officer Commanding-in-Chief Northern Command** .
- **General Dalbir Singh Suhag** ,**PVSM, UYSM, AVSM, VSM, ADC** is the **current Indian High Commissioner** to Seychelles and **a former Chief of Army Staff** of the **Indian Army** . He was the **25th Chief of the Army Staff** of the **Indian Army** .
- **General Manoj Mukund Naravane PVSM AVSM SM VSM ADC is** a**retired Indian Army General** who served as the **27th Chief of the Army Staff** , as well as the **temporary Chairman** of the **Chiefs of Staff Committee from 15 December 2021** until his **superannuation on 30 April 2022** .

---

80. **Answer: a**

Prepp Download Prepp APP GET IT ON Google Play

Explanation:

The correct answer is Ambubachi Festival.

⭐ Key Points

- **The Ambubachi Mela** is an **annual Hindu mela** .
- It is **held** at **Kamakhya Temple** in **Guwahati, Assam** .
- This **yearly Mela** is celebrated **during the monsoon season** that happens to **fall during the Assamese month Ahaar** , around **the middle of June** when the **sun transit to the zodiac of Mithuna** , when the **Brahmaputra river is in spate** .
- **Ambubachi** means **spoken with water** and it also **implies that the rains expected during this month** make the **earth fertile and ready for procreation** .
- **Daily worship** is **suspended during this period** . All agricultural work like **digging, ploughing, sowing, and transplanting crops is forbidden** .

⭐ Additional Information

- **Mando** is a **beautiful dance performance** . The theme is usually **one of love** – a **bitter** and **sweet passion** that is slow and **deliberate in movement** and well **expressed through words** and **graceful movements of the dance** .
- **Majuli festival** is **celebrated** in the **northeast side of the country** , in the state of **Assam** . The place to **celebrate the festival** is the **bank of River Luit** , which happens to have the **biggest river island in the world** .
- **Sunburn** is a commercial **electronic dance music festival** held in **India** . From **2007 to 2015** , it took **place in Vagator ,Goa** , India every year, but in **2016 it was shifted to Pune ,Maharashtra** .

---

81. **Answer: c**

Explanation:

The correct answer is Karnataka.

⭐ Key Points

Prepp Download Prepp APP GET IT ON Google Play

- Bi-cameral legislature:-
  - A bi-cameral legislature is a legislative body with two houses.
  - India is one such example where there are two houses both at union and also at 6 of its 28 states.
  - In a bicameral legislature, the function to administer and implement the laws is shared between the two houses.
  - At the central level, the Indian Parliament has two houses:
    - Lok Sabha (Lower House)
    - Rajya Sabha (Upper House)
  - At the state level, six of the 28 state legislatures have two houses:
    - Legislative Assembly (Vidhan Sabha)
    - Legislative Council (Vidhan Parishad)
  - The names of the *six states having bicameral legislature* are:
    - Andhra Pradesh
    - Bihar
    - Karnataka
    - Maharashtra
    - Telangana
    - Uttar Pradesh

⭐ **Additional Information**

- **Unicameral:-**
  - Unicameral system of Government, the state has only one house known as the Legislative Assembly (Vidhan Sabha).
  - Article 170 - The Legislative Assembly
  - The members of the Legislative Council are directly elected by the people.
  - The maximum strength of the Legislative Assembly is fixed at 500 and the minimum strength is 60.
  - The Governor can nominate one member from the Anglo-Indian community.
  - Like Lok Sabha, the Legislative Assembly is not a permanent body and is subject to dissolution .
  - The tenure of a member of the Legislative Assembly is 5 years.
  - Presiding Officers - The Speaker/ Deputy Speaker (Article 178)
  - There are 24 states that have a Unicameral legislature.

Prepp Download Prepp APP GET IT ON Google Play

- The Unicameral states are Arunachal Pradesh, Assam, Chhattisgarh, Delhi, Goa, Gujarat, Haryana, Himachal Pradesh, Jharkhand, Kerala, Madhya Pradesh, Manipur, Meghalaya, Mizoram, Nagaland, Odisha, Puducherry, Punjab, Rajasthan, Sikkim, Tamil Nadu, Tripura, Uttarakhand, West Bengal

---

82. Answer: d

Explanation:

The correct answer is Madhya Pradesh.

⭐ Key Points

- **The government of Madhya Pradesh** (MP) has **announced** the **implementation** of the scheme **"Mukhyamantri Ration Apke Dwar Yojana",**
- Which **will start** in **November 2021** .
- **Under this scheme** , the **ration will be provided at the doorstep of the villagers** where there are **no Fair Price Shops (FPS**).
- The **days of each month** will be **fixed by the District Collector** for **distribution in the village** .
- On average **, 220 to 440 quintals of food items** will be **distributed** by a **vehicle for 22 to 25 days** (excluding holidays) **in a month** .
- An **estimated 472 vehicles will be used** for food transportation.
- The annual **expenditure of Rs.24 thousand per month** on **one metric ton vehicle** and **Rs.31 thousand per month** on a **2 metric ton vehicle** is estimated at **Rs.14 crore 7 lahks** .

⭐ Additional Information

- There will be all **arrangements** for keeping an **electronic weighing fork** ,**mic** ,**speaker** ,**POS machine** ,**seating,** and **keeping food grains safe** for **weighing** the **material in the vehicle** .
- Under the **Public Distribution System** , there is **a provision to operate a fair-price shop** at the **Gram Panchayat level** .
- **Divyang** ,**old,** and **physically challenged people** face **difficulty** in getting **ration material from the shop** and **poor families** also suffer the **loss of wages** .

Prepp Download Prepp APP GET IT ON Google Play

Keeping **these facts in view** , this decision has been **taken by the Council of Ministers** .

- The scheme will **save the wages and labor of the beneficiary,** supply ration **material to** the **eligible families** in the **village of residence, and distribution** of **ration material on time** .

---

83. Answer: d

Explanation:

The correct answer is Humidity.

⭐ Key Points

- **Humidity** is the **amount of water vapor in the air** . If there is a **lot of water vapor** in **the air** , the **humidity will be high** . The **higher the humidity** , the **wetter it feels outside** .
- When the **air has a high moisture content** , as is the **case in humid weather** , this **sweat cannot evaporate** , leaving our bodies **feeling hot and sticky** . To cool off, our bodies must **work even harder** . This results in **excessive sweating** ,**increased rate** and **depth of blood circulation** , and **increased respiration** .
- **High humidity levels** are **more likely in warm air** because it can **hold more water** at **higher temperatures** .
- Most people find that a relative humidity between **30 to 60 percent** is the **most comfortable** , with **indoor humidity** ideally between **30 to 50 percent** .
- We can **use Use exhaust fans** in **bathrooms and kitchens** to remove **moisture from the outside** .
- **A hygrometer** is **an instrument used** in **meteorological science** to measure the **humidity or amount** of **water vapor in the air** .

⭐ Additional Information

- **Opacity** is defined as **the quality of not letting light pass through** , or hard to understand. An example of **something with opacity** is a **darkened window** .
- **Abrasion** is **a process of erosion** that occurs when the **material being transported** wears away at **a surface over time** .

Prepp Download Prepp APP GET IT ON Google Play

- **In meteorology** ,**precipitation** is any product of the **condensation** of **atmospheric water vapor** that falls under **gravitational pull from clouds** .

---

84. **Answer: a**

Explanation:

The correct answer is **Article 40**.

⭐ **Key Points**

- **Article 40** of the **Constitution** which **enshrines** one of the **Directive Principles of State Policy lays down** that the **State shall take steps to organize village panchayats** and **endow them with such powers and authority as may be necessary to enable them** to **function** as **units of self-government** .
- **Balwant Rai Mehta** was a **parliamentarian** when **the committee was established** . He **is credited** for **pioneering the concept of the Panchayati Raj** in **India** and is **also known** as the **Father of Panchayati Raj in India** .
- **Panchayati Raj was inaugurated** by the then **Prime Minister Pandit Jawaharlal Nehru** on **2 October 1959 at** Nagour **in Rajasthan** .

⭐ **Additional Information**

- **Article 48** of the **Constitution of India** is **one of the Directive Principles** which directs **the state to make efforts for banning animal slaughtering of cows and calves and other milch and draught cattle** . It further states to organize agriculture and animal husbandry on modern and scientific lines.
- **The State shall endeavor to secure** , by suitable **legislation or economic organization** or in **any other way** , to **all workers** ,**industrial** or **otherwise** ,**work** , a **living wage** ,**conditions** of **work** ensuring a **decent standard** of **life,** and **full enjoyment of leisure and social** and **cultural opportunities** .
- **Article 39A** of the Constitution mandates **the State to secure that the operation of the legal system promotes justice on a basis of equal opportunity,** and ensures that the **same is not denied** to **any citizen** by **reason of economic or other disabilities** .

Prepp Download Prepp APP GET IT ON Google Play

85. **Answer: c**

Explanation:

The correct answer is 1951.

⭐ Key Points

- **Census** was **conducted non-synchronously** between **1865 and 1872** in different **parts of the country** .
- This effort **culminating in 1872** has been **popularly** labeled as the **first Census of India** .
- In **1872 AD** , the **first Census was done in India under the rule of Lord Mayo** .
- The **First Official Census** in **India** was done in **1881 AD** under **Lord Rippon** .
- It was **called** the **First synchronized census** .
- **Since 1901** , it has been **taking place every decade** .

⭐ Additional Information

- **Census 2011** , is the **15th census and the 7th** after **independence** .
- The **slogan of Census 2011** is **"Our Census, Our Future".**
- **India** was the **first country to** adopt **family planning in** the **world** .

Prepp Your Personal Exams Guide

86. **Answer: a**

Explanation:

The correct answer is 168 to 212.

⭐ Key Points

- **Article 168** : Constitution of **Legislatures in States.**
- For **every State, there** shall **be a Legislature** which shall **consist of the Governor** .
  - In the **States of Andhra Pradesh** ,**Telangana** ,**Uttar Pradesh, Bihar, Maharashtra, Karnataka, and Jammu and Kashmir** ,**two Houses** ;

Prepp Download Prepp APP GET IT ON Google Play

- In other States ,one House .
- Where there are **two Houses of the Legislature** of a State, **one shall be known as the Legislative Council** and the **other as the Legislative Assembly** , and **where there is only one House** , it shall **be known as the Legislative Assembly.**
- According to **article 212, No officer or member of the Legislature of a State** in whom **powers are vested by or under this Constitution** for **regulating procedure** or **the conduct of business** , or for **maintaining order** , in **the Legislature shall be subject to the jurisdiction** of **any court** in respect of the **exercise by him** of those powers **CHAPTER IV LEGISLATIVE POWER OF THE GOVERNOR** .

⭐ Additional Information

- **According to article 198,** If the **Legislative Assembly accepts** any of **the recommendations of the Legislative Council** , the **Money Bill shall be deemed** to have **been passed by both Houses** with the **amendments recommended** by **the Legislative Council** and **accepted by the Legislative Assembly** .
- **Article 220** Restriction on **practice after being a permanent Judge** .**-No person who** , after the **commencement of this Constitution** , has held office as **a permanent Judge of a High Court** shall plead or **act in any court** or before any **authority in India except** the **Supreme Court** and the **other High Courts** .
- **Article 112** deals with the **Annual financial statement** . It says that **the President shall in respect of every financial year** cause to be laid before both Houses of Parliament a statement of the **estimated receipts** and **expenditure** of the **Government of India** for that year, in this **Part referred to as the annual financial statement** .
- **Article 175** is the **Right of the governor** to **address** and **send messages to the Home or House** .
- **Article 132** is **An appeal** shall lie to **the Supreme Court** from **any judgment ,decree, or final order of a High Court in** a State, whether in **civil ,criminal,** or other proceedings, if the High **Court certifies** that the **case involves** a**substantial question** of **law as to the interpretation of this Constitution** .
- Article **196** is **Provisions as to introduction and passing of Bills** .

---

87. **Answer: b**

Prepp Download Prepp APP GET IT ON Google Play

Explanation:

The correct answer is Sanskrit.

⭐ Key Points

- **Baṇabhatta** was a **7th-century Sanskrit prose** writer and **poet of India** .
- He was the **Asthana Kavi** in the **court of King Harsha Vardhana** , who **reigned c. 606–647 CE** in **north India** first from **Sthanvishvara** , and **later Kannauj** .
- **The Harshacharita** is **the biography of the Indian emperor Harsha by Banabhatta** , also **known as Bana** .
- He was a **Sanskrit writer from seventh-century CE India** .
- He was the **Asthana Kavi, meaning Court Poet, of Harsha** .

⭐ Key Points

- **Pali is a Middle Indo-Aryan liturgical language** native to the **Indian subcontinent** . It is **widely studied** because it is the **language of the Buddhist Pāli Canon** or **Tipiṭaka** as well as the **sacred language of Theravada Buddhism** .
- **The Prakrits** are a **group of vernacular Middle Indo-Aryan languages** that were **used in the Indian subcontinent** from around the **3rd century BCE to the 8th century CE.**

Prepp Your Personal Exams Guide

---

88. Answer: c

Explanation:

The correct answer is Both I and II are correct.

⭐ Key Points

- **Composting** is the **natural process** of **recycling organic matter,** such as **leaves and food scraps** , into a **valuable fertilizer** that can **enrich soil** and **plants** .
- **Compost** is **a mixture of ingredients** used to **fertilize and improve the soil** .
- It is **commonly prepared** by **decomposing plant** and **food waste** and **recycling organic materials** .

Prepp Download Prepp APP GET IT ON Google Play

- **The resulting mixture** is **rich in plant nutrients** and **beneficial organisms ,such as worms and fungal mycelium** .
- **Composting** is a **process that involves the biological decomposition** of **organic matter, under controlled conditions ,into soil conditioner** .

⭐ Additional Information

- There are **four primary compost** types:
  - **compost,**
  - **farmyard manure,**
  - **green manure,**
  - **vermicompost** .
- The point of **compost** is **to nourish your soil** to **provide a healthy habitat** in which **your grass, plants, and trees can thrive** .

---

89. **Answer: d**

Explanation:

The correct answer is **ghatam.**

⭐ Key Points

- **Thetakudi Harihara Vinayakram** , also known as **Vikku Vinayakram** , is an **Indian percussionist** .
- He is **also known** as the **God of ghatam** .
- He plays **Carnatic music** with the **ghatam** , an **earthen pot** , and is **credited with popularising the ghatam** .
- **Ghatam is a large ,narrow-mouthed earthenware water pot** used as a **percussion instrument in India** . Unlike other **Indian percussion instruments** , such as the **tabla and mridangam** , the **ghatam does not have a membrane** over **its mouth** .

⭐ Additional Information

Prepp Download Prepp APP GET IT ON Google Play

- **The dholak** is a **two-headed hand drum** ,**a folk percussion instrument** . The instrument is about **45 cm in length and 27 cm** in breadth and is **widely** used in **qawwali** ,**kirtan** ,**lavani** ,**and bhangra** . The **drum has two different-sized drumheads** .
- The **sarod** is a **stringed instrument** , used mainly **in Hindustani music** on the **Indian subcontinent** . Along with the **sitar** , it is among the **most popular** and **prominent instruments** .
- **A tabla** is a **pair of twin-hand** drums from the **Indian subcontinent** . Since the **18th century** , it has been the **principal percussion instrument** in **Hindustani classical music** .

---

90. **Answer: a**

Explanation:

The correct answer is Son.

⭐ Key Points

- **The Indus** is a **transboundary river** of **Asia** and a **trans-Himalayan river** of **South and Central Asia** .
- The **3,180 km** river **rises in Western Tibet** , flows **northwest through** the **disputed region of Kashmir, and bends** .
- The **origin of Indus river** is **Tibetan Plateau** ,**Senge Zangbu** ,**Gar River** .
- The **river touches Karachi, Peshawar, Gilgit, Attock, Thatta, Jamshoro, Rawalpindi, and Kot Mithan** .
- **Son** is not a **tributary of the Indus in India** .

⭐ Additional Information

- **The Kabul River** , the **classical Cophen** , is **a 700-kilometer-long river** that emerges in **the Sanglakh Range** of the **Hindu Kush mountains** in the **northeastern part of Maidan Wardak Province, Afghanistan** . It is **separated** from the **watershed** of the **Helmand River** by the **Unai Pass** .
- **The Gilgit River** is **a tributary** of the **Indus River** and **flows through the Gupis-Yasin** ,**Ghizer,** and **Gilgit districts** of **Gilgit-Baltistan** .

Prepp Download Prepp APP GET IT ON Google Play

- The **Shyok River is atributary** of the **Indus River** that **flows** through **northern Ladakh** and **enters Gilgit–Baltistan** , spanning some **550 km** .**The Shyok River originates** at the **Rimo Glacier** , one of the **tongues of the Siachen Glacier** .

---

91. **Answer: a**

Explanation:

The correct answer is Australia.

⭐ Key Points

- **The 2022 ICC Women's Cricket World Cup** was the **twelfth edition** of **the Women's Cricket World Cup** .
- It was held in **New Zealand in March and April 2022** .
- It was **originally scheduled for 6 February to 7 March 2021** but was **postponed** by one year due **to the COVID-19 pandemic** .
- It is organized **from 4 Mar 2022 – 3 Apr 2022** .
- **New Zealand qualified** automatically as **hosts** .
- **Australia** was the **first team** to **qualify** for the **semi-finals** after they **won their first five matches** of the **tournament** .

⭐ Additional Information

- **Australia's Alyssa Healy scored 170** runs in the match, the **highest individual score** made by **any cricketer** , male or female, in the **World Cup Final** .
- **Alyssa Healy** was the **leading run-scorer in the competition** ,**with 509** , and was **named the Player of the Tournament** .
- In the **final of the tournament** ,**Australia beat England by 71 runs to win their seventh World Cup** .
- **South Africa** became the **second team** to reach the **semi-finals** , winning four out of their **first six group matches,** and **gaining** a point for a **no-result against** the **West Indies** .

Prepp Download Prepp APP GET IT ON Google Play

92. **Answer: c**

Explanation:

The correct answer is Shree Narayana Guru.

⭐ Key Points

- **Narayana Guru** , IPA, was a **philosopher** ,**spiritual leader** , and **social reformer in India** .
- He led a reform movement against injustice in the caste-ridden society of **Kerala** in order to **promote spiritual enlightenment** and **social equality** .
- He was **born on 20 August 1856** ,**Chempazhanthy** in **Thiruvananthapuram** , and **died on 20 September 1928** , in **Sivagiri, Kerala** .
- He coined the slogan " **One Caste, One Religion, One God for All"** to combat caste injustice (**Oru Jathi, Oru Matham, Oru Daivam, Manushyanu**).
- **In 1888** , he constructed a **temple in Aruvippuram devoted** to **Lord Shiva** ,**defying the caste-based norms of the time** .

⭐ Additional Information

- **Mohandas Karamchand Gandhi** was an **Indian lawyer** ,**anti-colonial nationalist** , and **political ethicist** who **employed nonviolent resistance** to lead the **successful campaign** for **India's independence** from **British rule** and to l **ater inspire movements** for **civil rights and freedom across the world** .
- **Jyotirao Govindrao Phule** , also known as **Mahatma Jyotiba Phule** was an **Indian social activist** ,**thinker** ,**anti-caste social reformer** , and **writer from Maharashtra** .
- **Rajendra Prasad** was an **Indian politician** ,**lawyer** ,**Indian independence activist** ,**journalist** & **scholar who served as the first president** of the **Republic of India from 1950 to 1962** .

---

93. **Answer: b**

Prepp Download Prepp APP GET IT ON Google Play

Explanation:

The correct answer is Kanyakumari.

Key Points

- **Jhansi** is the **junction of the North-South** and **East-West Corridors** and **four stretches** are **shared between the Golden Quadrilateral** and the **NS-EW Corridors** .
- The **NS-EW Corridor** passes from **17 states** and **Delhi** along with other **state capitals** such as **Srinagar** ,**Hyderabad** ,**Bangalore** ,**Lucknow** , and **Dispur** .
- **The North-South** and **East-West Corridor** is the **largest ongoing highway project** in **India** .
- It is the **second phase of the National Highways Development Project** consisting of building **four/six-lane expressways** connecting **Srinagar (North), Kanyakumari (South), Porbandar (West), and Silchar (East).**

Additional Information

- The **National Highways Authority** of India initiated the **National Highway Development Program** in **1998** to ease **chronic capacity constraints** by **upgrading key arteries** of the **National Highways network** .
- **The project** , which **this validation is reviewing** , was **the third loan financed** by the **Asian Development Bank (ADB)** for the **multiyear lending program** .
- The program **upgraded** into **four lanes** that are **corridors connecting the major metropolitan cities** of **Delhi, Mumbai, Chennai,** and **Kolkata** (known as the **golden quadrilateral**).
- The **North-South corridor** connects **Srinagar to Kanyakumari (4,000 km),** and the **East-West corridor connects Silchar to Porbandar (3,300 km).**
- The **North-South corridor** is a **4,000 kilometers corridor** that runs through **NH 44 from Srinagar-Udhampur-Jammu–Jalandhar–Delhi–Agra–Gwalior–Jhansi–Narsinghpur-Lakhnadon-Nagpur-Hyderabad-Bengaluru-Salem-Madurai to Kanyakumari** .
- **East-West Corridor** includes **3,300 kilometers** corridor **via NH 27** from **Porbandar-Rajkot-Samakhiali-Radhanpur-Kota-Jhansi–Kanpur-Lucknow-**

Prepp Download Prepp APP GET IT ON Google Play

Ayodhya-Gorakhpur-Muzaffarpur-Darbhanga-Supaul-Purnia-Kishanganj-Galgalia-Bijni-Guwahati-Nagaon-Dabaka to Silchar.

---

94. **Answer: c**

Explanation:

The correct answer is **Qutubuddin Aybak, Shamsuddin Illtutmish, Raziyaa .**

⭐ **Key Points**

Qutb ud-Din Aibak (1206 -1210)

- Qutb ud-Din Aibak, was a general of the Ghurid king Muhammad Ghori.
- He was in charge of the Ghurid territories in northern India, and after Muhammad Ghori's death, he became the ruler of an independent kingdom.
- Born to a Turkish family in Central Asia.
- Started construction of the **Quwwat-ul-Islam mosque** in Delhi. This is one of the first Islamic monuments in northern India.
- He began the construction of **Qutb Minar in Delhi.**
- Aibak was also known as Lakh Bash (Giver of Lakhs) for his generosity. However, he was also responsible for the destruction and desecration of many Hindu temples.
- He was succeeded by Aram Shah.

Shams ud-Din Iltutmish (1211- 1236)

- Shams ud-Din Iltutmish was the **third** of the Mamluk kings who ruled the former Ghurid territories in northern India.
- Aram Shah was a weak ruler. It is not clear whether he was a son of Aibak or not. He was conspired against by a group of nobles who invited Shamsuddin Iltutmish to be the ruler.
- He was the first Muslim sovereign to rule Delhi.
- Iltutmish was the greatest of the slave rulers of Delhi. He shifted his capital from **Lahore to Delhi.**

Prepp Download Prepp APP GET IT ON Google Play

- He introduced the two coins of the Sultanate, the silver **tanka** and the copper **jital** .

Raziya (1236-1240)

- Raziya (Radiya in Arabic) was the first and only female ruler of the Mamluk Sultanate of Delhi, Her reign was extraordinary not only because of her gender but also because her father chose her.
- She was married to Malik **Ikhtiar-ud-din Altunia** , the **governor of Bathinda.**
- She was reportedly killed by her brother's forces.
- Her brother Muizuddin Bahram Shah succeeded her.

⭐ Additional Information

Other rulers of the Slave dynasty

Ruler	Reign
Qutb ud-Din Aibak	(1206-1210 AD)
Aram Shah	(1210-1211 AD)
Iltutmish	(1211-1236 AD)
Rukn-ud-din Feroze	(1236 AD)
Razia al-Din	(1236-1240 AD)
Muiz-ud-din Bahram	(1240-1242 AD)
Ala-ud-din Masud	(1242-1246 AD)
Nasiruddin Mahmud	(1246-1266 AD)
Ghiyas-ud-din Balban	(1266-1286 AD)
Muiz-ud-din Muhammad Qaiqabad	(1286-1290 AD)

Prepp Your Personal Exams Guide

---

95. **Answer: d**

Prepp Download Prepp APP GET IT ON Google Play

Explanation:

The correct answer is Golgi apparatus.

⭐ Key Points

- **The Golgi apparatus** , also known as the **Golgi complex** ,**Golgi body** , or **simply the Golgi** , is an **organelle found** in most **eukaryotic cells** .
- Part of the **endomembrane system** in the **cytoplasm** , it packages **proteins** into **membrane-bound vesicles** inside the **cell before the vesicles** are sent to **their destination** .
- **Functions** of **Golgi apparatus** :
  - **Material synthesized** near **ER is packaged** and **dispatched** to **various targets inside** and **outside** the **cell through Golgi apparatus** .
  - Its function is the **storage** ,**modification** , and **packaging of products** .
  - **Complex sugars** are made **from simple sugars** .
  - **Formation of lysosomes** .

⭐ Additional Information

- The **endoplasmic reticulum** is, in essence, the **transportation system** of the **eukaryotic** cell, and has **many other important functions** such as **protein folding** .
- **Lysosomes** are **membrane-enclosed organelles** that contain an **array of enzymes capable** of breaking **down all types of biological polymers** — **proteins** ,**nucleic acids** ,**carbohydrates** ,**and lipids** .
- **A vacuole** is a **membrane-bound organelle** that is **present** in **plant and fungal cells** and **some protist** ,**animal** , and **bacterial cells.**

---

96. **Answer: b**

Explanation:

The correct answer is Ajmer.

Prepp Download Prepp APP GET IT ON Google Play

⭐ Key Points

- **Ajmer** is a **city in the northern Indian** state of **Rajasthan** .
- **South** of the **city's artificial Ana Sagar Lake** is **Ajmer Sharif Dargah** , the **domed shrine** of the **Muslim Sufi saint Garib Nawaz** .
- Nearby, **a 16th-century palace** built by the **Mughal emperor Akbar** now houses the **Ajmer Government Museum** , displaying armor and **stone sculptures** .
- **A museum** at the **Indo-Saracenic–style Mayo College exhibits art** and **taxidermied birds** .
- Also, Pushkar lake is situated in Ajmer.

⭐ Additional Information

- **Jaipur** is the **capital** of **India's Rajasthan state** . It evokes the **royal family** that once ruled the region and that, **in 1727** ,**founded** what is now called the **Old City, or "Pink City"** for its **trademark building color** .
- **Bikaner** is a city in the **north Indian state of Rajasthan** , east of the **border with Pakistan** . It's **surrounded** by the **Thar Desert** . The city is known for the **16th-century Junagarh Fort** .
- **Alwar** is a city in the **northern Indian state of Rajasthan** .**Alwar City Palace** , from **1793** , blends **architectural styles** and has **marble pavilions** on **lotus-shaped bases** in its courtyard, plus a museum with rare manuscripts.

Prepp Your Personal Exams Guide

97. **Answer: c**

Explanation:

The correct answer is Khashaba Jadhav.

⭐ Key Points

- **Khashaba Dadasaheb Jadhav** was an **Indian athlete** .
- He is **best known** as a **wrestler** who **won a bronze medal** at the **1952 Summer Olympics in Helsinki** .
- He was the **first athlete** from **independent India** to win an individual **medal in the Olympics** .

Prepp Download Prepp APP GET IT ON Google Play

- He was **born on 15 January 1926** in **Satara** and **died on 4 August 1984 in Karad** .

⭐ Additional Information

- **Colonel Rajyavardhan Singh Rathore** , AVSM, is an **Indian politician** ,**Olympic medallist** ,**former shooting athlete,** and **retired Indian Army officer** . **Rathore** is a **Member of Parliament** in the **17th Lok Sabha** from the **Jaipur Rural seat** .
- **Pilavullakandi Thekkeraparambil Usha** born 27 June 1964) is a **retired Indian track** and **field athlete** . She was **born in Kuttali** , Kozhikode, Kerala. She has been associated with **Indian athletics since 1979** . She has **won 4 Asian gold medals** and **7 Silver medals** . She is often called the **"Queen of Indian track and field".**
- **Abhinav Apjit Bindra** is an **Indian Olympic gold medallist** , retired **sports shooter** , and **businessman** . He is the **first and one of only 2 Indians** to **win an Individual Olympic Gold Medal** .

---

98. **Answer: d**

Explanation:

The correct answer is Shah Rukh Khan.

⭐ Key Points

- **Coca-Cola** has signed **Bollywood actor Shah Rukh Khan** as the **brand ambassador** for **Thums Up** .
- Shah Rukh Khan was associated with a **rival cola brand** ,**Pepsi** , for a long period of time and this is his first big endorsement after the controversy involving his son Aryan Khan in a drug case last year.
- **Coca-Cola** , or **Coke** , is a **carbonated soft drink** manufactured by the **Coca-Cola Company** . Originally **marketed** as a **temperance drink** and intended as **a patent medicine** .
- **Shah Rukh Khan** , is an **Indian actor, film producer** , and **television personality** who works in **Hindi films** .

⭐ Additional Information

Prepp Download Prepp APP GET IT ON Google Play

- **Mahendra Singh Dhoni** is an **Indian professional cricketer** who was **captain** of the **Indian national cricket team** . He has been **roped** in to be the **brand ambassador** and **shareholder** in **Garuda Aerospace** .
- **Ranveer Singh Bhavnani** is an **Indian actor** who works in **Hindi films** . The recipient of **several awards** , including four **Filmfare Awards** .**Sleepyhead** has announced actor **Ranveer Singh** as their first **brand ambassador** .
- **Rajiv Hari Om Bhatia** , known professionally as **Akshay Kumar** , is an **Indian-born naturalized Canadian actor** and **film producer** who works in **Hindi cinema** . Some of the **30 brands endorsed** by **Akshay Kumar** are **Fau-G** ,**GOQii** ,**Honda** ,**Nirma** ,**Policy Bazaar** , Livguard Energy **, Harpic** ,**Suthol** ,**Dollar** ,**Tata Motors** ,**PC Jewelers** ,**Revital** H, **Lever Ayush** , and **Cardekho** among other.

---

99. **Answer: b**

Explanation:

The correct answer is Kathak.

⭐ Key Points

- **Pandit Birju Maharaj** was an **Indian dancer** ,**composer** ,**singer,** and **exponent of the Lucknow "Kalka-Bindadin" Gharana** of **Kathak dance** in **India** .
- He was **a descendant of the Maharaj family** of **Kathak dancers** , which includes **his two uncles** ,**Shambhu Maharaj** and **Lachhu Maharaj** , and **his father** and **guru** ,**Acchan Maharaj** .
- He was **born on 4 February 1938** in **Handia** and **died on 17 January 2022 in Delhi** .
- He was awarded Padma Vibhushan and **Filmfare Award for Best Choreography** and **more** .
- **Kathak** is one **of the eight major forms of Indian classical dance** . It is the **classical dance form of Uttar Pradesh** . The **origin of Kathak** is traditionally attributed to the traveling bards of ancient northern India known as **Kathakars or storytellers** .

⭐ Additional Information

Prepp Download Prepp APP GET IT ON Google Play

- **Odissi also referred** to as **Orissa in old literature** , is a major **ancient Indian classical dance** that **originated in the Hindu temples** of **Odisha** – an **eastern coastal state of India** .
- **Bharatanatyam** is the **oldest classical dance tradition in India** . Bharatanatyam is the **state dance** form of **Tamil Nadu** .**Bharatanatyam** contains **different types of banis** .**Bani, or 'tradition** ', is **a term used** to **describe** the **dance technique** and **style specific** to **a guru or school** .
- **The Manipuri Dance** also **referred** to as **the Manipuri Raas Leela** , is **one of the eight major Indian classical dance forms** , originating from the **state of Manipur** .

---

100. Answer: b

Explanation:

The correct answer is Hydrogen.

⭐ Key Points

- **Chemical symbols** are the **abbreviations** used in **chemistry for chemical elements** ,**functional groups,** and **chemical compounds** .
- **Element symbols** for **chemical elements** normally consist of **one or two letters** from the **Latin alphabet** and are written with the **first letter capitalised** .
- **A chemical symbol** is a **one- or two-letter** designation of **an element** .
- **A chemical symbol** is a **one- or two-letter designation** of **an element** .
- Some examples of **chemical symbols** are **O for oxygen** ,**Zn for zinc** ,**H for hydrogen,** and **Fe for iron** .
- **The first letter** of **a symbol** is **always capitalized** . If the **symbol contains two letters** ,**the second letter** is **lowercase** .

⭐ Additional Information

- **Helium** is donated by **He** .
- **Holmium** is donated by **Ho** .
- **Mercury** is donated by **Hg** .

Prepp Download Prepp APP GET IT ON Google Play