Prepp
Your Personal Exams Guide

Combined Graduate Level Examination 2020 Tier-I

Roll Number	
Candidate Name	
Venue Name	
Exam Date	17/08/2021
Exam Time	12:00 PM - 1:00 PM
Subject	Combined Graduate Level Examination 2020 Tier 1

Section : **General Intelligence and Reasoning**

Q.1 Four letter-clusters have been given, out of which three are alike in some manner and one is different. Select the letter-cluster that is different.

Ans
✔ 1. SHLO
✘ 2. JQTG
✘ 3. KPSH
✘ 4. DWZA

Question ID : **81616113618**
Status : **Marked For Review**
Chosen Option : **1**

Prepp
Your Personal Exam Guide

Prepp
Your Personal Exams Guide

Q.2

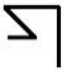

Select the option figure in which the given figure is embedded (rotation is NOT allowed).

Ans

✔ 1.

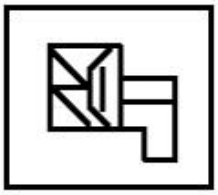

✘ 2.

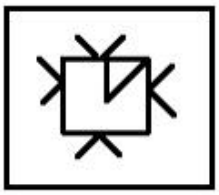

✘ 3.

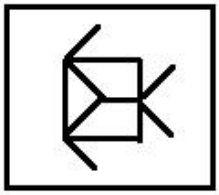

✘ 4.

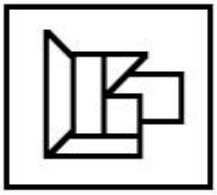

Question ID : **81616113132**
Status : **Answered**
Chosen Option : **1**

Q.3 **In a certain code language 'PAYMENT' is coded as '6101814111520 ' and 'JUSTIFY' is coded as '11141519151620'. How will 'COMPARE' be coded in that language?**

Ans

✔ 1. 681013101113

✘ 2. 601811031131

✘ 3. 613101113801

✘ 4. 680113111103

Question ID : **81616112714**
Status : **Not Answered**
Chosen Option : **--**

Prepp
Your Personal Exams Guide

Q.4 **Select the combination of letters that when sequentially placed in the blanks of the given series will complete the series.**

pq_dh_qmd_p_m_h_q_dh

Ans
✔ 1. m, p, h, q, d, p, m
✘ 2. m, p, q, h, d, p, m
✘ 3. d, m, m, p, p, h, q
✘ 4. d, h, m, m, p, p, q

Question ID : **81616113119**
Status : **Answered**
Chosen Option : **1**

Q.5 **Select the correct combination of mathematical signs that can sequentially replace the * signs and balance the equation.**

18 * 12 * 4 * 5 * 6 * 53

Ans
✘ 1. ×, ÷, −, +, =
✔ 2. ×, ÷, +, −, =
✘ 3. ×, ÷, =, +, −
✘ 4. ×, ÷, +, =,−

Question ID : **81616112723**
Status : **Answered**
Chosen Option : **2**

Q.6 **Study the given pattern carefully and select the number that can replace the question mark (?) in it.**

3 11 2
5 11 7
13 ? 18

Ans
✔ 1. 29
✘ 2. 27
✘ 3. 33
✘ 4. 31

Question ID : **81616113428**
Status : **Not Answered**
Chosen Option : **--**

Q.7 **Three of the following four number pairs are alike in a certain way and one is different. Pick the odd one out.**

Ans
✘ 1. 78 : 127
✘ 2. 61 : 97
✔ 3. 56 : 136
✘ 4. 25 : 89

Question ID : **81616112720**
Status : **Not Answered**
Chosen Option : **--**

Prepp
Your Personal Exams Guide

Q.8 **Select the option that is related to the third word in the same way as the second word is related to the first word.**

Dermatologist : Skin : Neonatologist : ?

Ans
✗ 1. Immunity
✓ 2. Infants
✗ 3. Hormones
✗ 4. Liver

Question ID : **81616113620**
Status : **Answered**
Chosen Option : **2**

Q.9 **Pointing to a player in a stadium, Sanjana said, "He is my paternal grandmother's only son's only son-in-law's son". How is that player's father related to Sanjana?**

Ans
✗ 1. Brother
✗ 2. Uncle
✗ 3. Cousin
✓ 4. Husband

Question ID : **81616113120**
Status : **Not Answered**
Chosen Option : **--**

Q.10 **Gautam's present age is equal to 20% of his father's age 15 years ago, and Gaurav's (brother of Gautam) present age is 60% of his father's age 10 years ago. If the sum of Gautam's present age and Gaurav's present age is 31, then find their father's present age.**

Ans
✗ 1. 40 years
✓ 2. 50 years
✗ 3. 55 years
✗ 4. 45 years

Question ID : **81616113128**
Status : **Not Answered**
Chosen Option : **--**

Q.11 **Select the option that is related to the fourth number in the same way as the first number is related to the second number and the fifth number is related to the sixth number.**

12 : 136 : : ? : 188 : : 24 : 568

Ans
✓ 1. 14
✗ 2. 26
✗ 3. 32
✗ 4. 41

Question ID : **81616113426**
Status : **Answered**
Chosen Option : **1**

Prepp
Your Personal Exams Guide

Q.12 **Select the option in which the numbers are related in the same way as are the numbers of the following set.**

(9, 21, 124)

Ans
✗ 1. (5, 16, 220)
✗ 2. (14, 58, 112)
✗ 3. (11, 64, 131)
✓ 4. (17, 37, 220)

Question ID : **81616112722**
Status : **Not Answered**
Chosen Option : **--**

Q.13 **Read the given statements and conclusions carefully. Assuming that the information given in the statements is true, even if it appears to be at variance with commonly known facts, decide which of the given conclusions logically follows from the statements.**

Statements:
All camels are bats.
No bat is a parrot.
Some camels are lions.

Conclusions:
I. Some bats are lions.
II. No parrot is a camel.
III. No parrot is a lion.

Ans
✗ 1. Both conclusions I and III follow
✗ 2. Only conclusion II follows
✗ 3. Only conclusion I follows
✓ 4. Both conclusions I and II follow

Question ID : **81616113424**
Status : **Answered**
Chosen Option : **4**

Q.14 **Select the letter-cluster from among the given options that can replace the question mark (?) in the following series.**

TALT, YAGT, YFGO, DFBO, DKBJ, ?

Ans
✗ 1. BDEP
✓ 2. IKWJ
✗ 3. DPBE
✗ 4. IJKW

Question ID : **81616113111**
Status : **Answered**
Chosen Option : **2**

Prepp
Your Personal Exams Guide

Q.15 **In a certain code language, 'PERMIT' is written as 'GRNIVK'. How will 'CONDUCE' be written in that language?**

Ans
✗ 1. XLMWFXV
✓ 2. VXFWMLX
✗ 3. VFXMWXL
✗ 4. VXFMWLX

Question ID : **81616113420**
Status : **Answered**
Chosen Option : **2**

Q.16

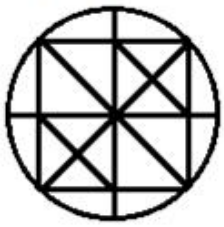

Find the number of triangles in the given figure.

Ans
✗ 1. 26
✓ 2. 28
✗ 3. 24
✗ 4. 30

Question ID : **81616112726**
Status : **Answered**
Chosen Option : **2**

Q.17 **Four words have been given, out of which three are alike in some manner and one is different. Select the word that is different.**

Ans
✗ 1. Joy stick
✗ 2. Keyboard
✓ 3. Projector
✗ 4. Microphone

Question ID : **81616112710**
Status : **Marked For Review**
Chosen Option : **3**

Prepp
Your Personal Exams Guide

Q.18

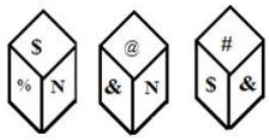

Three different positions of the same dice are shown. Select the symbol that will be on the face opposite to the face having 'N'.

Ans

✔ 1. #

✘ 2. &

✘ 3. %

✘ 4. @

Question ID : **81616112727**
Status : **Answered**
Chosen Option : **1**

Q.19

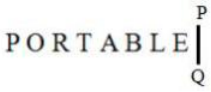

Select the correct mirror image of the given combination when the mirror is placed at 'PQ' as shown.

Ans

✘ 1. 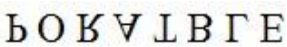

✔ 2. 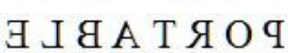

✘ 3. 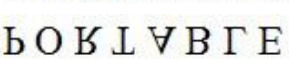

✘ 4.

Question ID : **81616113133**
Status : **Answered**
Chosen Option : **2**

Prepp
Your Personal Exams Guide

Q.20

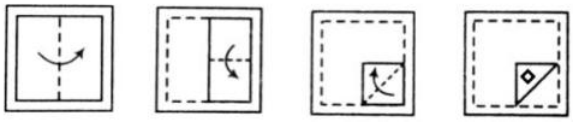

The sequence of folding a piece of paper and the manner in which the folded paper has been cut is shown in the following figures. How would this paper look when unfolded?

Ans

✗ 1.

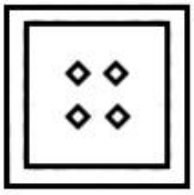

✗ 2.

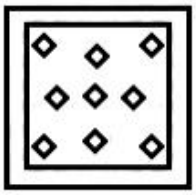

✓ 3.

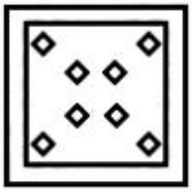

✗ 4.

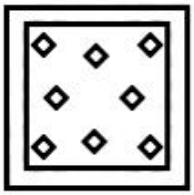

Question ID : **81616113134**
Status : **Answered**
Chosen Option : **3**

Q.21 Select the number from among the given options that can replace the question mark (?) in the following series.

5, 11, 25, 55, 117, 243, ?

Ans

✗ 1. 473

✗ 2. 437

✗ 3. 479

✓ 4. 497

Question ID : **81616113627**
Status : **Answered**
Chosen Option : **4**

Prepp
Your Personal Exams Guide

Q.22 **Select the option in which the words share the same relationship as that shared by the given pair of words.**

Sympathy : Affinity

Ans

✗ 1. Vain : Modest

✓ 2. Tranquil : Serene

✗ 3. Vivid : Dark

✗ 4. Tame : Harsh

Question ID : **81616113116**
Status : **Marked For Review**
Chosen Option : **2**

Q.23 **Select the correct option that indicates the arrangement of the given words in the order in which they appear in an English dictionary.**

1. Ecology
2. Enormous
3. Electric
4. Exterior
5. Ecliptic

Ans

✗ 1. 5, 1, 2, 3, 4

✓ 2. 5, 1, 3, 2, 4

✗ 3. 1, 5, 4, 3, 2

✗ 4. 1, 5, 2, 3, 4

Question ID : **81616113617**
Status : **Answered**
Chosen Option : **2**

Q.24

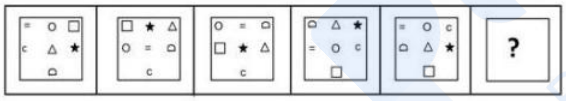

Select the figure from among the given options that can replace the question mark (?) in the following series.

Ans

✗ 1. 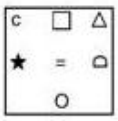

✓ 2. 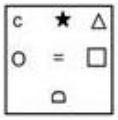

✗ 3. 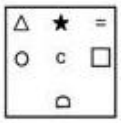

✗ 4. 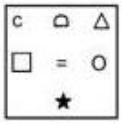

Question ID : **81616113634**
Status : **Not Answered**
Chosen Option : **--**

Prepp
Your Personal Exams Guide

Q.25

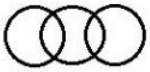

Select the set of classes, the relationship among which is best illustrated by the following Venn diagram.

Ans
✗ 1. Yamuna, Rivers, Kaveri
✓ 2. Girls, Intelligent, Boys
✗ 3. Stationary, Pencil, Stapler
✗ 4. Vegetarian, Woman, Sisters

Question ID : **81616113438**
Status : **Marked For Review**
Chosen Option : **2**

Section : **General Awareness**

Q.1 The river Giri is an important tributary of the _____.

Ans
✗ 1. Cauvery
✓ 2. Yamuna
✗ 3. Godavari
✗ 4. Brahmaputra

Question ID : **81616112741**
Status : **Not Answered**
Chosen Option : **--**

Q.2 Who became India's first badminton world champion in 2019?

Ans
✓ 1. PV Sindhu
✗ 2. Kidambi Srikanth
✗ 3. Jwala Gutta
✗ 4. Saina Nehwal

Question ID : **81616113661**
Status : **Marked For Review**
Chosen Option : **1**

Q.3 The vertebrae are a part of which of the following body systems in humans?

Ans
✗ 1. Kidney
✗ 2. Lungs
✗ 3. Heart
✓ 4. Spinal cord

Question ID : **81616113443**
Status : **Marked For Review**
Chosen Option : **4**

Prepp
Your Personal Exams Guide

Q.4 In November 2020, which country became the first in the world to make access to menstrual products a right?

Ans
✔ 1. Scotland
✘ 2. England
✘ 3. Wales
✘ 4. Ireland

Question ID : **81616113663**
Status : **Not Answered**
Chosen Option : **--**

Q.5 Which of the following popular kitchen ingredients is called the 'sugar eating fungus'?

Ans
✔ 1. Yeast
✘ 2. Ketchup
✘ 3. Vinegar
✘ 4. Baking powder

Question ID : **81616112738**
Status : **Marked For Review**
Chosen Option : **1**

Q.6 Who was the President of the Athletics Federation of India as of January 2021?

Ans
✘ 1. Rajeev Kumar
✔ 2. Adille Sumariwalla
✘ 3. Avinash Sable
✘ 4. Amrish Kumar

Question ID : **81616113460**
Status : **Answered**
Chosen Option : **2**

Q.7 SIMBEX is a military exercise conducted between the defense forces of which of the following nations?

Ans
✘ 1. India and the US
✘ 2. India and Sri Lanka
✘ 3. India and Thailand
✔ 4. India and Singapore

Question ID : **81616113665**
Status : **Marked For Review**
Chosen Option : **4**

Prepp
Your Personal Exams Guide

Q.8 What was the theme for the 3rd Global RE-INVEST Renewable Energy Investors Meet & Expo 2020?

Ans
✗ 1. Solar and Renewable Energy Innovations
✗ 2. Research for Scientific Renewable Energy
✗ 3. Investment for Sustainable Energy Transmission
✓ 4. Innovations for Sustainable Energy Transition

Question ID : **81616113144**
Status : **Not Attempted and Marked For Review**
Chosen Option : **--**

Q.9 Who won the 2020 Academy Award for 'Performance by an Actor in a Supporting Role'?

Ans
✗ 1. Leonardo DiCaprio
✗ 2. Joaquin Phoenix
✗ 3. Tom Hanks
✓ 4. Brad Pitt

Question ID : **81616113657**
Status : **Marked For Review**
Chosen Option : **4**

Q.10 Mughal Emperor Shah Alam appointed the British East India Company as the Diwan of the province of Bengal in the year _____.

Ans
✗ 1. 1917
✓ 2. 1765
✗ 3. 1835
✗ 4. 1623

Question ID : **81616113451**
Status : **Marked For Review**
Chosen Option : **2**

Q.11 Which Article of the Constitution of India deals with the 'Pardoning Power of the Governor'?

Ans
✗ 1. Article 189
✓ 2. Article 161
✗ 3. Article 173
✗ 4. Article 150

Question ID : **81616112750**
Status : **Answered**
Chosen Option : **2**

Prepp
Your Personal Exams Guide

Q.12 Which of the following Indian cities is situated at the banks of Lake Pichola?

Ans
✔ 1. Udaipur
✘ 2. Ahmedabad
✘ 3. Agra
✘ 4. Kurnool

Question ID : **81616113146**
Status : **Answered**
Chosen Option : **1**

Q.13 According to which of the following Articles of the Constitution of India shall a Money Bill NOT be introduced in the Council of States?

Ans
✘ 1. Article 354
✔ 2. Article 109
✘ 3. Article 298
✘ 4. Article 193

Question ID : **81616113155**
Status : **Answered**
Chosen Option : **2**

Q.14 Who among the following took charge as Vice Chief of Army Staff in February 2021?

Ans
✘ 1. Bipin Rawat
✔ 2. Chandi Prasad Mohanty
✘ 3. Raj Shukla
✘ 4. SK Saini

Question ID : **81616113159**
Status : **Not Answered**
Chosen Option : **--**

Q.15 Where does the river Brahmaputra originate?

Ans
✘ 1. Glaciers of Mapchachungo
✔ 2. Chemayungdung glacier of the Kailash range
✘ 3. Garhwal hills near Gairsain
✘ 4. Milam glacier in the Nepal Himalayas

Question ID : **81616113652**
Status : **Answered**
Chosen Option : **1**

Q.16 'Margomkali', a ritual folk art form, is from the state of _____.

Ans
✘ 1. Assam
✘ 2. Punjab
✘ 3. Nagaland
✔ 4. Kerala

Question ID : **81616112733**
Status : **Not Answered**
Chosen Option : **--**

Prepp
Your Personal Exams Guide

Q.17 Who among the following wrote 'The Light of Asia: The Poem that Defined the Buddha' that will narrate the phenomenal poem 'The Light of Asia'?

Ans
✗ 1. Shashi Tharoor
✗ 2. Chetan Bhagat
✓ 3. Jairam Ramesh
✗ 4. Salman Rushdie

Question ID : **81616113153**
Status : **Answered**
Chosen Option : **3**

Q.18 Which of the following states ranked first in the Export Preparedness Index 2020 released by Niti Aayog?

Ans
✗ 1. Andhra Pradesh
✓ 2. Gujarat
✗ 3. Telangana
✗ 4. Maharashtra

Question ID : **81616113138**
Status : **Answered**
Chosen Option : **2**

Q.19 Payment made to others for the purchase of factors of production is known as _____.

Ans
✓ 1. explicit cost
✗ 2. money cost
✗ 3. real cost
✗ 4. implicit cost

Question ID : **81616112735**
Status : **Marked For Review**
Chosen Option : **4**

Q.20 Who among the following freedom fighters wrote the poem 'Vande Mataram' in 1875?

Ans
✗ 1. Bipin Chandra Pal
✗ 2. Bhagat Singh
✗ 3. Rabindranath Tagore
✓ 4. Bankim Chandra Chatterjee

Question ID : **81616113150**
Status : **Answered**
Chosen Option : **4**

Prepp
Your Personal Exams Guide

Q.21 In which of the following months is the 'Valvil Ori Vizha' festival of Tamil Nadu celebrated?

Ans
✗ 1. May
✗ 2. June
✗ 3. January
✓ 4. August

Question ID : **81616113439**
Status : **Not Answered**
Chosen Option : **--**

Q.22 Who among the following was the first General Secretary of All India Kisan Congress?

Ans
✗ 1. Sardar Vallabhbhai Patel
✓ 2. NG Ranga
✗ 3. Swami Sahajanand Saraswati
✗ 4. Acharya Narendra Dev

Question ID : **81616113454**
Status : **Marked For Review**
Chosen Option : **2**

Q.23 Which Mughal prince translated the Upanishads into Persian in 1657?

Ans
✗ 1. Sultan Luftallah
✗ 2. Murad Mirza
✓ 3. Dara Shikoh
✗ 4. Shah Suja

Question ID : **81616112745**
Status : **Not Attempted and Marked For Review**
Chosen Option : **--**

Q.24 Which of the following is one of the main causes of tides?

Ans
✓ 1. Gravitational pull of the Sun and the Moon
✗ 2. Closed orbits of planets
✗ 3. Rotation of Earth
✗ 4. Solar flares

Question ID : **81616113646**
Status : **Marked For Review**
Chosen Option : **1**

Q.25 Melatonin encodes proteins in cells to prevent _____ entry.

Ans
✓ 1. virus
✗ 2. bacterium
✗ 3. fungus
✗ 4. protozoan

Question ID : **81616113446**
Status : **Not Answered**
Chosen Option : **--**

Prepp
Your Personal Exams Guide

Section : **Quantitative Aptitude**

Q.1 Points P, Q, R, S and T lie in this order on a circle with centre O. If chord TS is parallel to diameter PR and $\angle RQT = 58°$, then find the measure (in degrees) of $\angle RTS$.

Ans

✗ 1. 29

✓ 2. 32

✗ 3. 45

✗ 4. 58

Question ID : **81616112772**
Status : **Not Answered**
Chosen Option : **--**

Q.2

If $\sin A = \frac{1}{2}$, A is an acute angle, then find the value of $\frac{\tan A - \cot A}{\sqrt{3}(1+\operatorname{cosec} A)}$.

Ans

✗ 1. $\frac{4\sqrt{3}}{9}$

✗ 2. $\frac{2}{9}$

✓ 3. $-\frac{2}{9}$

✗ 4. $-\frac{4\sqrt{3}}{9}$

Question ID : **81616112676**
Status : **Answered**
Chosen Option : **3**

Q.3 In ΔABC, AD is the bisector of $\angle A$ meeting BC at D. If AC = 21 cm, BC = 11 cm and the length of BD is 3 cm less than DC, then the length (in cm) of side AB is:

Ans

✗ 1. 10

✗ 2. 15

✗ 3. 18

✓ 4. 12

Question ID : **81616113682**
Status : **Answered**
Chosen Option : **4**

Prepp
Your Personal Exams Guide

Q.4 In ΔABC, $AD \perp BC$ at D and AE is the bisector of $\angle A$. If $\angle B = 62°$ and $\angle C = 36°$, then what is the measure of $\angle DAE$?

Ans
✗ 1. $23°$
✗ 2. $27°$
✗ 3. $54°$
✓ 4. $13°$

Question ID : **81616113178**
Status : **Answered**
Chosen Option : **4**

Q.5 For $0° < \theta < 90°$,

$$\frac{1}{\cos\theta} + \frac{1}{\tan\theta - \sec\theta}$$

is equal to:

Ans
✗ 1. $\sec\theta$
✗ 2. $-\sec\theta$
✓ 3. $-\tan\theta$
✗ 4. $\tan\theta$

Question ID : **81616113989**
Status : **Answered**
Chosen Option : **3**

Q.6 What is the volume (in cm^3) of a spherical shell whose inner and outer radii are respectively 2 cm and 3 cm?

Ans
✗ 1. $\frac{86\pi}{3}$
✗ 2. $\frac{56\pi}{3}$
✗ 3. $\frac{106\pi}{3}$
✓ 4. $\frac{76\pi}{3}$

Question ID : **81616113171**
Status : **Answered**
Chosen Option : **4**

Prepp
Your Personal Exams Guide

Q.7 Table shows District-wise data of the number of primary school teachers posted in schools of a city.
Study the table and answer the question:

District	Male teachers	Female teachers
East	1650	2375
North	1075	2651
West	1280	1520
South	1170	1085
Central	690	859

What is the average number of female teachers in the five districts?

Ans
✗ 1. 1690
✗ 2. 2871
✓ 3. 1698
✗ 4. 1173

Question ID : **81616112879**
Status : **Answered**
Chosen Option : **3**

Q.8 Find the smallest value of a so that 42a48b (a > b) is divisible by 11.

Ans
✗ 1. 9
✗ 2. 4
✓ 3. 5
✗ 4. 0

Question ID : **81616112757**
Status : **Marked For Review**
Chosen Option : **4**

Prepp
Your Personal Exams Guide

Q.9

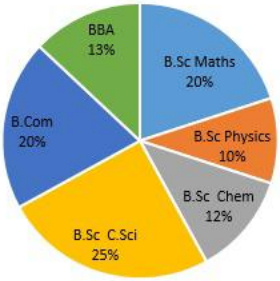

Pie-chart shows the distribution of percentage of students in various courses.
Total number of students is 1400

Percentage-wise distribution of number of boys:

Course	Number of boys
B.Sc Maths	40%
B.Sc Physics	68%
B.Sc Chem	58%
B.Sc C.Sci	80%
B.Com	75%
BBA	65%

What is the ratio of number of girls in B.Sc. Maths to number of boys in B.Sc. C. Sci.?

Ans

✗ 1. 2 : 7

✗ 2. 5 : 3

✓ 3. 3 : 5

✗ 4. 7 : 2

Question ID : **81616113588**
Status : **Answered**
Chosen Option : **3**

Q.10 In a class the ratio of rural to urban students is 4 : 7. In an examination the average percentage marks of the rural and the urban students are respectively 65 and 63. What is the overall average percentage marks of the class (correct to two decimal places)?

Ans

✓ 1. 63.73%

✗ 2. 65.87%

✗ 3. 64.37%

✗ 4. 73.63%

Question ID : **81616113163**
Status : **Answered**
Chosen Option : **1**

Prepp
Your Personal Exams Guide

Q.11 If $x^2 - \sqrt{11}x + 1 = 0$, then $(x^3 + x^{-3}) =$

Ans

✔ 1. $8\sqrt{11}$

✘ 2. $10\sqrt{11}$

✘ 3. $4\sqrt{11}$

✘ 4. $7\sqrt{11}$

Question ID : **81616113476**
Status : **Answered**
Chosen Option : **1**

Q.12 Rajan spent 10% of his salary on rent. He spent 20% of the remaining part of the salary on transport. After which he spent 40% of the balance of the salary on food. Further, he spent 80% of the balance on various bills. He deposits ₹5000 in the bank and kept the remaining ₹1480 for his own petty expenditure. Find his monthly salary (in ₹).

Ans

✔ 1. 75000

✘ 2. 80000

✘ 3. 64800

✘ 4. 82500

Question ID : **81616112761**
Status : **Answered**
Chosen Option : **1**

Q.13 If $(x+y)^3 + 27(x-y)^3 = (Ax - 2y)(Bx^2 + Cxy + 13y^2)$, then the value of $A - B - C$ is:

Ans

✘ 1. 27

✔ 2. 13

✘ 3. 15

✘ 4. 20

Question ID : **81616113677**
Status : **Answered**
Chosen Option : **2**

Q.14 $5\frac{1}{5} \div \left[3\frac{1}{2} - \left\{\frac{5}{6} - \left(\frac{3}{5} + \frac{1}{10} - \frac{4}{15}\right)\right\}\right]$ is equal to:

Ans

✘ 1. $\frac{22}{31}$

✔ 2. $\frac{52}{31}$

✘ 3. $\frac{12}{31}$

✘ 4. $\frac{72}{31}$

Question ID : **81616113667**
Status : **Answered**
Chosen Option : **2**

Prepp
Your Personal Exams Guide

Q.15 In the table, production and sale (in 1000 tonnes) of a certain product of a company over 5 years is given. Study the table and answer the question:

years	Production (in 1000 tonnes)	Sale (in 1000 tonnes)
2015	1250	1000
2016	1400	1290
2017	1450	1100
2018	1500	1450
2019	1600	1390

In which year(s) the sale increases by more than 25% of the previous year?

Ans
✗ 1. 2018
✗ 2. 2017 and 2019
✓ 3. 2016 and 2018
✗ 4. 2017

Question ID : **81616112881**
Status : **Answered**
Chosen Option : **3**

Q.16 A borrowed a sum of ₹160000 from B at 10% per annum simple interest. At the same time he lent the same sum to C at the same rate on compound interest, compounded semi-annually for 2 years. Find the amount (in ₹) earned by A in the whole transaction.

Ans
✗ 1. 4281
✗ 2. 4280
✓ 3. 2481
✗ 4. 2840

Question ID : **81616112764**
Status : **Answered**
Chosen Option : **3**

Q.17 A train running at 72 km/h crosses a pole in 12 seconds. How much time (in seconds) will it take to cross a bridge 360 m long?

Ans
✗ 1. 40
✗ 2. 75
✗ 3. 60
✓ 4. 30

Question ID : **81616113473**
Status : **Answered**
Chosen Option : **4**

Prepp
Your Personal Exams Guide

Q.18 The marked price of an article is ₹2720. If a shopkeeper sold the article at 15% loss after giving 25% discount, then the cost price (in ₹) of the article is:

Ans
✗ 1. 2000
✓ 2. 2400
✗ 3. 1800
✗ 4. 1200

Question ID : **81616113467**
Status : **Answered**
Chosen Option : **2**

Q.19 If $\cos\theta - \sin\theta = \sqrt{3}\cos(90° - \theta)$, $0° < \theta < 90°$ then find the value of $\tan\theta - \cot\theta$.

Ans
✗ 1. $\frac{3-2\sqrt{3}}{(1+\sqrt{3})}$
✓ 2. $-\frac{3+2\sqrt{3}}{(1+\sqrt{3})}$
✗ 3. $-\frac{3+2\sqrt{3}}{(1-\sqrt{3})}$
✗ 4. $\frac{3+2\sqrt{3}}{(1+\sqrt{3})}$

Question ID : **81616112775**
Status : **Answered**
Chosen Option : **2**

Q.20 If $x^8 - 433x^4 + 16 = 0, x > 0$, then what is the value of $\left(x + \frac{2}{x}\right)$?

Ans
✗ 1. 7
✗ 2. 4
✓ 3. 5
✗ 4. 9

Question ID : **81616112770**
Status : **Answered**
Chosen Option : **3**

Prepp
Your Personal Exams Guide

Q.21 There are two water taps in a tank which can fill the empty tank in 12 hours and 18 hours respectively. It is seen that there is a leakage point at the bottom of the tank which can empty the completely filled tank in 36 hours. If both the water taps are opened at the same time to fill the empty tank and the leakage point was repaired after 1 hour, then in how much time the empty tank will be completely filled?

Ans

✗ 1. 7 hours

✗ 2. 8 hours 24 minutes

✓ 3. 7 hours 24 minutes

✗ 4. 7 hours 12 minutes

Question ID : **81616112765**
Status : **Answered**
Chosen Option : **3**

Q.22

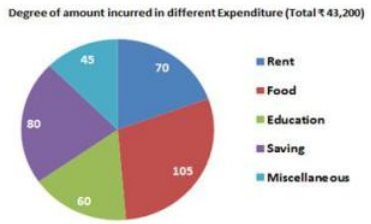

The given Pie-Chart shows the degree wise breakup of expenditure of a family in a month. Total income of a family is ₹43200.

The amount spent on food is what percent of the savings and miscellaneous expenses?

Ans

✓ 1. 84%

✗ 2. 60%

✗ 3. 75%

✗ 4. 90%

Question ID : **81616113586**
Status : **Answered**
Chosen Option : **1**

Q.23 What is the difference in the mean proportional between 1.8 and 3.2 and the third proportional to 5 and 3?

Ans

✗ 1. 0.7

✗ 2. 0.4

✗ 3. 0.5

✓ 4. 0.6

Question ID : **81616113470**
Status : **Answered**
Chosen Option : **4**

Prepp
Your Personal Exams Guide

Q.24 A shopkeeper bought 20 kg of sugar at ₹45 per Kg, 25 kg of sugar at ₹50 per kg and 35 kg of sugar at ₹40 per kg. He spent a sum of ₹450 on transportation and other expenses. He mixed all the three types of sugar and sold all the stock at ₹52.50 per kg. His profit percent in the entire transaction is:

Ans
✔ 1. 5%
✘ 2. 4.25%
✘ 3. 6.5%
✘ 4. 7.25%

Question ID : **81616113671**
Status : **Answered**
Chosen Option : **1**

Q.25 ABCD is a cyclic quadrilateral such that AB is the diameter of the circle and $\angle ADC = 145°$, then what is the measure of $\angle BAC$?

Ans
✘ 1. 65°
✘ 2. 45°
✔ 3. 55°
✘ 4. 35°

Question ID : **81616113175**
Status : **Answered**
Chosen Option : **3**

Section : **English Comprehension**

Q.1 Select the most appropriate option to fill in the blank.

Sales _____ from day to day.

Ans
✔ 1. fluctuate
✘ 2. swing
✘ 3. revolves
✘ 4. rotates

Question ID : **81616112806**
Status : **Answered**
Chosen Option : **1**

Prepp
Your Personal Exams Guide

Q.2 **Sentences of a paragraph are given below in jumbled order. Arrange the sentences in the right order to form a meaningful and coherent paragraph.**

A. These kinds of sharks are known as obligate ram ventilators because they draw water in through their mouths and force it out through their gills.
B. They use a method called buccal pumping, in which water is pulled in through the mouth and forced out through the gills by the cheek muscles.
C. It is true that many types of sharks must keep moving in order to receive life-giving oxygen from the water passing through their gills.
D. Other types of sharks are able to remain stationary because they possess special structures called spiracles, which force water out through their gills.

Ans
✔ 1. CABD
✘ 2. CDAB
✘ 3. DABC
✘ 4. BCDA

Question ID : **81616113502**
Status : **Answered**
Chosen Option : **1**

Q.3 **Select the INCORRECTLY spelt word.**

Ans
✘ 1. Sovereignty
✔ 2. Vivedly
✘ 3. Piety
✘ 4. Depressed

Question ID : **81616113714**
Status : **Marked For Review**
Chosen Option : **2**

Q.4 **Select the most appropriate option to fill in the blank.**

Some patches of the _____ garden have a rich cover of grass now.

Ans
✘ 1. stroking
✘ 2. slouching
✔ 3. sprawling
✘ 4. stretching

Question ID : **81616113211**
Status : **Marked For Review**
Chosen Option : **3**

Q.5 **Select the most appropriate synonym of the given word.**

Debilitate

Ans
✘ 1. Sustain
✔ 2. Weaken
✘ 3. Animate
✘ 4. Vitalise

Question ID : **81616113201**
Status : **Answered**
Chosen Option : **2**

Prepp
Your Personal Exams Guide

Q.6 Select the option that can be used as a one-word substitute for the given group of words.

A large cage, building, or enclosure to keep birds

Ans
- ✗ 1. Arena
- ✗ 2. Zoo
- ✗ 3. Aquarium
- ✓ 4. Aviary

Question ID : **81616112802**
Status : **Answered**
Chosen Option : **4**

Q.7 Select the option that expresses the given sentence in reported speech.

"I'll see you later," she said.

Ans
- ✓ 1. She said that she would see me later.
- ✗ 2. She said that she will see you later.
- ✗ 3. She said that she would be seeing me later.
- ✗ 4. She said that she will be able to see you later.

Question ID : **81616113189**
Status : **Answered**
Chosen Option : **1**

Q.8 Select the most appropriate meaning of the given idiom.

Spick and span

Ans
- ✗ 1. Noisy and loud
- ✓ 2. Neat and clean
- ✗ 3. Far and near
- ✗ 4. Fast and efficient

Question ID : **81616113507**
Status : **Answered**
Chosen Option : **2**

Q.9 Select the most appropriate ANTONYM of the given word.

Augment

Ans
- ✗ 1. Expand
- ✗ 2. Extend
- ✓ 3. Diminish
- ✗ 4. Spread

Question ID : **81616113506**
Status : **Answered**
Chosen Option : **3**

Prepp
Your Personal Exams Guide

Q.10 Select the most appropriate ANTONYM of the given word.

Waver

Ans
✔ 1. Steady
✘ 2. Slant
✘ 3. Tilt
✘ 4. Sway

Question ID : **81616113707**
Status : **Marked For Review**
Chosen Option : **1**

Q.11 Select the most appropriate synonym of the given word.

Celebrate

Ans
✘ 1. Humiliate
✘ 2. Publish
✔ 3. Honour
✘ 4. Circulate

Question ID : **81616113200**
Status : **Marked For Review**
Chosen Option : **3**

Q.12 The following sentence has been divided into parts. One of them contains an error. Select the part that contains the error from the given options.

The construction of / the new business school / is led to / a sudden rise of population in our area.

Ans
✔ 1. is led to
✘ 2. the new business school
✘ 3. a sudden rise of population in our area
✘ 4. The construction of

Question ID : **81616112783**
Status : **Marked For Review**
Chosen Option : **1**

Q.13 Select the INCORRECTLY spelt word.

Ans
✘ 1. Security
✘ 2. Certain
✔ 3. Casheir
✘ 4. Imagery

Question ID : **81616113713**
Status : **Answered**
Chosen Option : **3**

Prepp
Your Personal Exams Guide

Q.14 **Sentences of a paragraph are given below in jumbled order. Arrange the sentences in the right order to form a meaningful and coherent paragraph.**

A. An old mouse, who was wise enough to keep his distance, whispered to a friend, "Many a bag have I seen in my day, but never one with a cat's head".
B. She hoped that the mice would no longer be afraid to come near her.
C. A cat, grown feeble with age and no longer able to hunt mice as she once did, thought to herself how she might entice them within reach of her paw.
D. Thinking that she might pass herself off for a bag or for a dead cat at least, she suspended herself by the hind legs from a peg.

Ans
✗ 1. ABDC
✗ 2. DCBA
✗ 3. CADB
✓ 4. CDBA

Question ID : **81616113703**
Status : **Marked For Review**
Chosen Option : **3**

Q.15 **Select the most appropriate option to substitute the underlined segment in the given sentence. If no substitution is required, select 'No substitution'.**

The furniture <u>is ready to be delivered</u>.

Ans
✗ 1. are being ready to be delivered
✗ 2. are ready to be delivered
✗ 3. has ready to be delivered
✓ 4. No substitution

Question ID : **81616112786**
Status : **Answered**
Chosen Option : **4**

Q.16 **Select the option that expresses the given sentence in passive voice.**

Please do your work properly.

Ans
✓ 1. You are requested to do your work properly.
✗ 2. You are instructed to do your work properly.
✗ 3. Will you please do your work properly?
✗ 4. Can you please do your work properly?

Question ID : **81616112784**
Status : **Answered**
Chosen Option : **1**

Prepp
Your Personal Exams Guide

Q.17 **Select the option that will improve the underlined part of the given sentence. In case no improvement is needed select 'No improvement required'.**

Preparing children for uncertainties <u>keeps them in readiness</u> to face challenges.

Ans
✔ 1. No improvement required
✘ 2. keep them ready
✘ 3. keep them to be ready
✘ 4. keeps them for readiness

Question ID : **81616113191**
Status : **Answered**
Chosen Option : **2**

Q.18 **Select the most appropriate meaning of the given idiom.**

Go easy on something

Ans
✔ 1. Use only a small amount of
✘ 2. Fill one's plate easily
✘ 3. Take as much as one wants
✘ 4. Eat slowly and liberally

Question ID : **81616113508**
Status : **Marked For Review**
Chosen Option : **4**

Q.19 **Select the option that can be used as a one-word substitute for the given group of words.**

A sentimental longing for a period in the past

Ans
✘ 1. Emotion
✘ 2. Craving
✘ 3. Memory
✔ 4. Nostalgia

Question ID : **81616112803**
Status : **Answered**
Chosen Option : **4**

Q.20 **The following sentence has been divided into parts. One of them may contain an error. Select the part that contains the error from the given options. If there is no error, select 'No error'.**

They have lived / in this apartment / since ten years.

Ans
✘ 1. in this apartment
✔ 2. since ten years
✘ 3. No error
✘ 4. They have lived

Question ID : **81616113489**
Status : **Answered**
Chosen Option : **2**

Prepp
Your Personal Exams Guide

Comprehension:

In the following passage, some words have been deleted. Fill in the blanks with the help of the alternatives given. Select the most appropriate option for each blank.

The word "archaeology" comes from the Greek word "arkhaios," which means "ancient." (1)_____ some archaeologists study living cultures, most archaeologists concern (2)_____ with the distant past. People have dug (3)_____ monuments and collected artefacts for thousands of years. (4)_____, these people were not scholars, but looters and grave robbers looking to make money or (5)_____ up their personal collections.

SubQuestion No : 21

Q.21 Select the most appropriate option to fill in blank number 1.

Ans

✗ 1. Yet

✗ 2. Still

✓ 3. Although

✗ 4. Even

Question ID : **81616113698**
Status : **Answered**
Chosen Option : **3**

Comprehension:

In the following passage, some words have been deleted. Fill in the blanks with the help of the alternatives given. Select the most appropriate option for each blank.

The word "archaeology" comes from the Greek word "arkhaios," which means "ancient." (1)_____ some archaeologists study living cultures, most archaeologists concern (2)_____ with the distant past. People have dug (3)_____ monuments and collected artefacts for thousands of years. (4)_____, these people were not scholars, but looters and grave robbers looking to make money or (5)_____ up their personal collections.

SubQuestion No : 22

Q.22 Select the most appropriate option to fill in blank number 2.

Ans

✗ 1. itself

✓ 2. themselves

✗ 3. himself

✗ 4. them

Question ID : **81616113699**
Status : **Answered**
Chosen Option : **2**

Prepp
Your Personal Exams Guide

Comprehension:

In the following passage, some words have been deleted. Fill in the blanks with the help of the alternatives given. Select the most appropriate option for each blank.

The word "archaeology" comes from the Greek word "arkhaios," which means "ancient." (1)_____ some archaeologists study living cultures, most archaeologists concern (2)_____ with the distant past. People have dug (3)_____ monuments and collected artefacts for thousands of years. (4)_____, these people were not scholars, but looters and grave robbers looking to make money or (5)_____ up their personal collections.

SubQuestion No : 23

Q.23 Select the most appropriate option to fill in blank number 3.

Ans

✗ 1. in

✗ 2. ahead

✗ 3. over

✓ 4. up

Question ID : **81616113700**
Status : **Answered**
Chosen Option : **4**

Comprehension:

In the following passage, some words have been deleted. Fill in the blanks with the help of the alternatives given. Select the most appropriate option for each blank.

The word "archaeology" comes from the Greek word "arkhaios," which means "ancient." (1)_____ some archaeologists study living cultures, most archaeologists concern (2)_____ with the distant past. People have dug (3)_____ monuments and collected artefacts for thousands of years. (4)_____, these people were not scholars, but looters and grave robbers looking to make money or (5)_____ up their personal collections.

SubQuestion No : 24

Q.24 Select the most appropriate option to fill in blank number 4.

Ans

✗ 1. Commonly

✓ 2. Often

✗ 3. Regularly

✗ 4. Seldom

Question ID : **81616113701**
Status : **Marked For Review**
Chosen Option : **1**

Prepp
Your Personal Exams Guide

Comprehension:

In the following passage, some words have been deleted. Fill in the blanks with the help of the alternatives given. Select the most appropriate option for each blank.

The word “archaeology” comes from the Greek word “arkhaios,” which means “ancient.” (1)_____ some archaeologists study living cultures, most archaeologists concern (2)_____ with the distant past. People have dug (3)_____ monuments and collected artefacts for thousands of years. (4)_____, these people were not scholars, but looters and grave robbers looking to make money or (5)_____ up their personal collections.

SubQuestion No : 25

Q.25 Select the most appropriate option to fill in blank number 5.

Ans

✗ 1. construct

✗ 2. assemble

✓ 3. build

✗ 4. create

Question ID : **81616113702**
Status : **Answered**
Chosen Option : **3**

Prepp
Your Personal Exam Guide